Name:_____ Date:_____

Similarity: Trigonometric Ratios

We already know that any right triangle with a given acute angle is similar to every other right triangle with that same acute angle measure (AA Postulate).

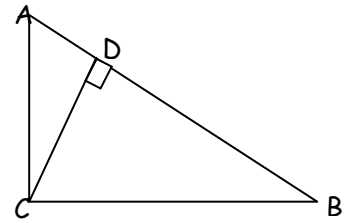

We can use the AA Postulate to discover properties of the angles in the triangle:

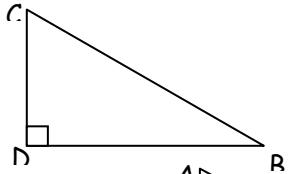

Example: CD intersects right triangle, ΔABC. Identify whether ΔABC~ΔCBD~ΔACD

Notice that ΔCBD and ΔACD are also right triangles

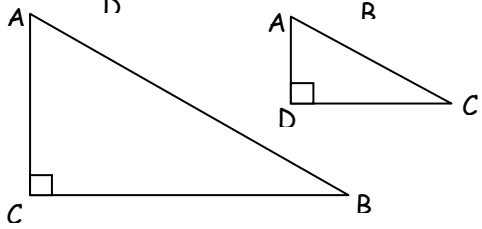

ΔABC ~ ΔACD because of AA: m∠A = m∠A; m∠C = m∠D.
ΔABC ~ ΔCBD because of AA: m∠B = m∠B; m∠D = m∠C
ΔCBD ~ ΔACD because of AA: m∠C = m∠C; m∠D = m∠D

Therefore, ΔABC~ΔCBD~ΔACD

Trigonometric ratios are established ratios used to find the acute angle measures in right triangles. For example, to find the m∠A in ΔABC above, apply the trigonometric ratio, **sine,** to compare the values of opposite leg *a* to hypotenuse *c*.

$$\text{Sin } A = {}^{CB}/_{AB}$$

If the measurement of *a* is unknown, use **cosine** to compare the values of the adjacent leg to the hypotenuse:

$$\text{Cos } A = {}^{AC}/_{CB}$$

A summary of these ratios, their shortenings (how they appear on your calculator), and the values they compare are listed below. Note that theta (θ) is a Greek symbol used to represent the unknown angle.

Trigonometric Ratio	Shortening	Values Compared
Sine	sin θ	$\frac{\text{Opposite leg}}{\text{Hypotenuse}}$
Cosine	cos θ	$\frac{\text{Adjacent Leg}}{\text{Hypotenuse}}$

Name:_____ Date:_____

Practice. Identify the sine or cosine.

1. sin θ =

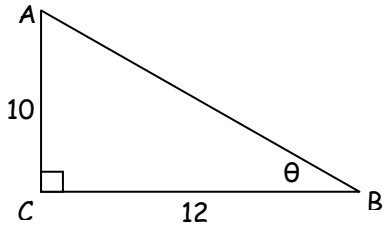

2. cos θ =

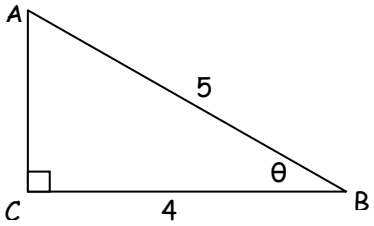

3. sin θ =

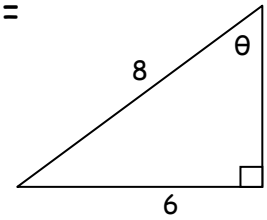

4. sin θ =

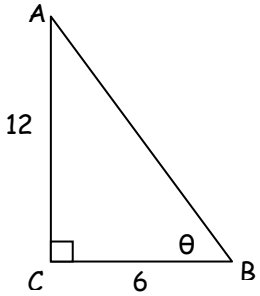

5. cos θ =

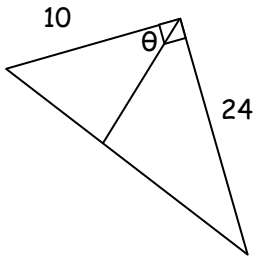

6. sin θ =

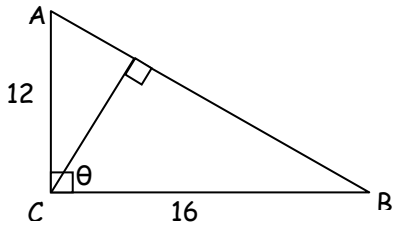

7. sin θ =

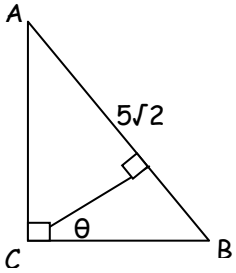

8. cos θ =

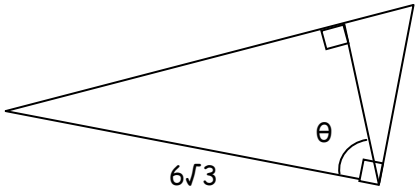

9. cos θ =

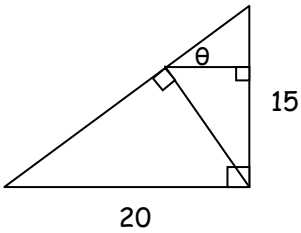

10. sin θ =

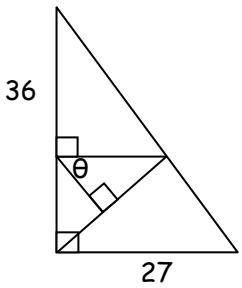

Name:_____ Date:_____

Answer Key

Similarity: Trigonometric Ratios

1. $\sin \theta = 10/2\sqrt{61} = {}^{5\sqrt{61}}/_{61}$
2. $\cos \theta = {}^{4}/_{5}$
3. $\sin \theta = \frac{3}{4}$
4. $\sin \theta = 12/12\sqrt{5} = {}^{\sqrt{5}}/_{5}$
5. $\cos \theta = 24/26 = {}^{12}/_{13}$
6. $\sin \theta = 12/20 = 6/10 = {}^{3}/_{5}$
7. $\sin \theta = {}^{\sqrt{2}}/_{2}$
8. $\cos \theta = 3\sqrt{3}/6*3 = {}^{\sqrt{3}}/_{6}$
9. $\cos \theta = 20/25 = {}^{4}/_{5}$
10. $\sin \theta = 36/45 = {}^{4}/_{5}$