Bar Graph

Name:_____ Date:_____

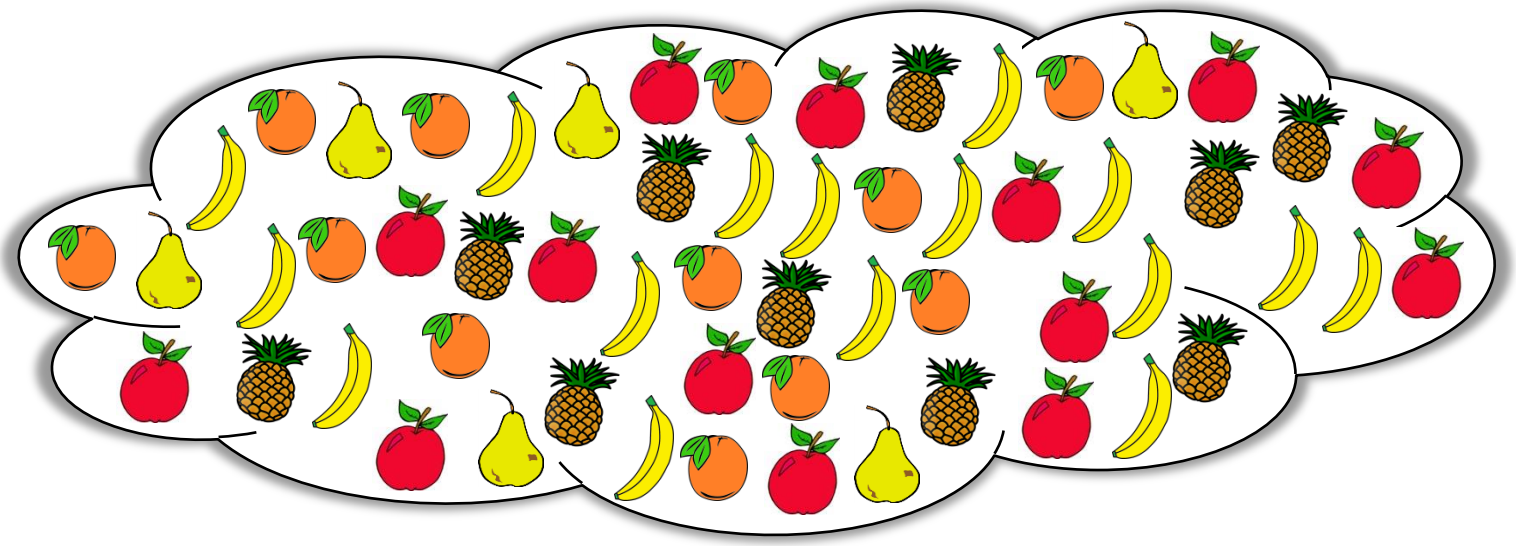

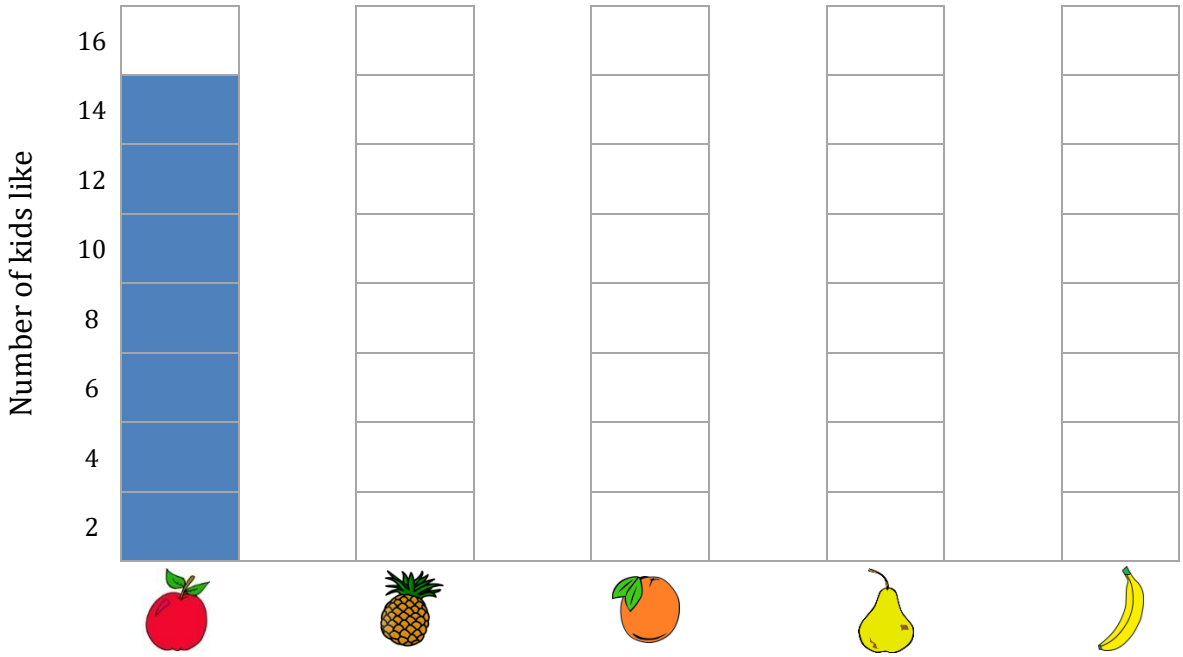

In Ourkids Montessori teacher asked students to vote their favorite fruit. Draw a bar graph to represent the data and answer the questions.

1) Which fruit has the most votes?

- ○ Apple
- ○ Pear
- ○ Orange
- ● Banana

2) How many more kids like Apples than Pears?

- ○ 6
- ○ 10
- ○ 8
- ○ 14

3) Which two fruits got same number of votes?

- ○ Apple, pear
- ○ Banana, pineapple
- ○ Orange, Banana
- ○ None

Bar Graph

Name:_____ Date:_____

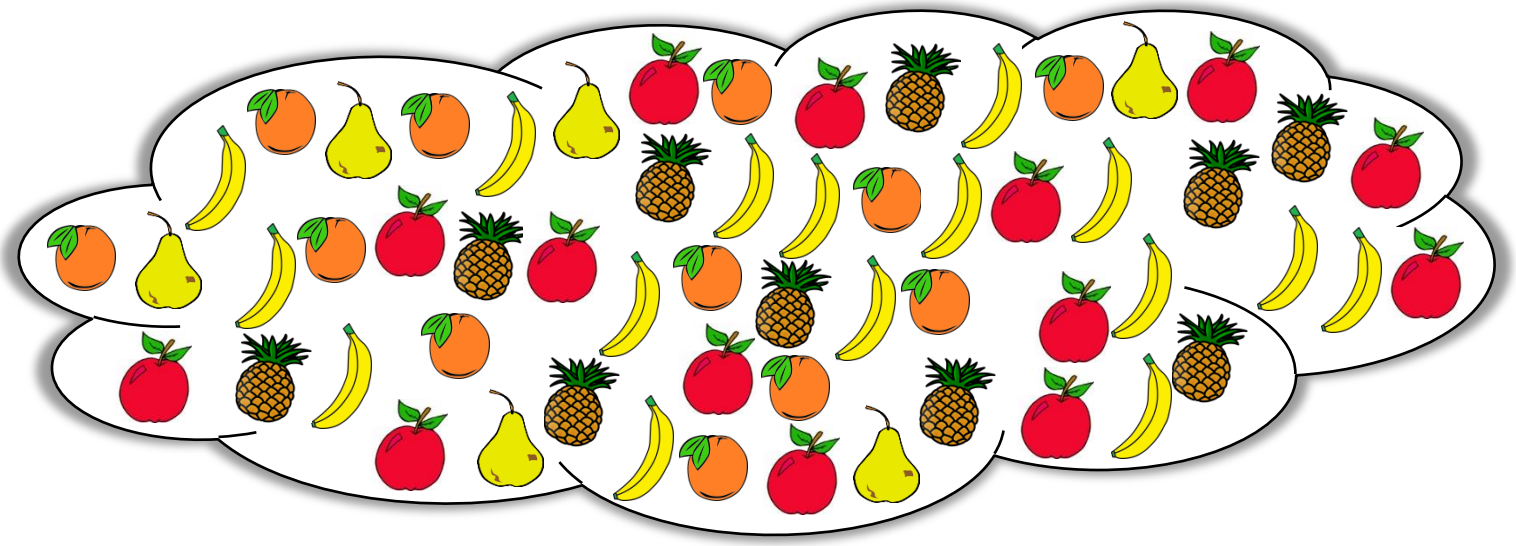

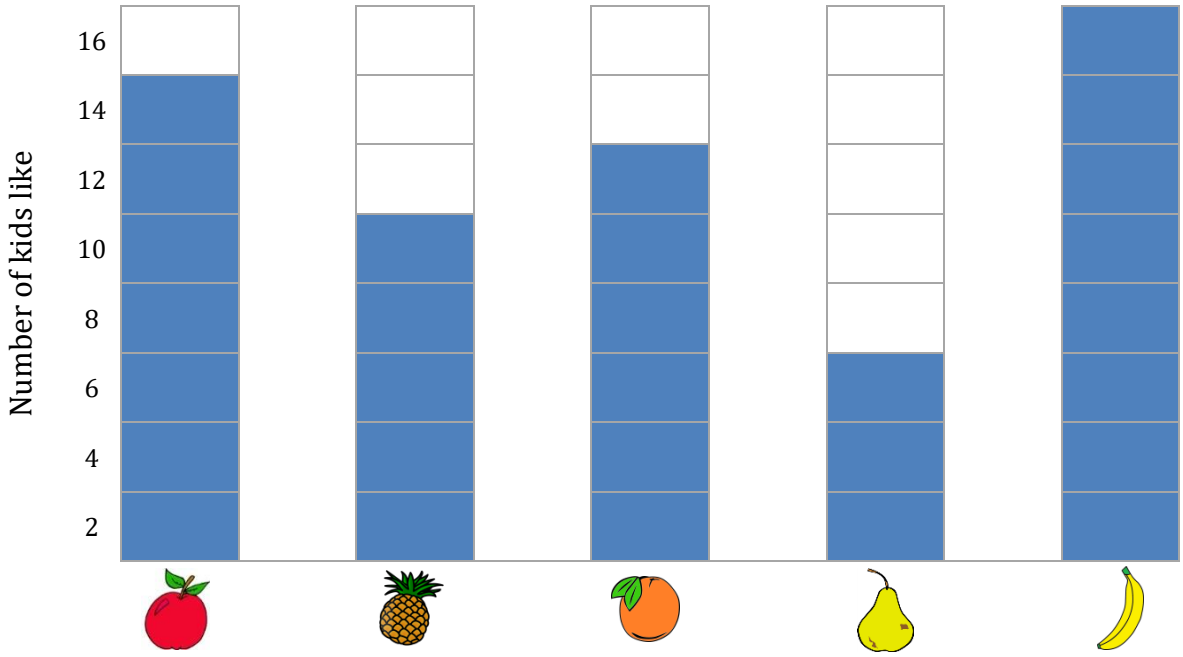

In Ourkids Montessori teacher asked students to vote their favorite fruit. Draw a bar graph to represent the data and answer the questions.

1) Which fruit has the most votes?

- ○ Apple
- ○ Pear
- ○ Orange
- ● Banana

2) How many more kids like Apples than Pears?

- ○ 6
- ○ 10
- ● 8
- ○ 14

3) Which two fruits got same number of votes?

- ○ Apple, pear
- ○ Banana, pineapple
- ○ Orange, Banana
- ● None