Bar Graph

Name:_____ Date:_____

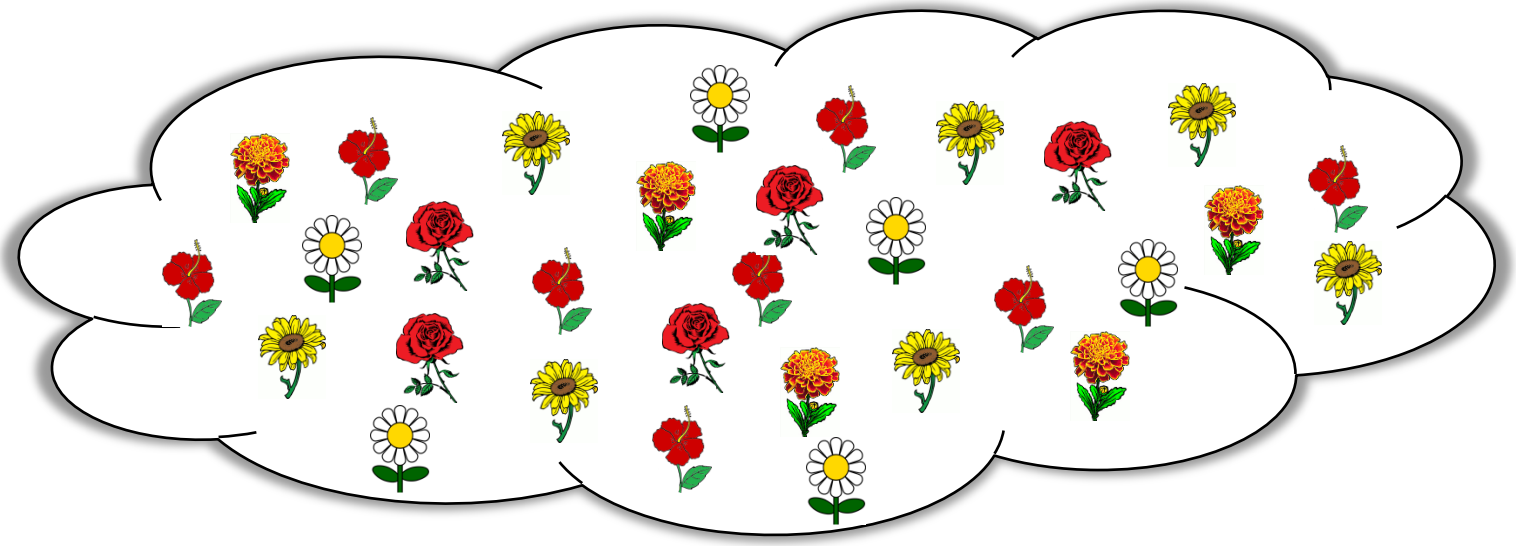

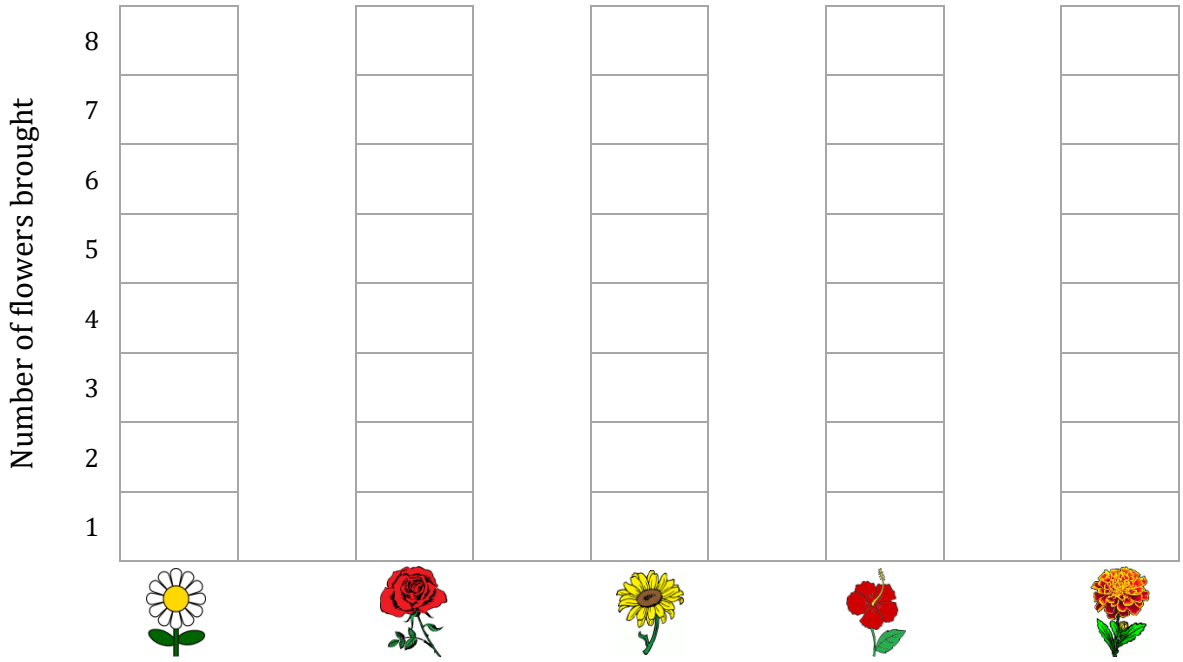

Mr. Henry recorded the number of flowers bought by him. Draw a bar graph to represent the data and answer the questions.

1) How many Roses and Sunflowers were brought in total?

- ○ 10
- ○ 15
- ○ 13
- ○ 12

2) How many fewer Roses brought than Hibiscus?

- ○ 3
- ○ 2
- ○ 5
- ○ 4

3) Which of the two types of flowers that counts to 5 exactly?

- ○ Daisy and Rose
- ○ Sunflower and hibiscus
- ○ Hibiscus and Sunflower
- ○ Rose and Marigold

Bar Graph

Name:_____ Date:_____

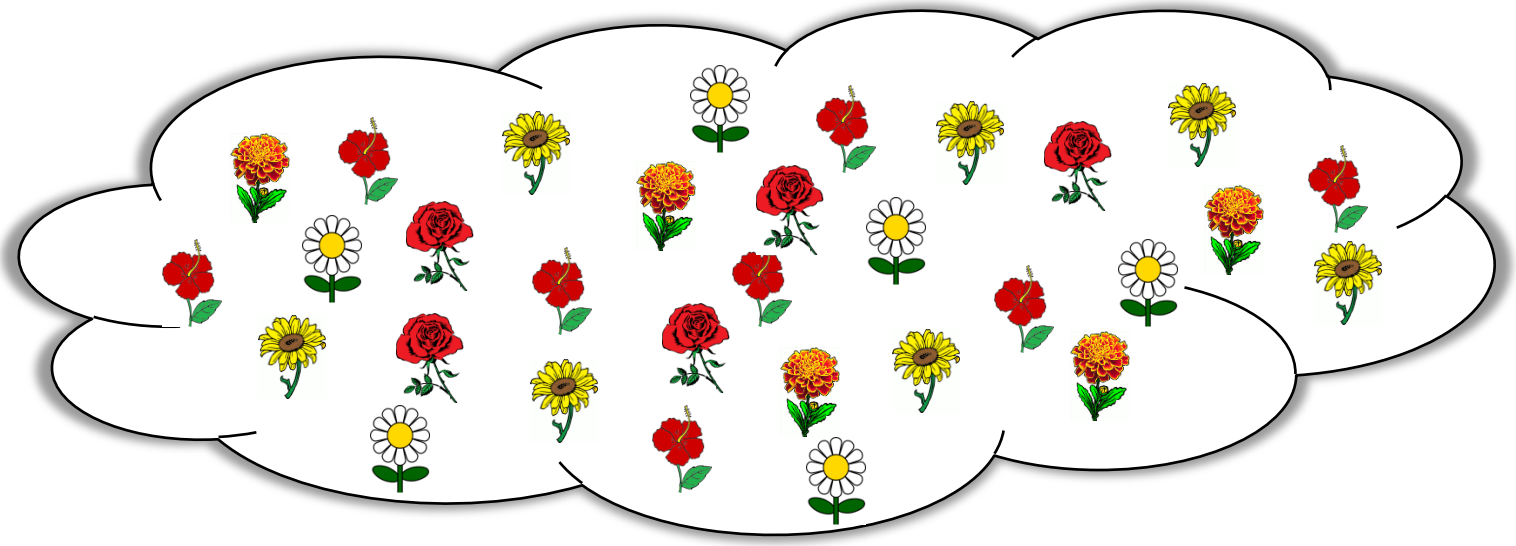

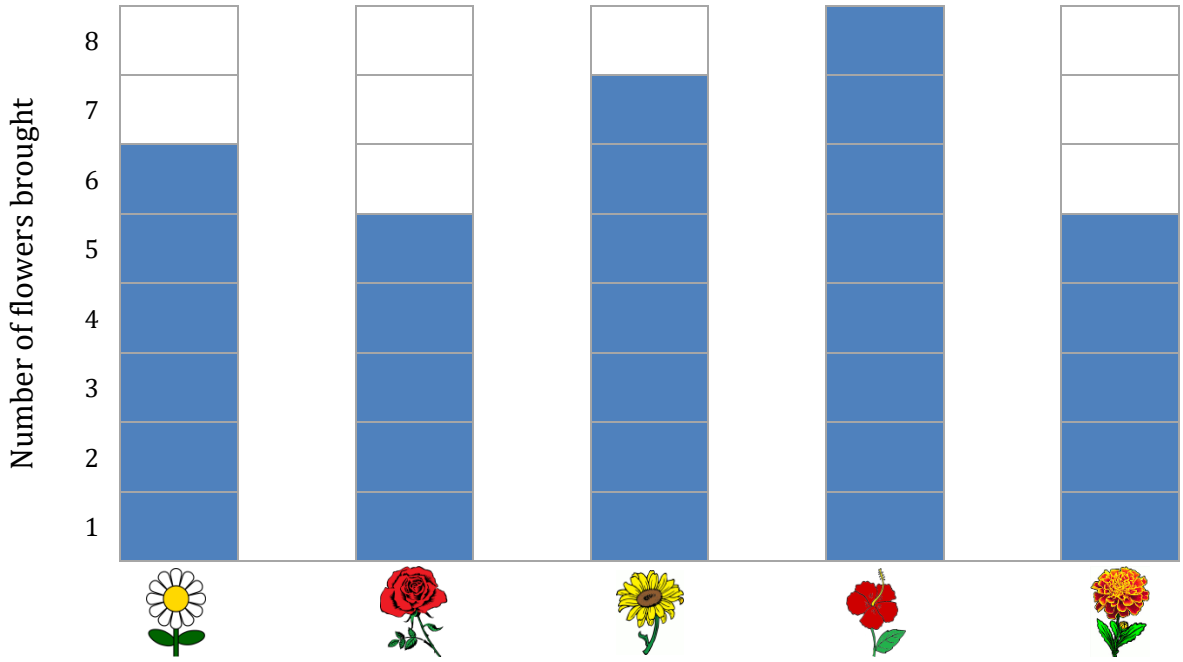

Mr. Henry recorded the number of flowers bought by him. Draw a bar graph to represent the data and answer the questions.

1) How many Roses and Sunflowers were brought in total?

- ○ 10
- ○ 15
- ○ 13
- ● 12

2) How many fewer Roses brought than Hibiscus?

- ● 3
- ○ 2
- ○ 5
- ○ 4

3) Which of the two types of flowers that counts to 5 exactly?

- ○ Daisy and Rose
- ○ Sunflower and hibiscus
- ○ Hibiscus and Sunflower
- ● Rose and Marigold