Bar Graph

Name:_____ Date:_____

Use the chart below to color in the graph showing each hats sales. Use pink for birthday hats, blue for wizard hats, red for magic hats and yellow for cowboy hats.

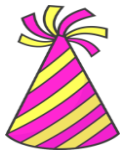	90
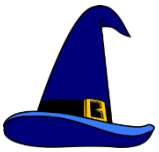	75
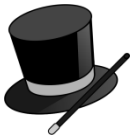	15
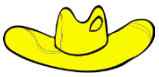	30

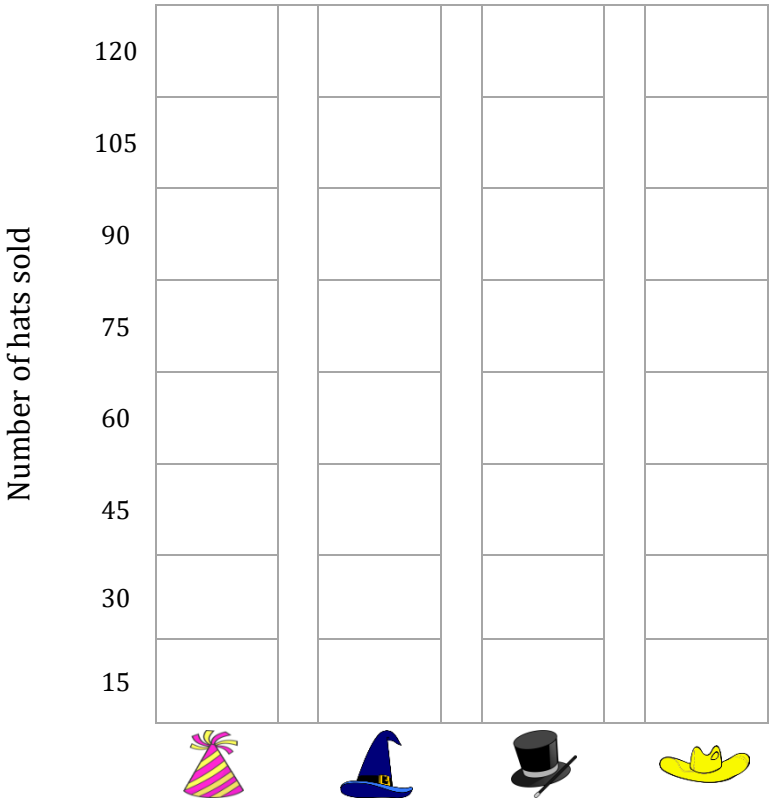

1) How many birthday hats and magic hats were sold in total?

_____

2) If shopkeeper sells 90 more cowboy hats, how many cowboy hats were sold in total?

_____

3) How many more wizard hats sold than cowboy hats?

_____

4) How many hats did they sell?

_____

5) How many more birthday hats were sold than magic hats?

- ○ 105
- ○ 45
- ○ 90
- ○ 75

Bar Graph

Name:_____ Date:_____

Use the chart below to color in the graph showing each hats sales. Use pink for birthday hats, blue for wizard hats, red for magic hats and yellow for cowboy hats.

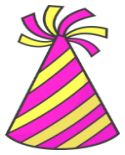	90
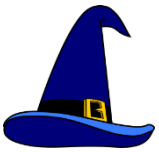	75
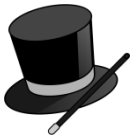	15
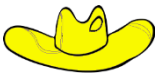	30

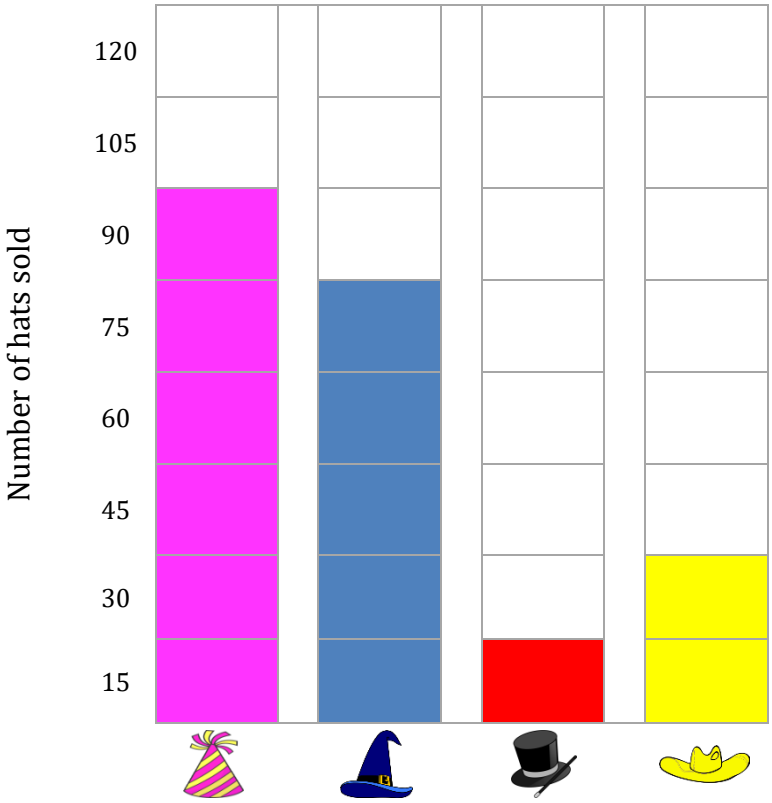

1) How many birthday hats and magic hats were sold in total?

105

2) If shopkeeper sells 90 more cowboy hats, how many cowboy hats were sold in total?

120

3) How many more wizard hats sold than cowboy hats?

45

4) How many hats did they sell?

210

5) How many more birthday hats were sold than magic hats?

- ○ 105
- ○ 45
- ○ 90
- ● 75