Pictograph - Fruits

Name:_____ Date:_____

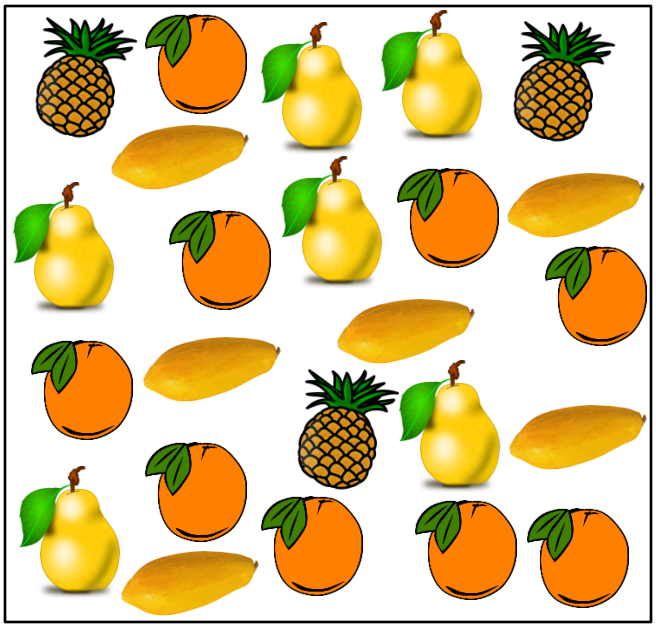

The Pictograph shows the number of fruits brought by the students. Use the graph to answer the questions.

Fruits Collection	
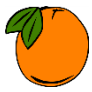	~~||||~~ ||||
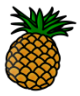	
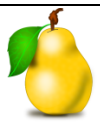	
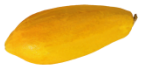	

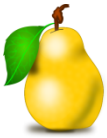	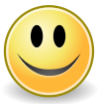	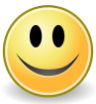					
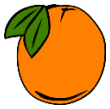							
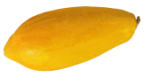							
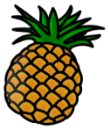							

Hint

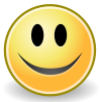 **= 3 Fruits**

Pictograph - Fruits

Name:_____ Date:_____

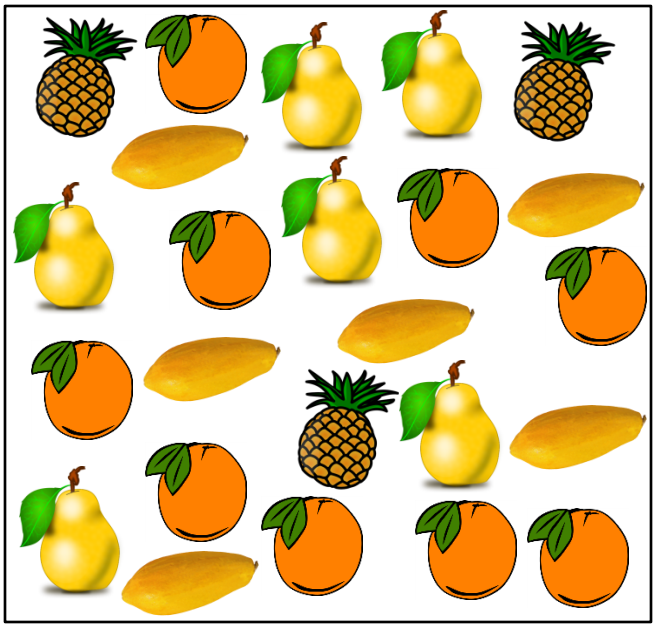

The Pictograph shows the number of fruits brought by the students. Use the graph to answer the questions.

Fruits Collection	
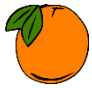	𝍸 𝍸 𝍸 𝍸
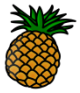	𝍸
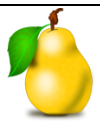	𝍸 𝍸 𝍸 𝍸
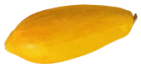	𝍸 𝍸 𝍸 𝍸

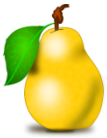	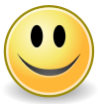	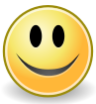					
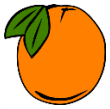	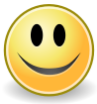	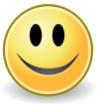	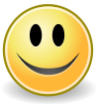				
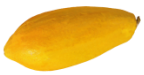	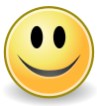	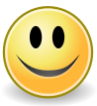					
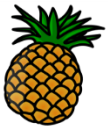	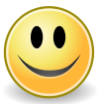						

Hint

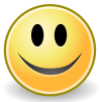 **= 3 Fruits**