Pictograph - Flowers

Name:_____ Date:_____

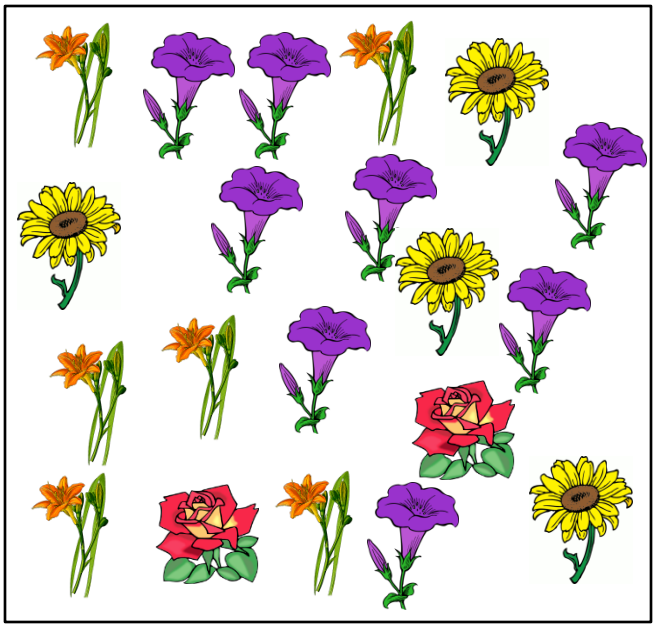

The Pictograph shows the number of flowers brought by the students. Use the graph to answer the questions.

Flower Collection	
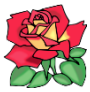	
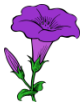	
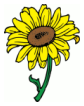	
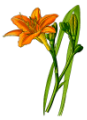	

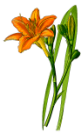							
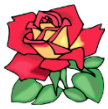							
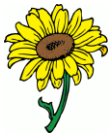							
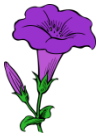							

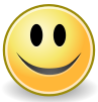

Hint

= 2 Flowers

Pictograph - Flowers

Name:_____ Date:_____

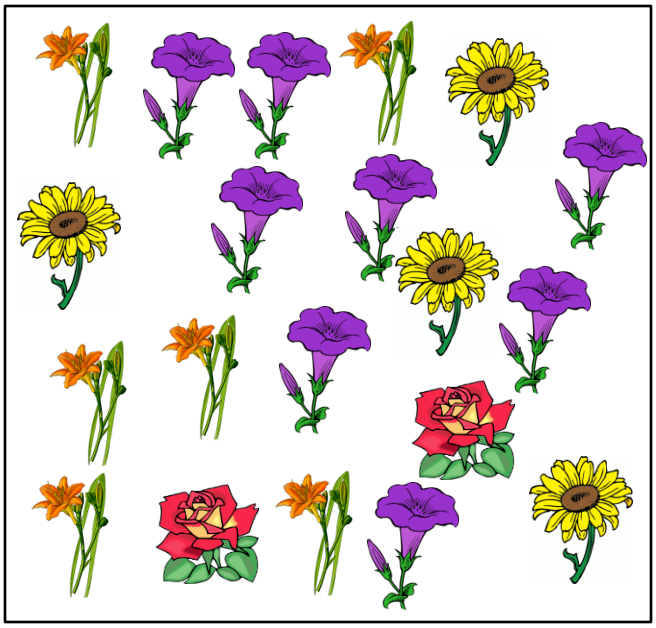

The Pictograph shows the number of flowers brought by the students. Use the graph to answer the questions.

Flower Collection	
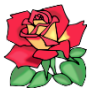	II
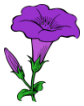	~~IIII~~ III
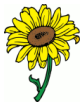	IIII
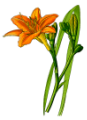	~~IIII~~ I

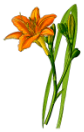	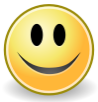	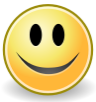	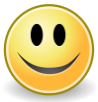				
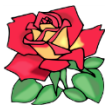	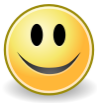						
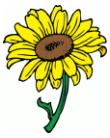	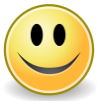	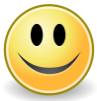					
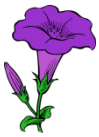	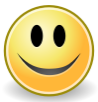	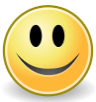	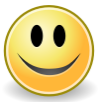	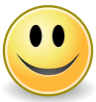			

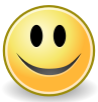

Hint

= 2 Flowers