Matching Pictographs

Name:_____ Date:_____

Determine which pictograph best represents the information in the chart.

1)

Location	Pictures Taken
Party	14
School	28
Home	21
Zoo	7

2)

Location	Pictures Taken
Party	42
School	14
Home	28
Zoo	21

3)

Location	Pictures Taken
Party	35
School	7
Home	14
Zoo	42

4)

Location	Pictures Taken
Party	7
School	42
Home	35
Zoo	28

5)

Location	Pictures Taken
Party	14
School	21
Home	28
Zoo	35

6)

Location	Pictures Taken
Party	21
School	28
Home	14
Zoo	7

A)

Location	Pictures Taken
Party	
School	
Home	
Zoo	

B)

Location	Pictures Taken
Party	
School	
Home	
Zoo	

C)

Location	Pictures Taken
Party	
School	
Home	
Zoo	

D)

Location	Pictures Taken
Party	
School	
Home	
Zoo	

E)

Location	Pictures Taken
Party	
School	
Home	
Zoo	

F)

Location	Pictures Taken
Party	
School	
Home	
Zoo	

Hint

Each = 7 pictures

Answers:

1) → _____ **2)** → _____ **3)** → _____

4) → _____ **5)** → _____ **6)** → _____

Matching Pictographs

Name:_____ Date:_____

Determine which pictograph best represents the information in the chart.

1)

Location	Pictures Taken
Party	14
School	28
Home	21
Zoo	7

2)

Location	Pictures Taken
Party	42
School	14
Home	28
Zoo	21

3)

Location	Pictures Taken
Party	35
School	7
Home	14
Zoo	42

4)

Location	Pictures Taken
Party	7
School	42
Home	35
Zoo	28

5)

Location	Pictures Taken
Party	14
School	21
Home	28
Zoo	35

6)

Location	Pictures Taken
Party	21
School	28
Home	14
Zoo	7

A)

Location	Pictures Taken
Party	
School	
Home	
Zoo	

B)

Location	Pictures Taken
Party	
School	
Home	
Zoo	

C)

Location	Pictures Taken
Party	
School	
Home	
Zoo	

D)

Location	Pictures Taken
Party	
School	
Home	
Zoo	

E)

Location	Pictures Taken
Party	
School	
Home	
Zoo	

F)

Location	Pictures Taken
Party	
School	
Home	
Zoo	

Hint

Each = 7 pictures

Answers:

1) → **C** **2)** → **F** **3)** → **E**

4) → **B** **5)** → **A** **6)** → **D**