Pictograph - Miles

Name:_____ Date:_____

The Pictograph shows miles travelled by vehicle on week days. Use the graph to answer the questions.

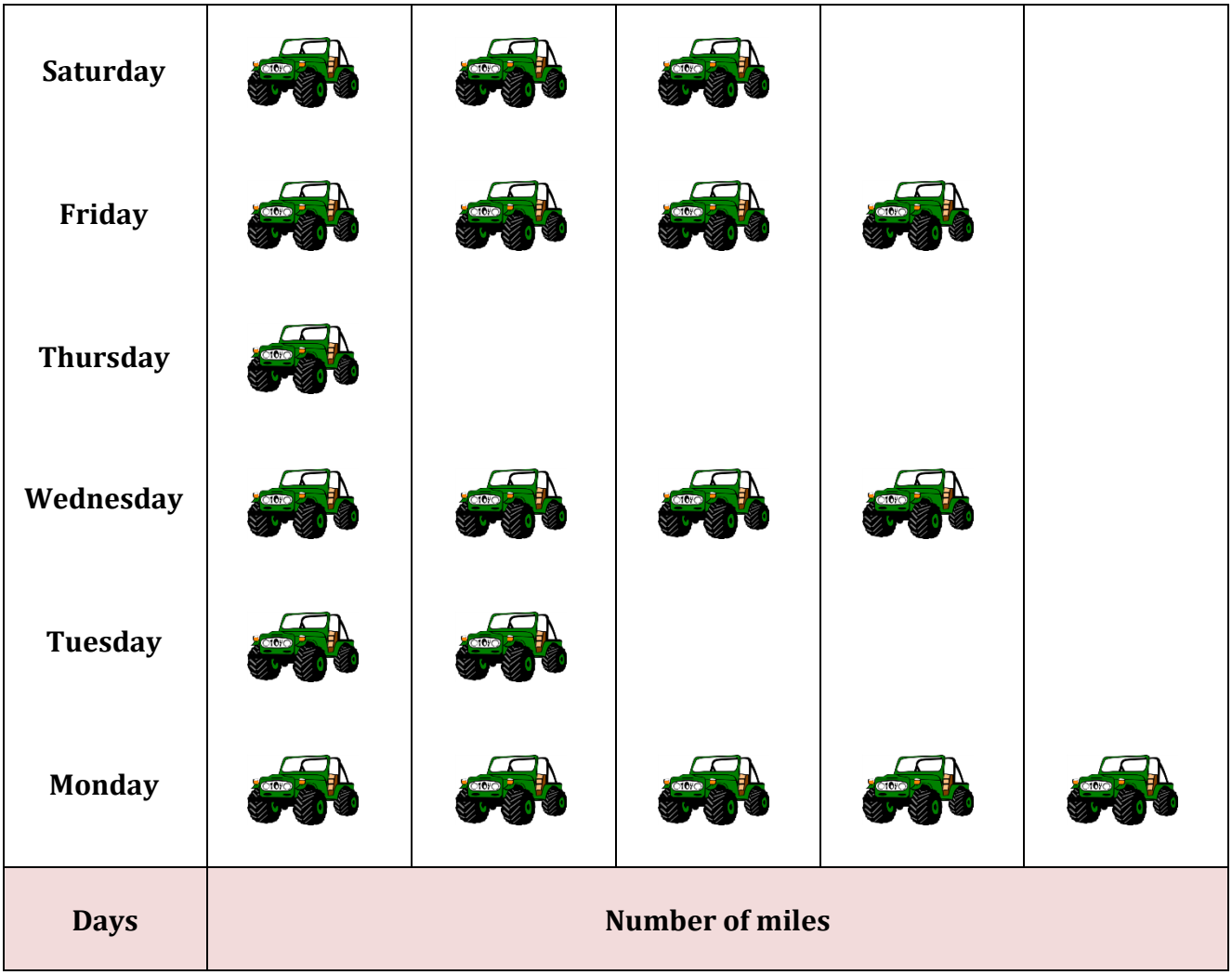

Key

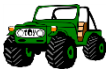

= 200 miles

1) How many miles did vehicle travelled on Tuesday than Thursday?

○ 500 ○ 600 ○ 200 ○ 100

2) How many miles did the vehicle travelled on Friday?

○ 400 ○ 200 ○ 600 ○ 800

3) What day did the vehicle travelled more miles?

○ Wednesday ○ Monday ○ Tuesday ○ Friday

Pictograph - Miles

Name:_____ Date:_____

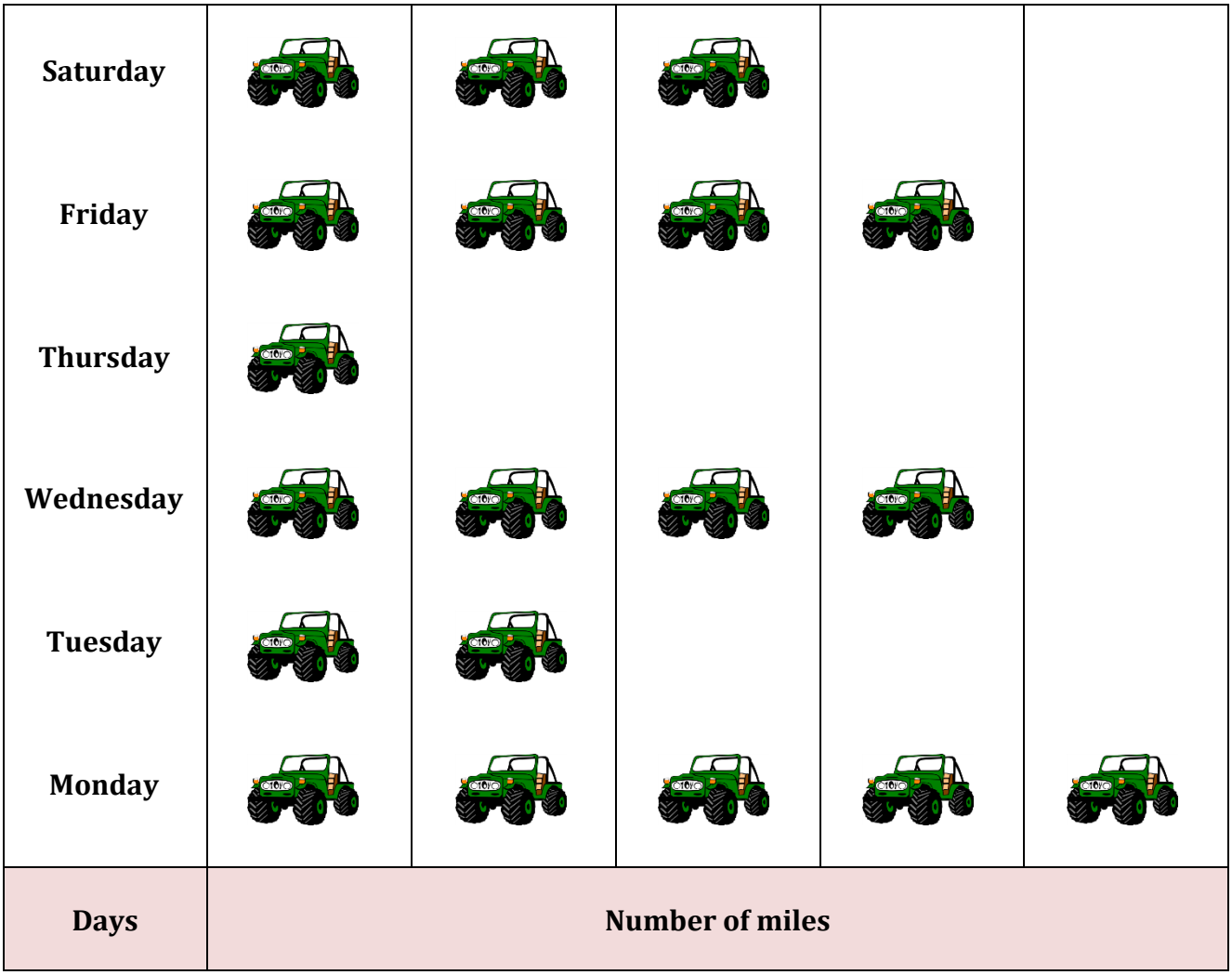

The Pictograph shows miles travelled by vehicle on week days. Use the graph to answer the questions.

Key

= **200 miles**

1) How many miles did vehicle travelled on Tuesday than Thursday?

○ 500 ○ 600 ● 200 ○ 100

2) How many miles did the vehicle travelled on Friday?

○ 400 ○ 200 ○ 600 ● 800

3) What day did the vehicle travelled more miles?

○ Wednesday ● Monday ○ Tuesday ○ Friday