Name: Date:

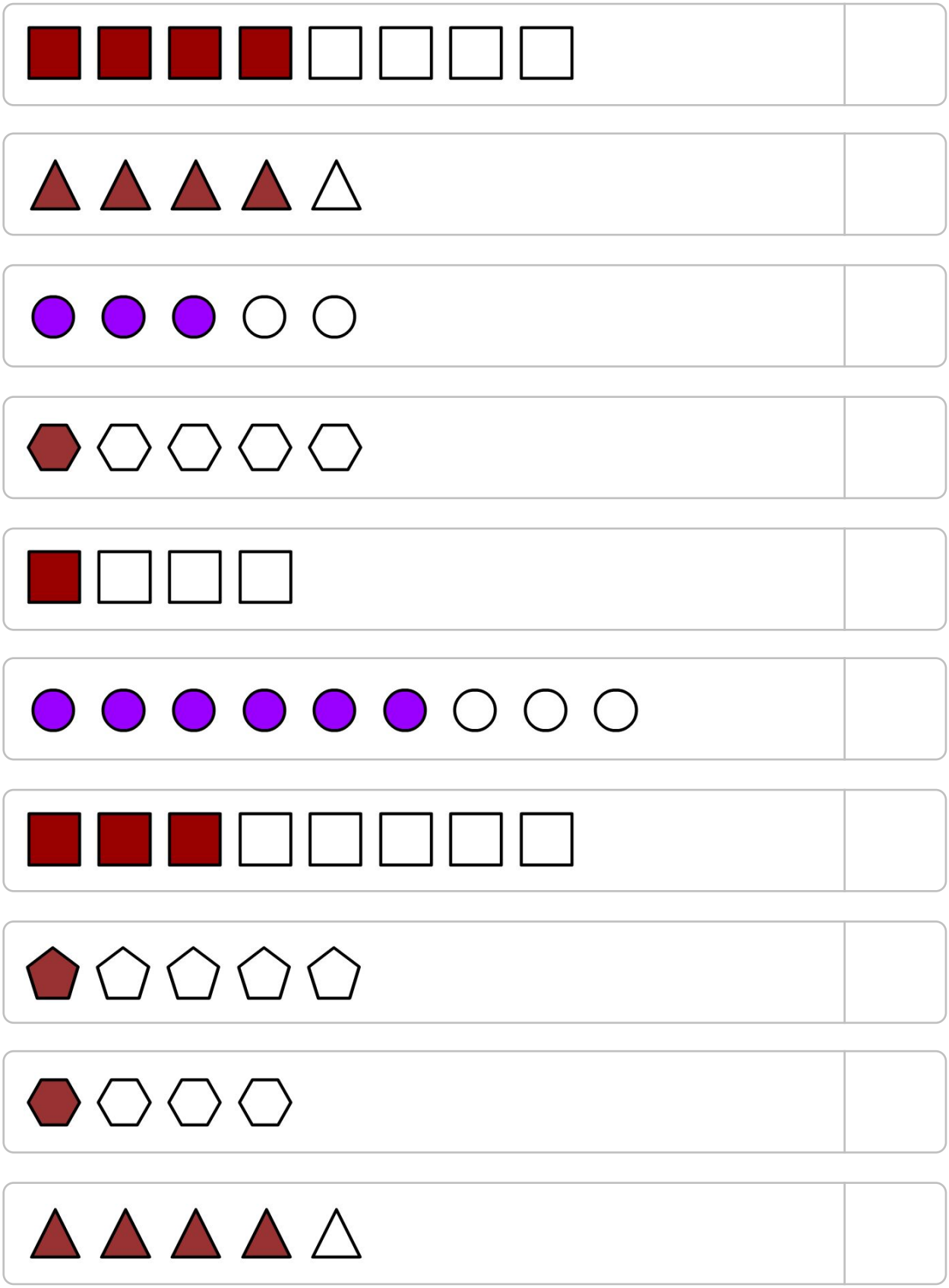

What part is colored? Write the fraction.