Money

Name:_____ Date:_____

Count the money and write the amount.

1)

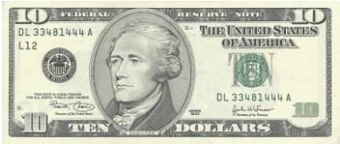

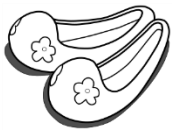

2)

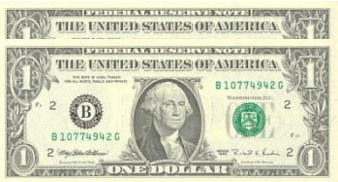

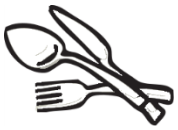

3)

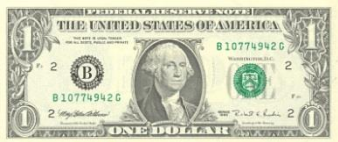

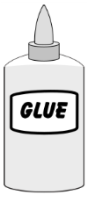

4)

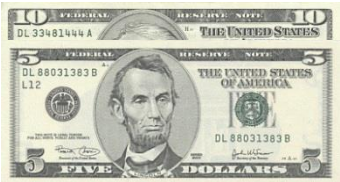

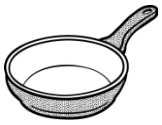

5)

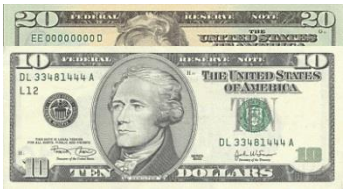

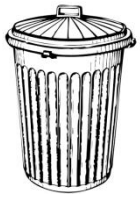

6)

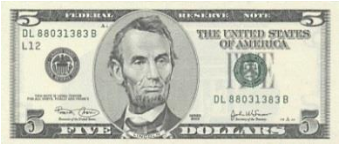

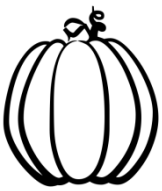

7)

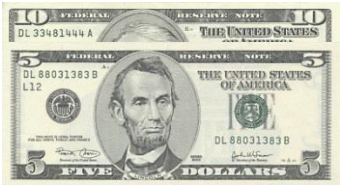

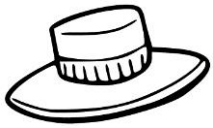

8)

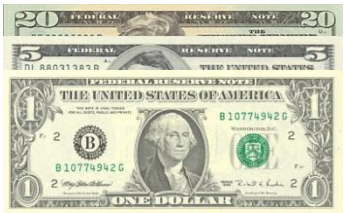

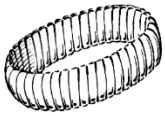

9)

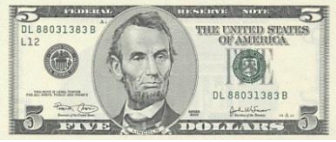

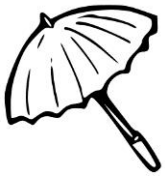

10)

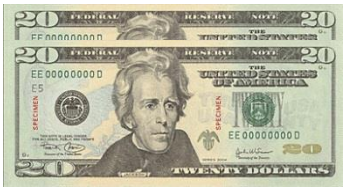

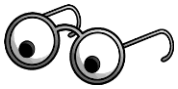

Money

Name:_____ Date:_____

Count the money and write the amount.

1)

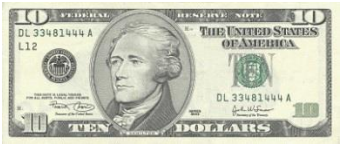

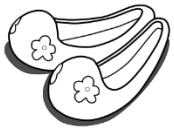

10 $

2)

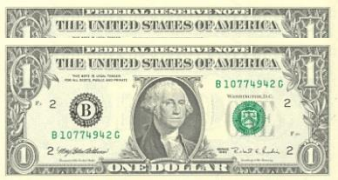

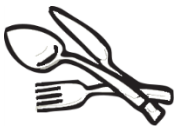

2 $

3)

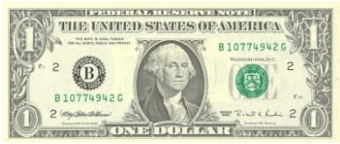

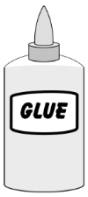

1 $

4)

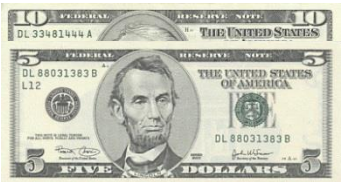

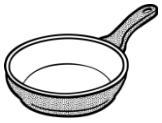

15 $

5)

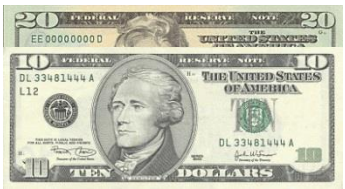

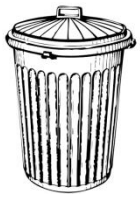

30 $

6)

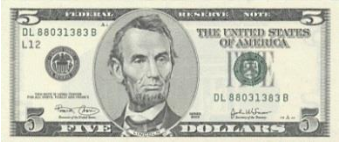

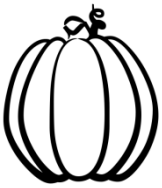

5 $

7)

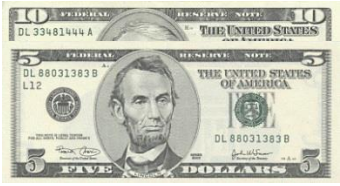

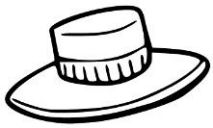

15 $

8)

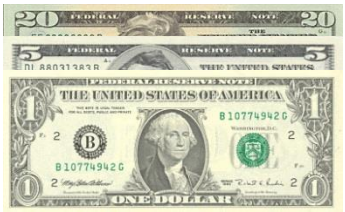

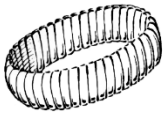

26 $

9)

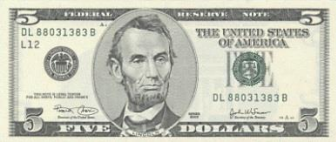

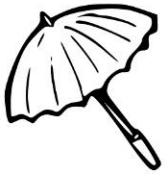

5 $

10)

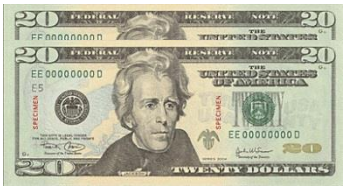

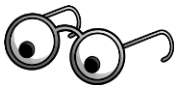

40 $