Name:_____ Date:_____

Money

Count the money and complete the table.

Coins	Value in Cents(¢)	Value in Dollars($)
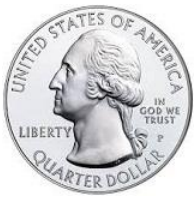		
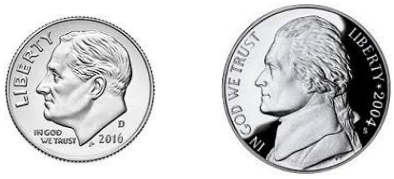		
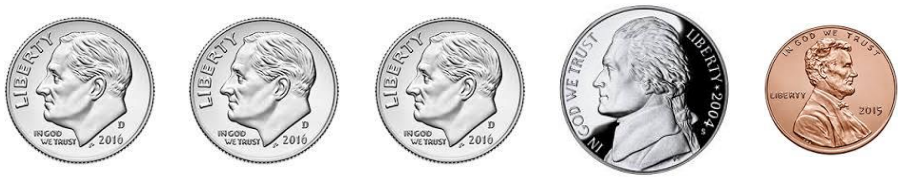		
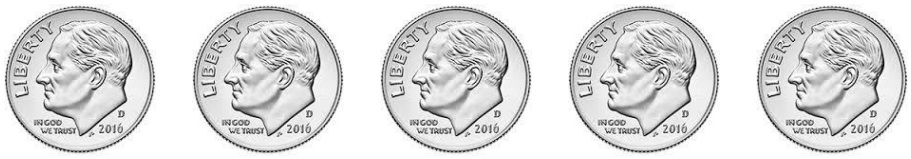		
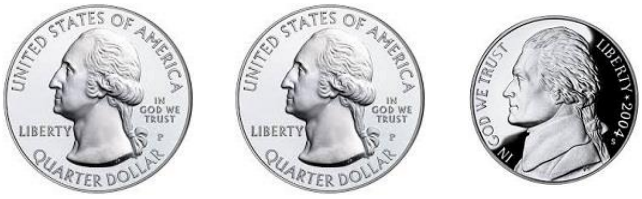		
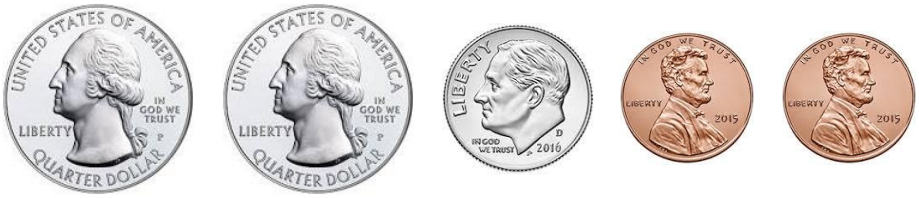		

Name:_____ Date:_____

Money

Count the money and complete the table.

Coins	Value in Cents(¢)	Value in Dollars($)
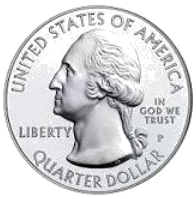	25	0.25
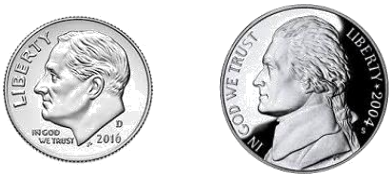	15	0.15
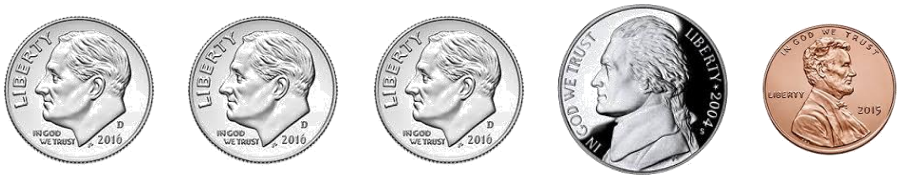	36	0.36
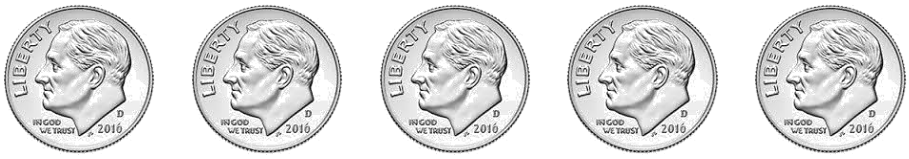	50	0.50
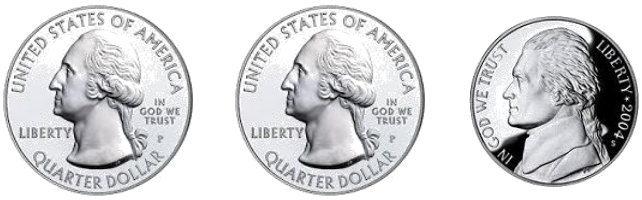	55	0.55
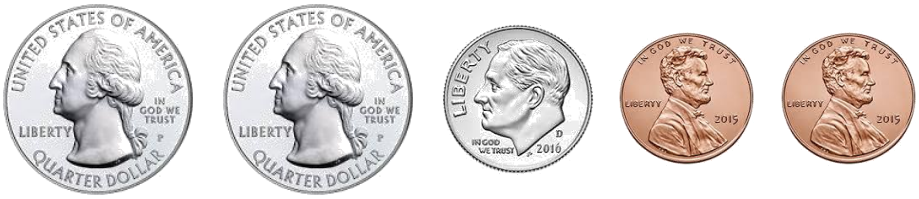	62	0.62