Name:_____ Date:_____

Ratio: Part to Part

Write the ratio of cats to flowers.

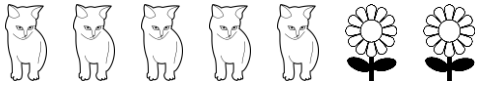 _____

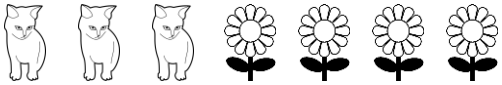 _____

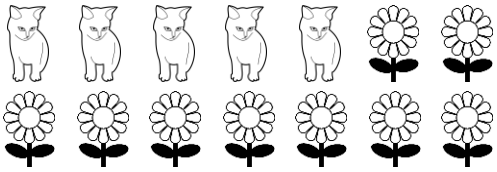 _____

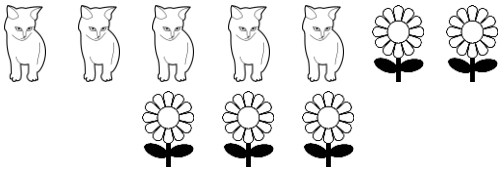 _____

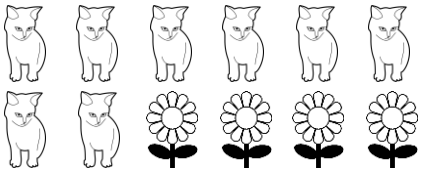 _____

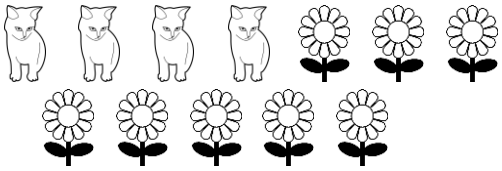 _____

Find each ratio and simplify, if necessary.

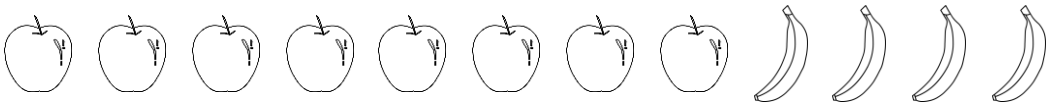

The Ratio of 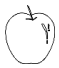 to 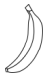 = _____ = _____

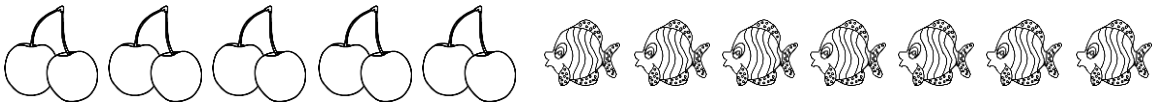

The Ratio of 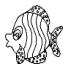 to 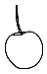 = _____ = _____

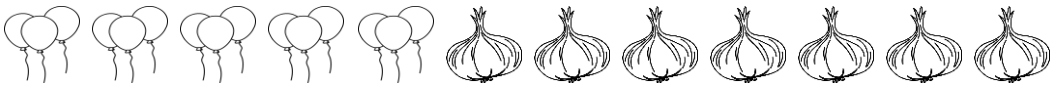

The Ratio of 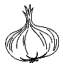 to 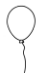 = _____ = _____

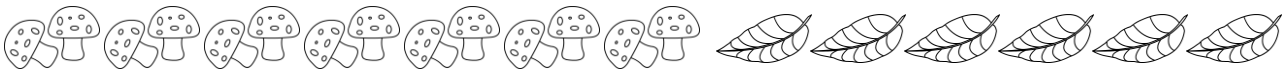

The Ratio of 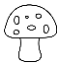 to 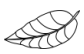 = _____ = _____

Name:_____ Date:_____

Ratio: Part to Part

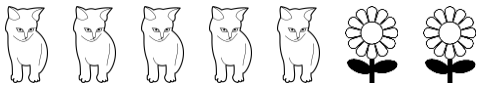

Write the ratio of cats to flowers.

5 : 2

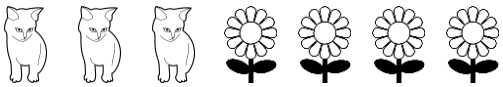

3 : 4

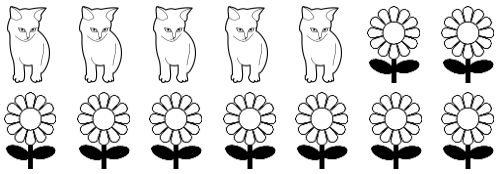

5 : 9

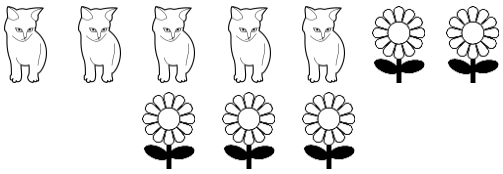

5 : 5

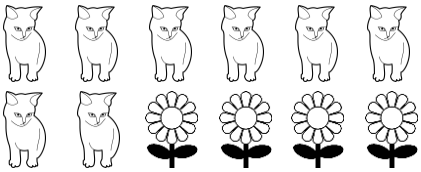

8 : 4

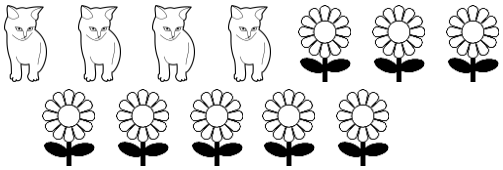

4 : 8

Find each ratio and simplify, if necessary.

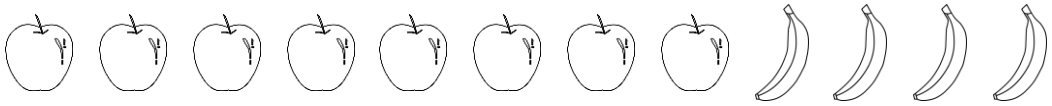

The Ratio of 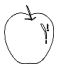 to 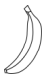 = **8 to 4** = **2 to 1**

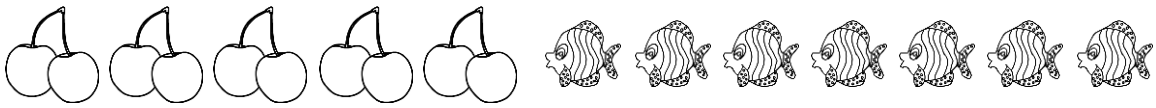

The Ratio of 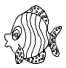 to 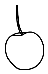 = **7 to 10**

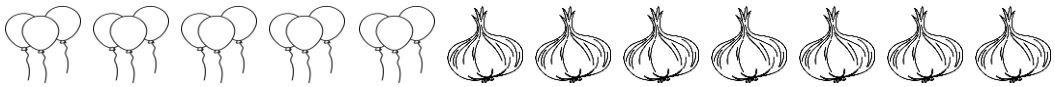

The Ratio of 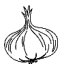 to 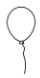 = **7 to 15**

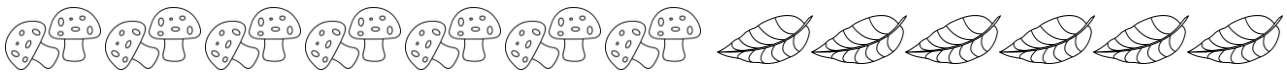

The Ratio of 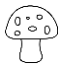 to 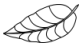 = **14 to 6** = **7 to 3**