Name:_____ Date:_____

Subtraction on Number Line

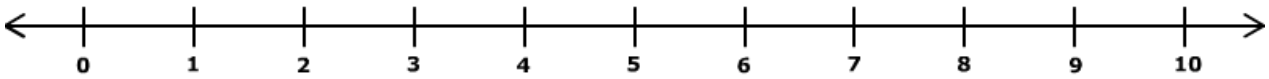

Use the number line to solve the problems

7 - 5 =

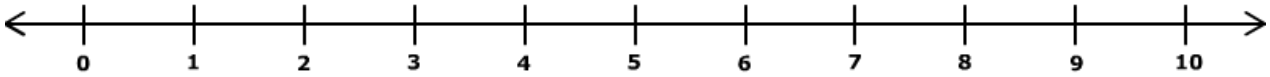

10 - 7 =

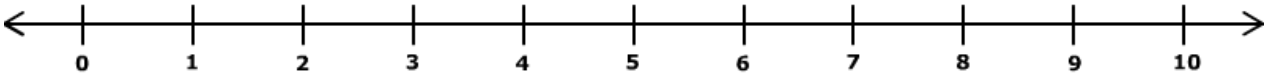

8 - 4 =

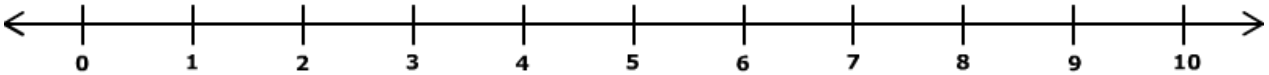

10 - 2 =

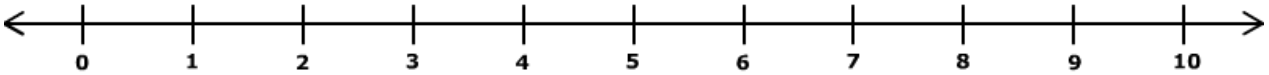

9 - 7 =

Name:_____ Date:_____

Subtraction on Number Line

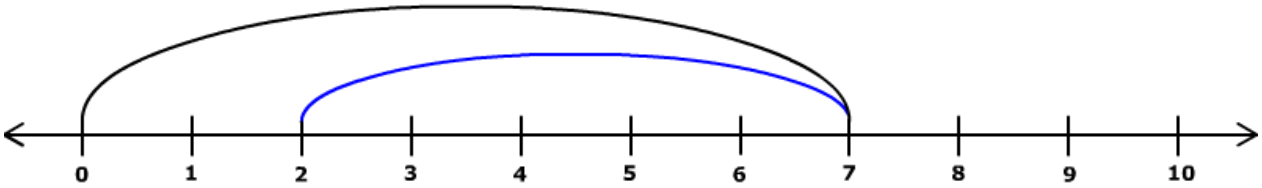

Use the number line to solve the problems

7 - 5 = 2

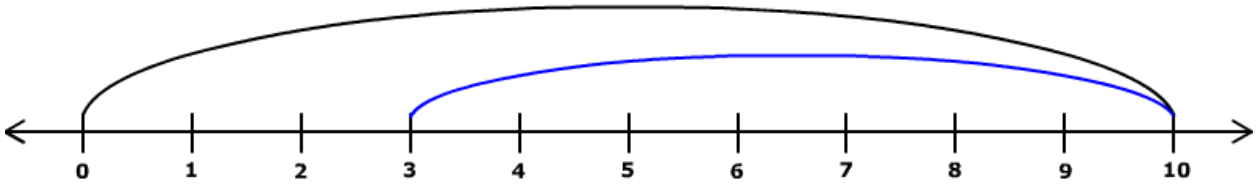

10 - 7 = 3

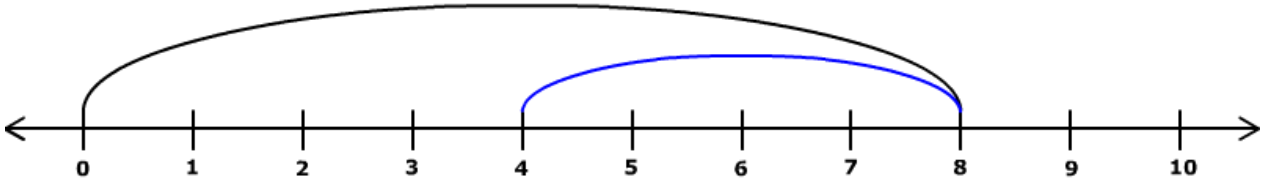

8 - 4 = 4

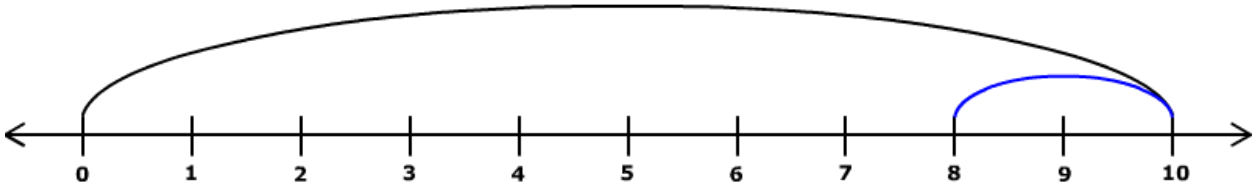

10 - 2 = 8

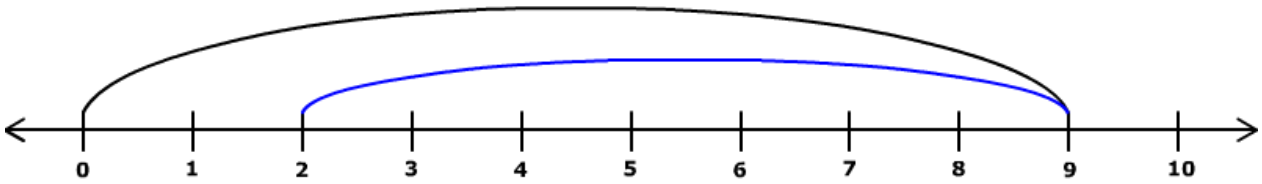

9 - 7 = 2