Name:_____ Date:_____

Subtraction

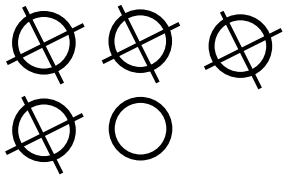

5 – 4 = __1__

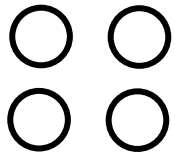

4 – 1 = ____

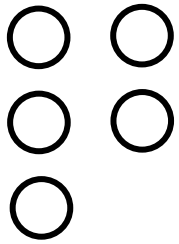

5 – 5 = ____

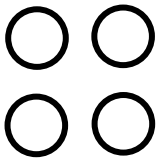

4 – 0 = ____

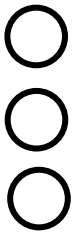

3 – 2 = ____

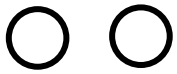

2 – 1 = ____

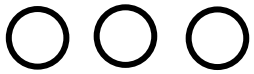

3 – 3 = ____

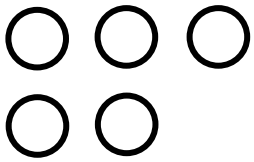

5 – 2 = ____

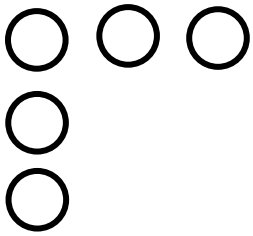

5 – 1 = ____

Name:_____ Date:_____

Subtraction

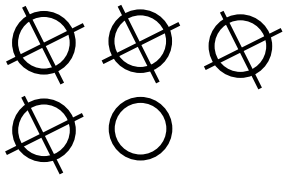

5 – 4 = __1__

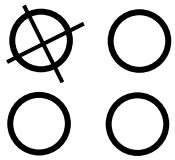

4 – 1 = __3__

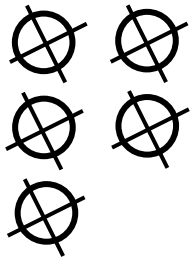

5 – 5 = __0__

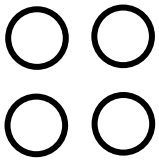

4 – 0 = __4__

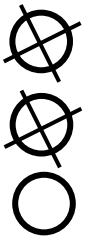

3 – 2 = __1__

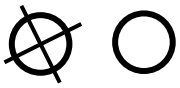

2 – 1 = __1__

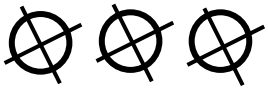

3 – 3 = __0__

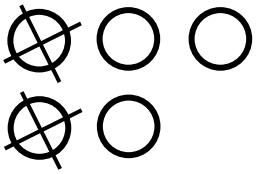

5 – 2 = __3__

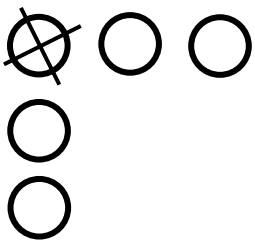

5 – 1 = __4__