Name:_____ Date:_____

Liquid Measurements

1. 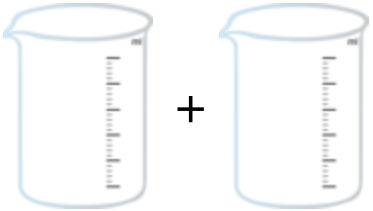
370 ml + 1.5 litres = _____ litres

2. 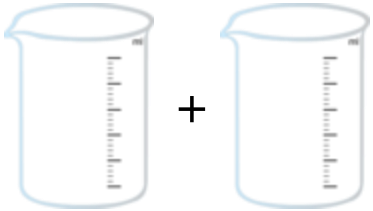
710 ml + 140 ml = _____ ml

3. 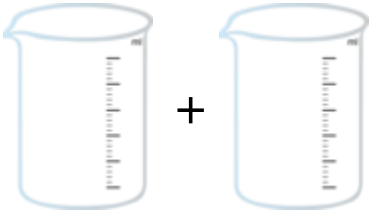
470 ml + 90 ml = _____ ml

4. 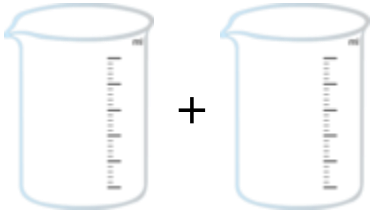
820 ml + 170 ml = _____ ml

5. 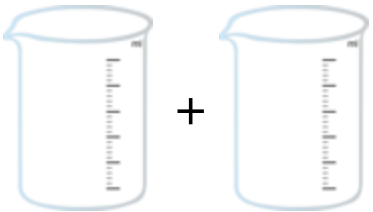
340 ml + 70 ml = _____ ml

6. 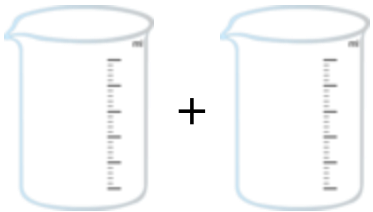
160 ml + 900 ml = _____ litres

7. 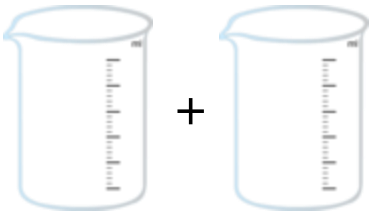
780 ml + 40 ml = _____ ml

8. 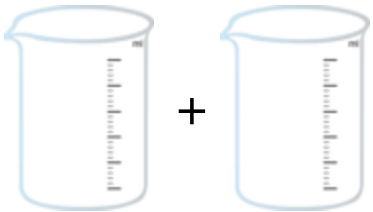
260 ml + 940 ml = _____ litres

9. 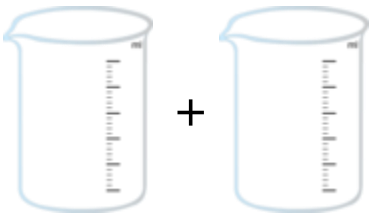
300 ml + 1.1 litre = _____ litres

10. 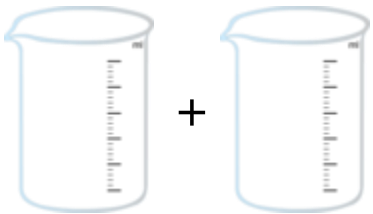
410 ml + 50 ml = _____ ml

Name:_____ Date:_____

Liquid Measurements

1. 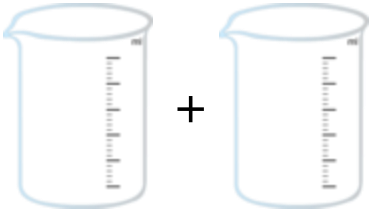
370 ml + 1.5 litres = 1.87 litres

2. 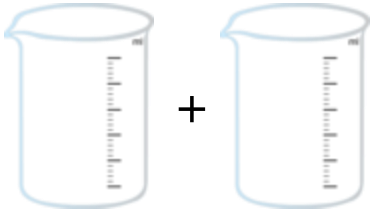
710 ml + 140 ml = 850 ml

3. 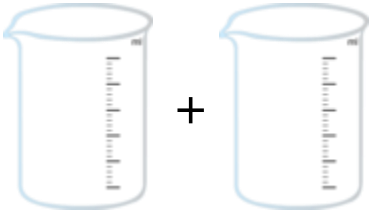
470 ml + 90 ml = 560 ml

4. 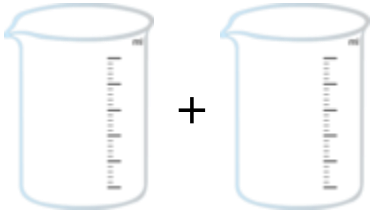
820 ml + 170 ml = 990 ml

5. 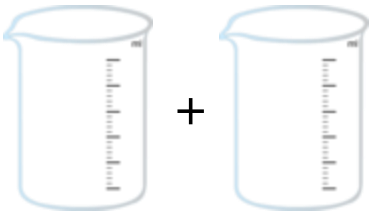
340 ml + 70 ml = 410 ml

6. 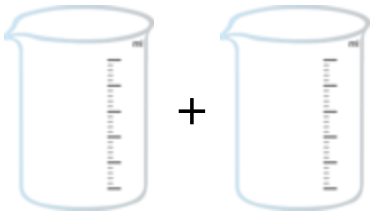
160 ml + 900 ml = 1.06 litres

7. 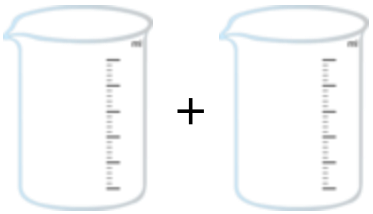
780 ml + 40 ml = 820 ml

8. 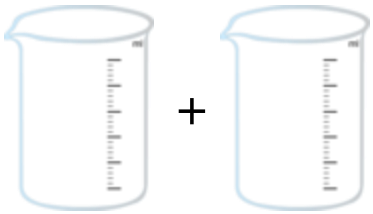
260 ml + 940 ml = 1.2 litres

9. 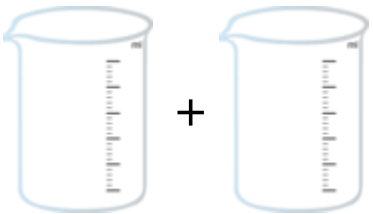
300 ml + 1.1 litre = 1.4 litres

10. 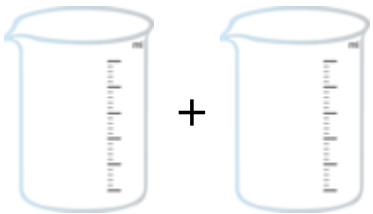
410 ml + 50 ml = 460 ml