# Which Holds More?

Name:_____ Date:_____

Circle the set that holds more.

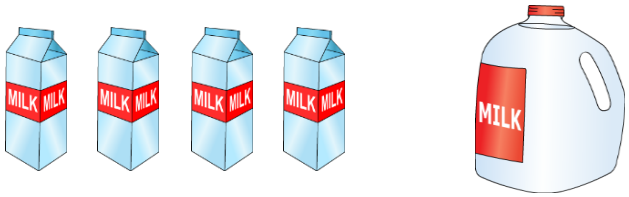


4 quarts = 1 gallon

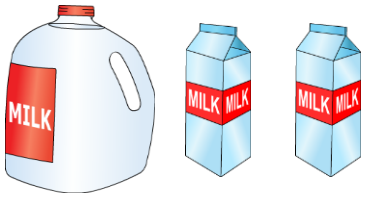


or

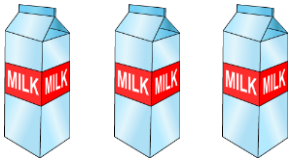


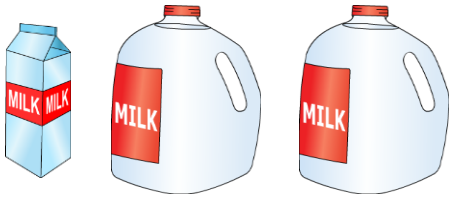


or

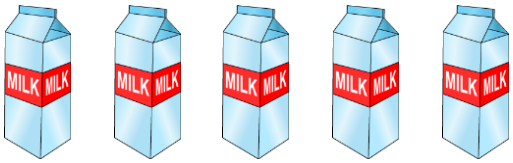


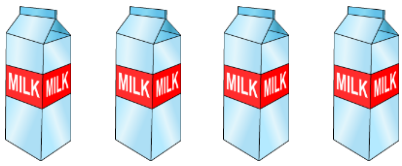


or

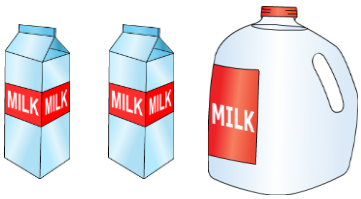


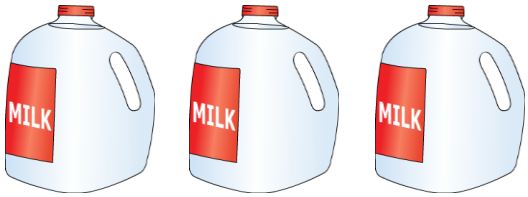


or

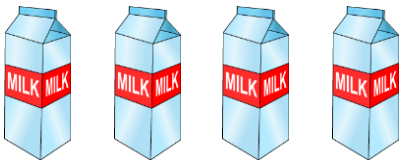


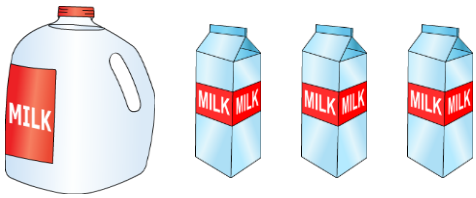


or

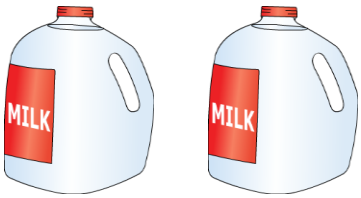

# Which Holds More?

Name:_____ Date:_____

Circle the set that holds more.

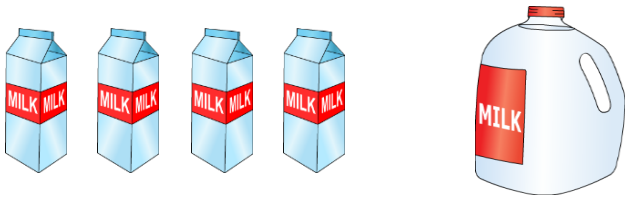


4 quarts = 1 gallon

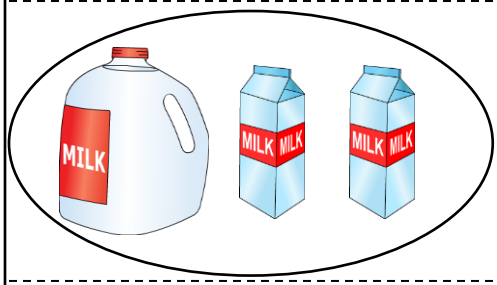


or

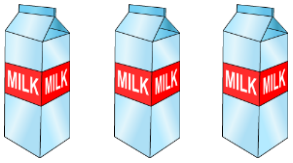


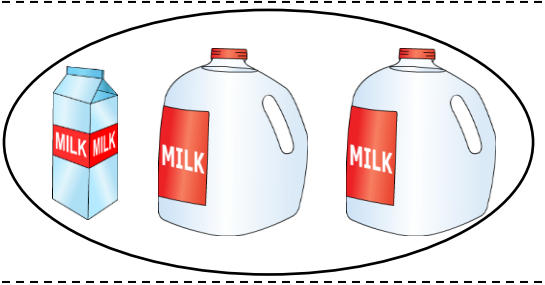


or

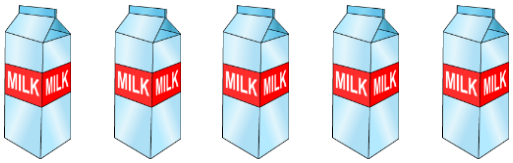


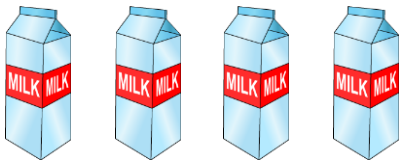


or

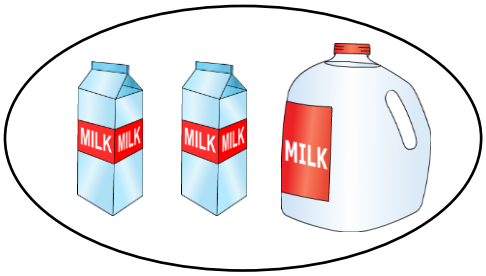


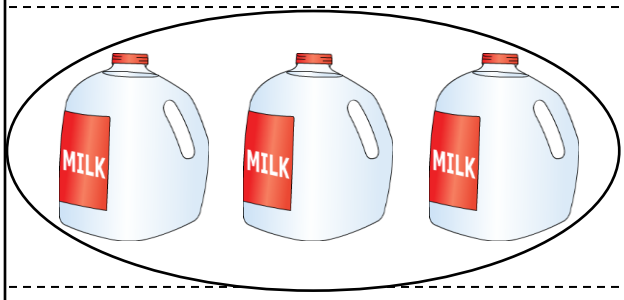


or

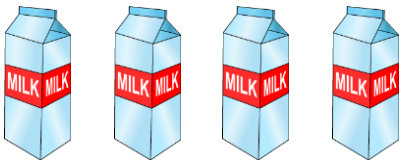


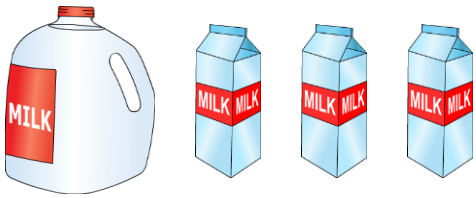


or

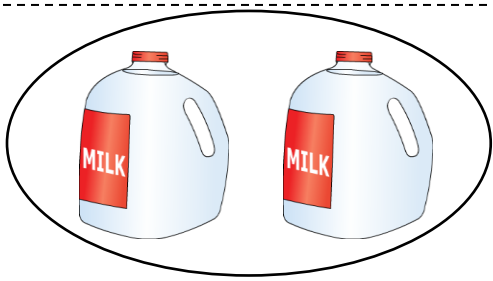