Which Holds More?

Name:_____ Date:_____

Circle the set that holds more.

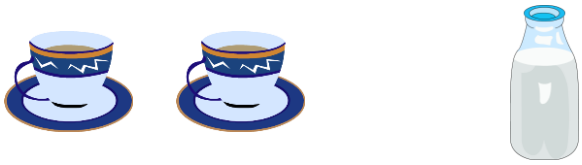

2 cups = 1 pint

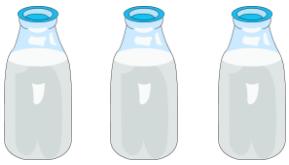

or

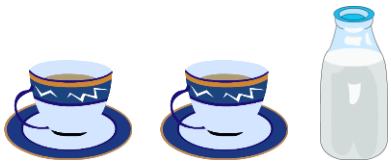

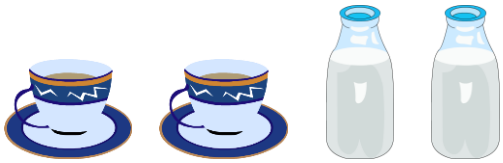

or

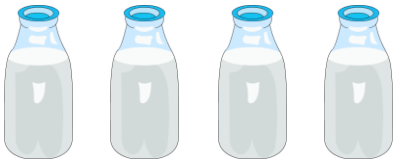

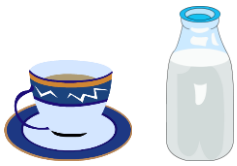

or

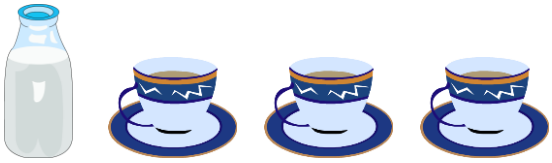

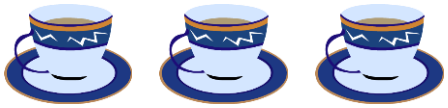

or

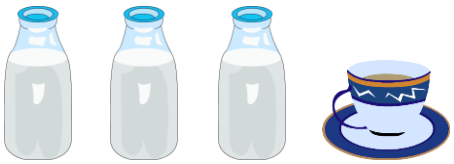

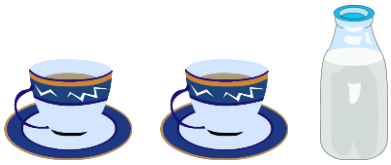

or

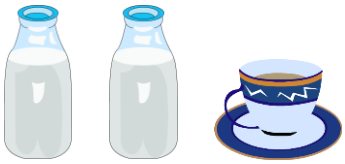

Which Holds More?

Name:_____ Date:_____

Circle the set that holds more.

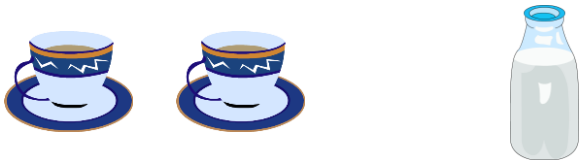

2 cups = 1 pint

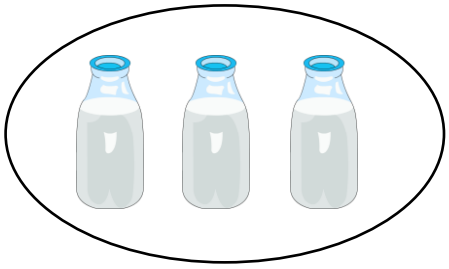

or

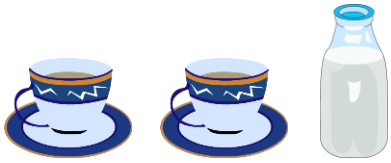

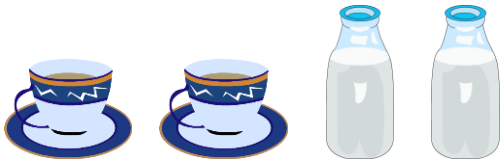

or

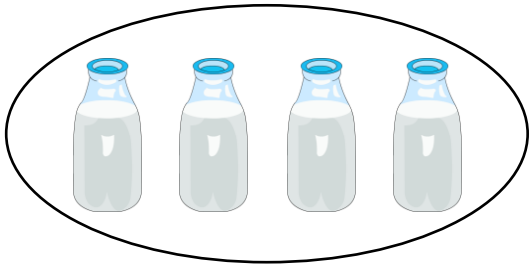

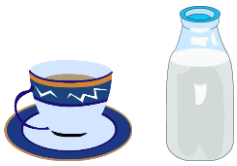

or

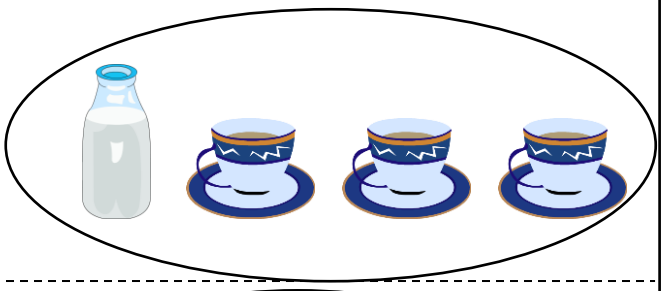

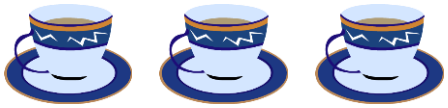

or

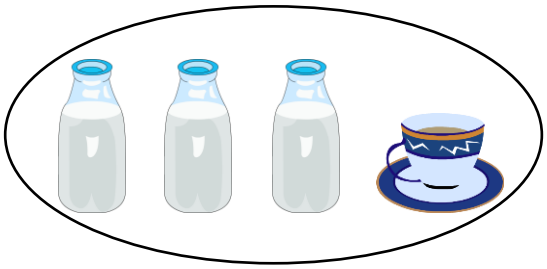

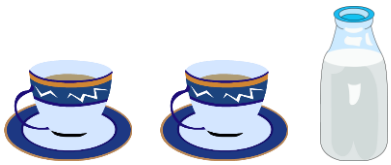

or

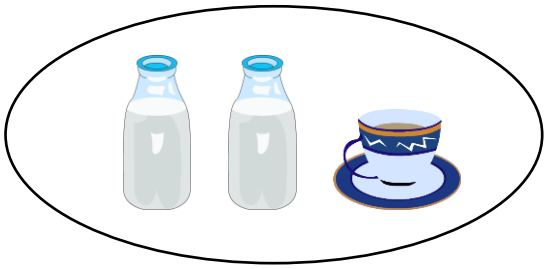