Which Holds More?

Name:_____ Date:_____

Circle the set that holds more.

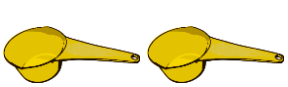

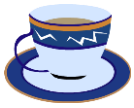

2 spoons = 1 cup

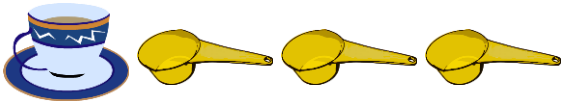

or

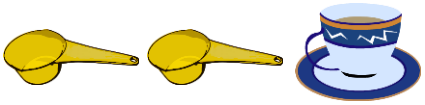

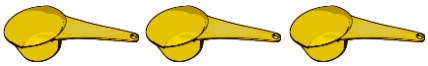

or

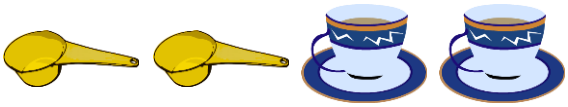

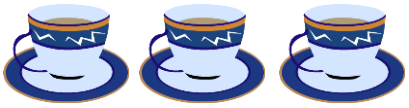

or

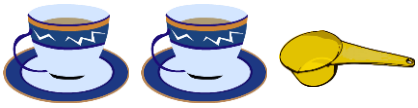

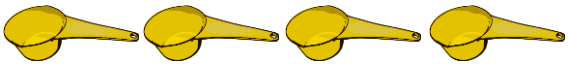

or

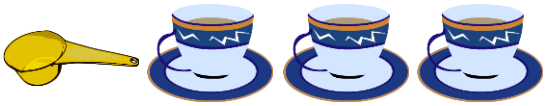

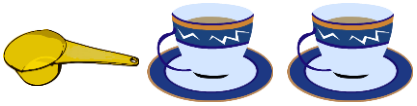

or

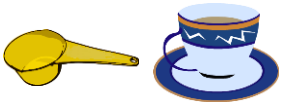

Which Holds More?

Name:_____ Date:_____

Circle the set that holds more.

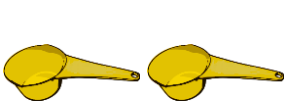

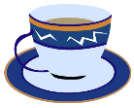

2 spoons = 1 cup

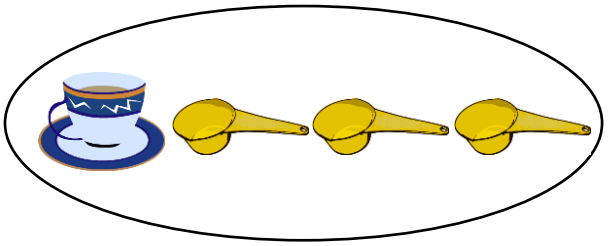

or

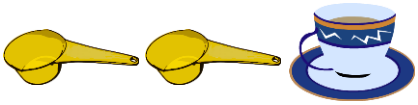

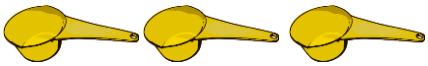

or

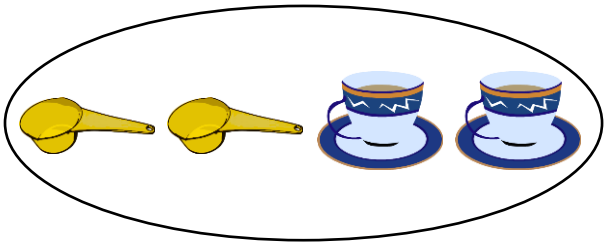

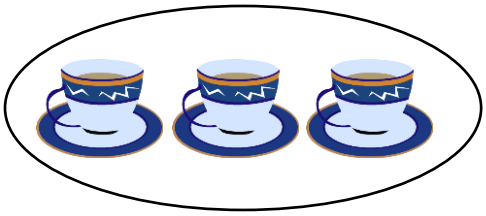

or

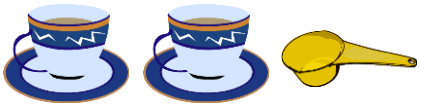

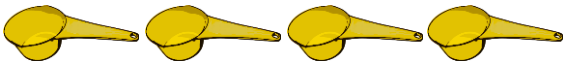

or

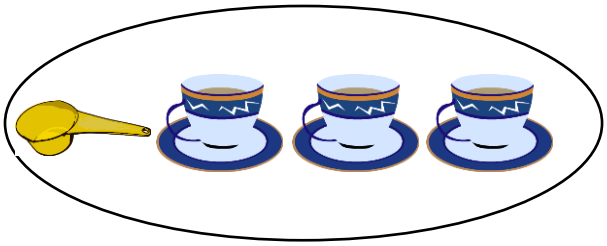

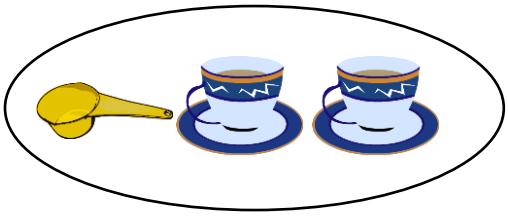

or

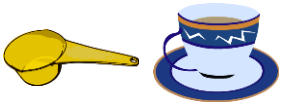