Name:_____ Date:_____

Minute Hand

Draw the minute hand for each clock.

1.

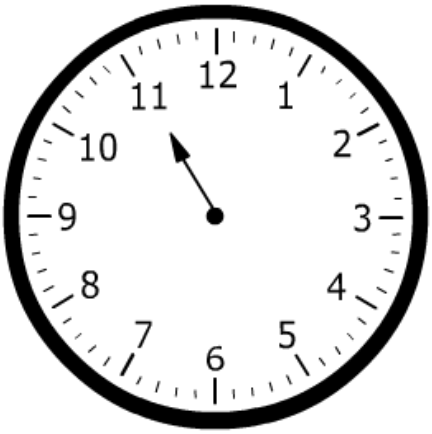

11:00

2.

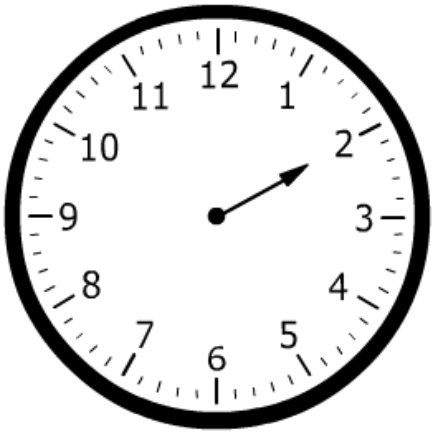

2:00

3.

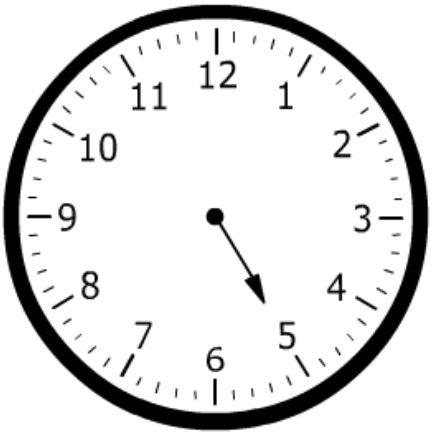

5:00

4.

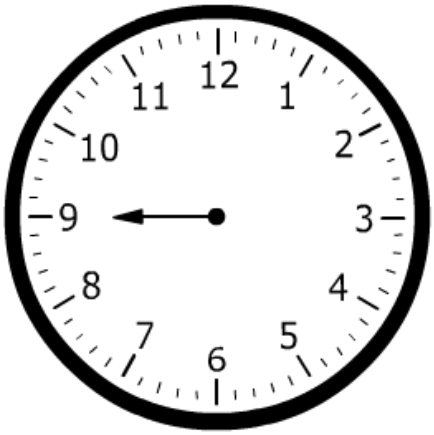

9:00

5.

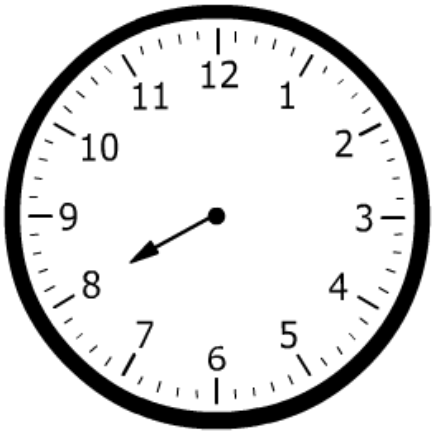

8:00

6.

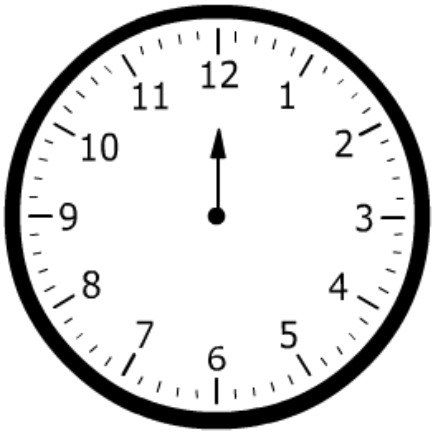

12:00

Name:_____ Date:_____

Minute Hand

Draw the minute hand for each clock.

1.

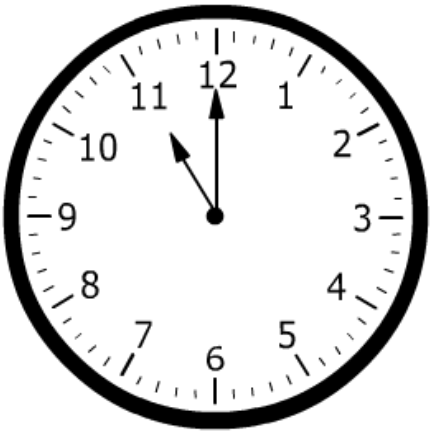

11:00

2.

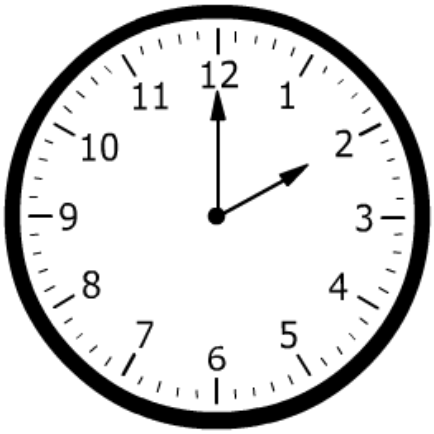

2:00

3.

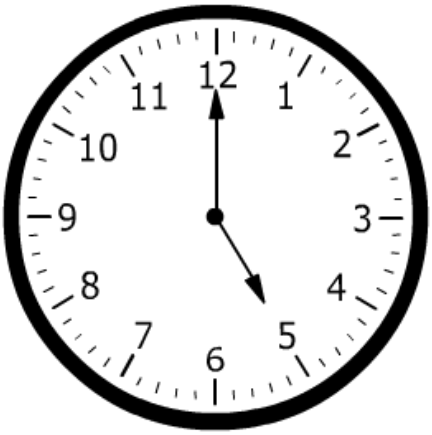

5:00

4.

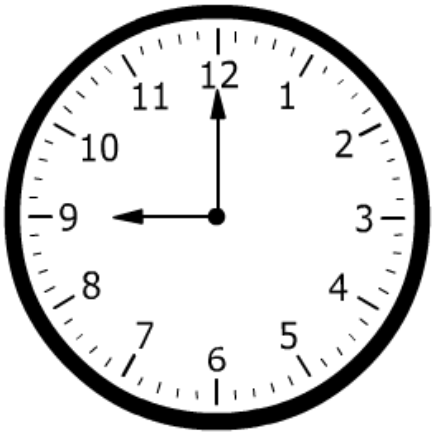

9:00

5.

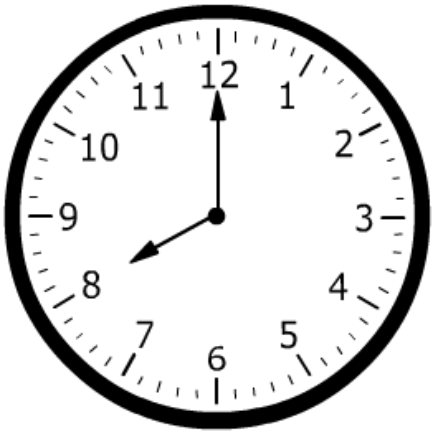

8:00

6.

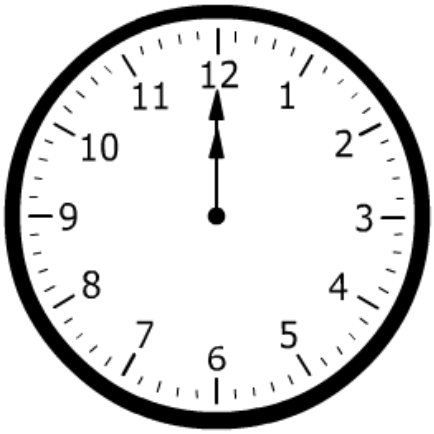

12:00