Name:_____ Date:_____

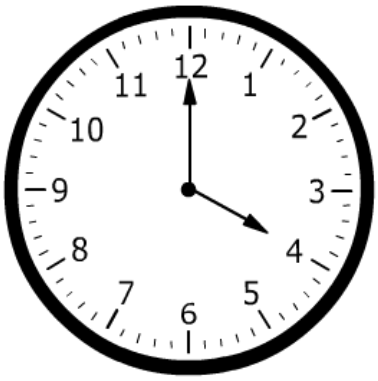

Write the time shown on each clock in two ways.

_____

_____ O' clock.

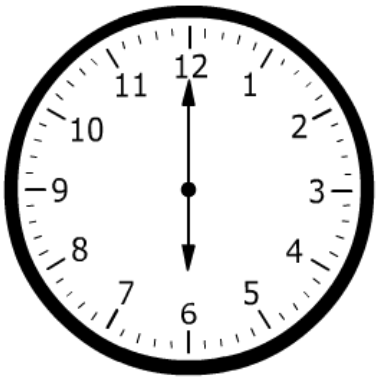

_____

_____ O' clock.

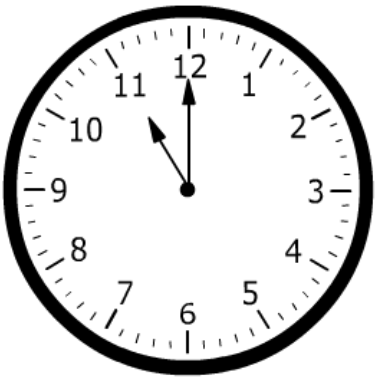

_____

_____ O' clock.

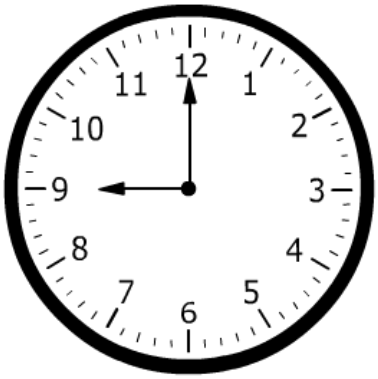

_____

_____ O' clock.

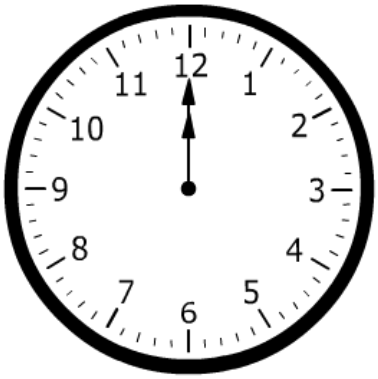

_____

_____ O' clock.

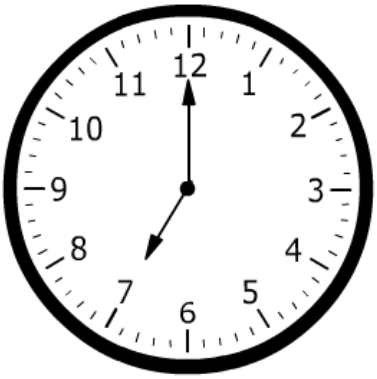

_____

_____ O' clock.

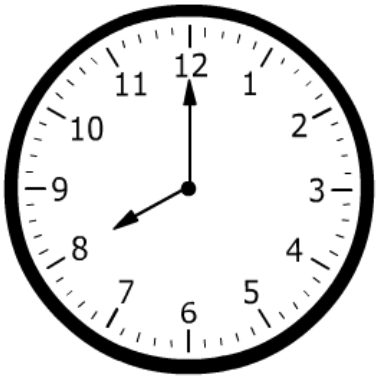

_____

_____ O' clock.

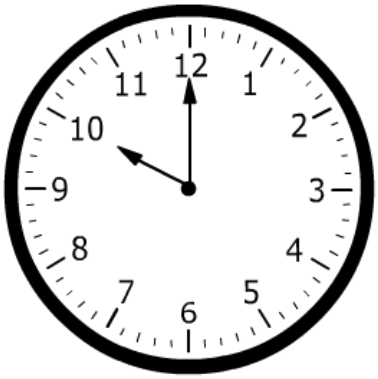

_____

_____ O' clock.

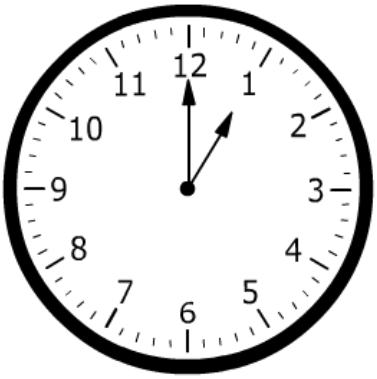

_____

_____ O' clock.

Name:_____ Date:_____

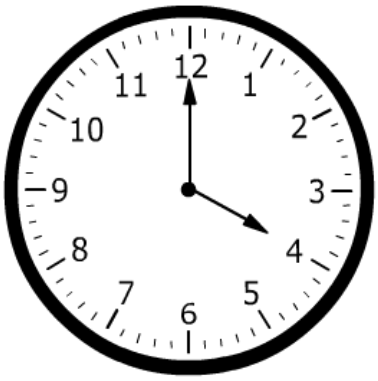

Write the time shown on each clock in two ways.

4:00

4 O' clock.

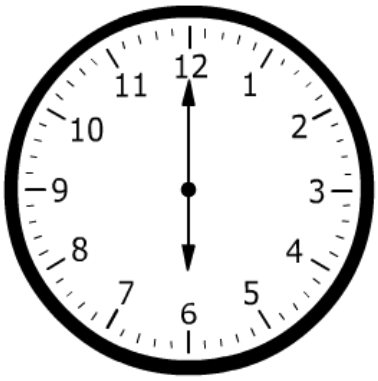

6:00

6 O' clock.

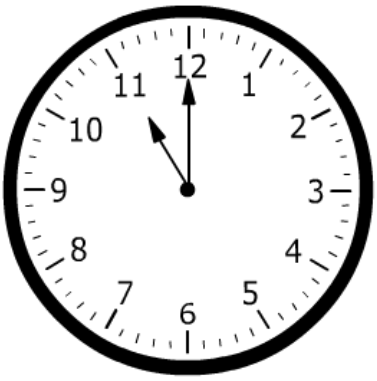

11:00

11 O' clock.

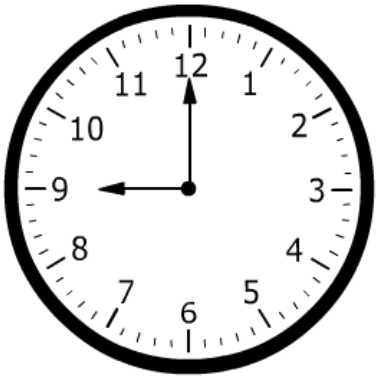

9:00

9 O' clock.

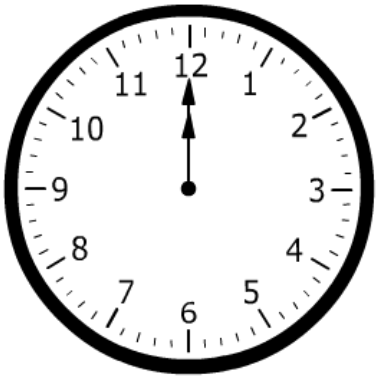

12:00

12 O' clock.

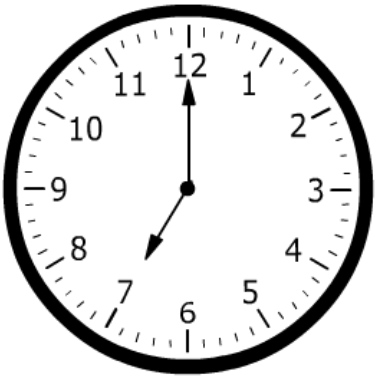

7:00

7 O' clock.

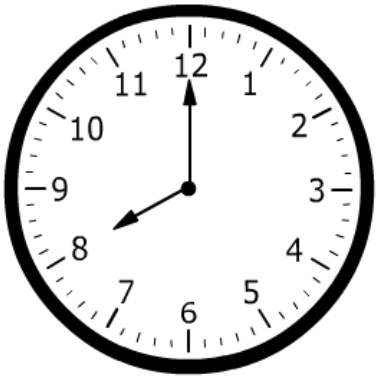

8:00

8 O' clock.

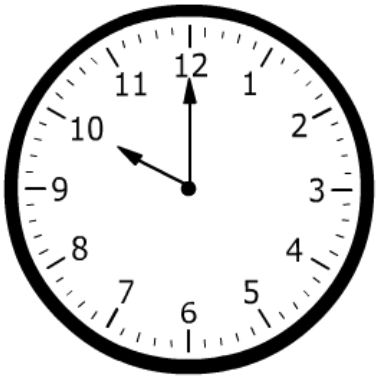

10:00

10 O' clock.

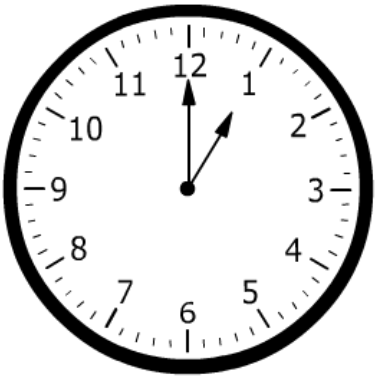

1:00

1 O' clock.