Name:_____ Date:_____

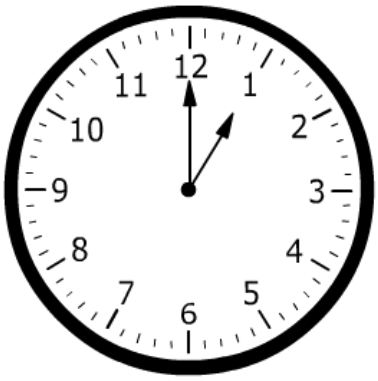

Write the time shown on each clock in two ways.

_____

_____ O' clock.

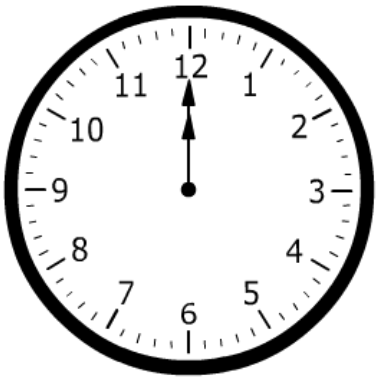

_____

_____ O' clock.

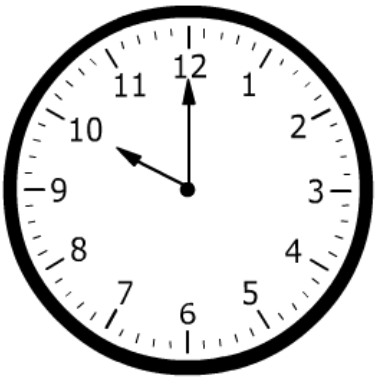

_____

_____ O' clock.

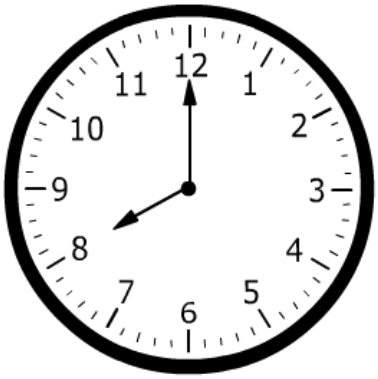

_____

_____ O' clock.

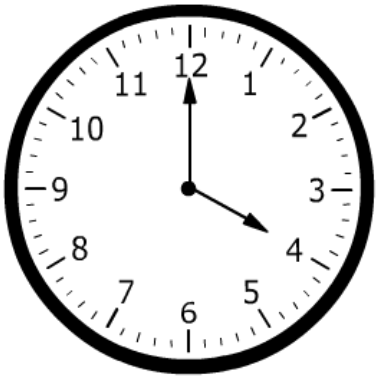

_____

_____ O' clock.

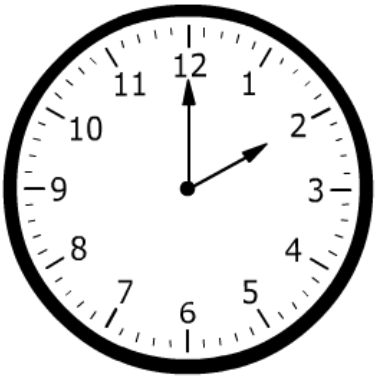

_____

_____ O' clock.

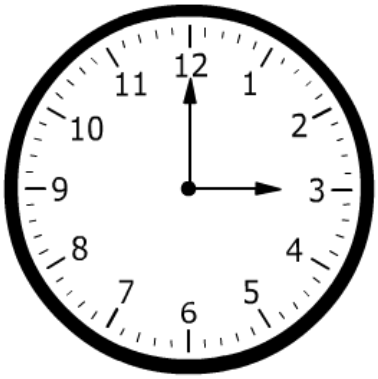

_____

_____ O' clock.

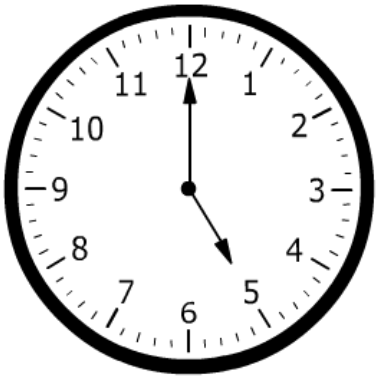

_____

_____ O' clock.

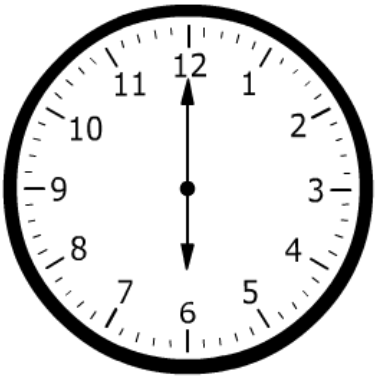

_____

_____ O' clock.

Name:_____ Date:_____

Write the time shown on each clock in two ways.

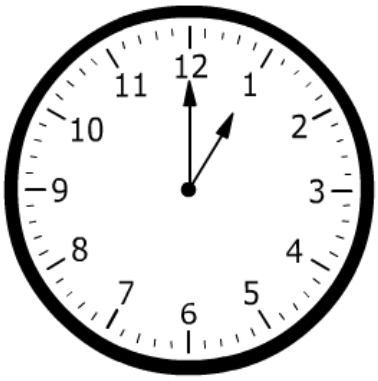

1:00

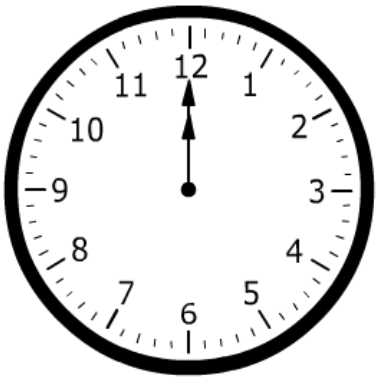

1 O' clock.

12:00

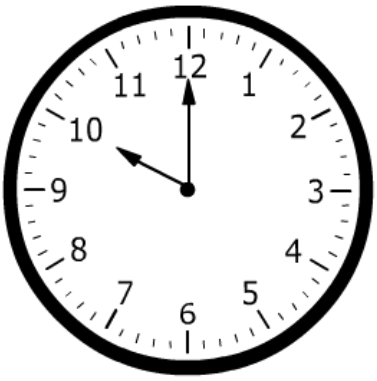

12 O' clock.

10:00

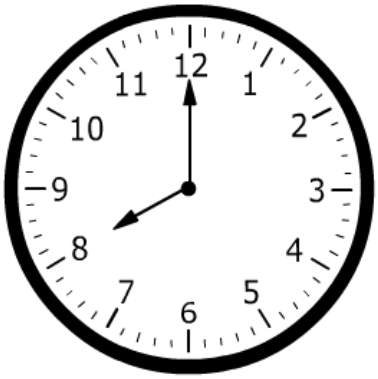

10 O' clock.

8:00

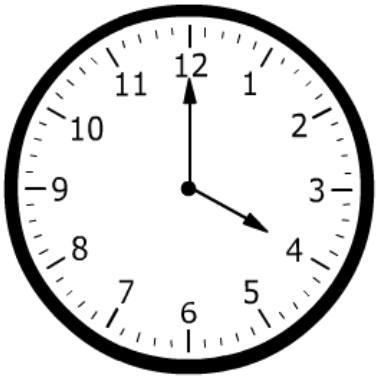

8 O' clock.

4:00

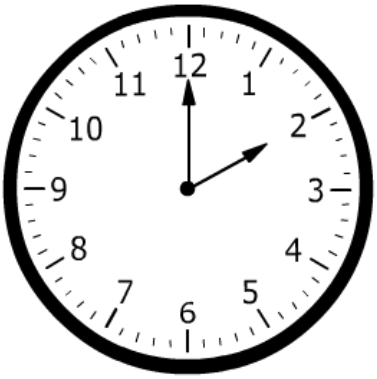

4 O' clock.

2:00

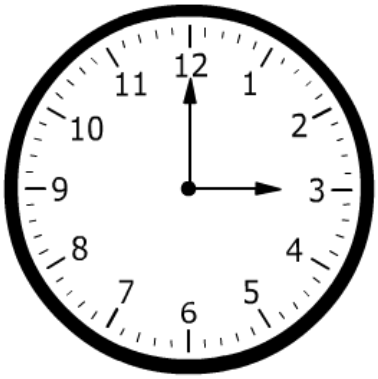

2 O' clock.

3:00

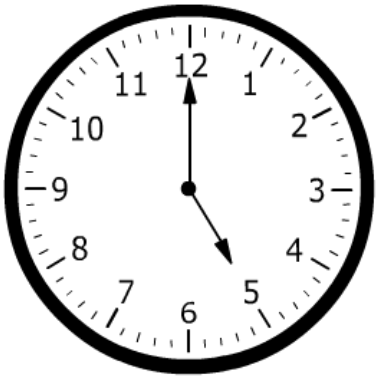

3 O' clock.

5:00

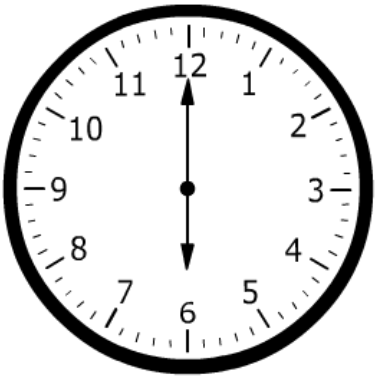

5 O' clock.

6:00

6 O' clock.