Name:_____ Date:_____

Write the time for each clock and draw the next clock in each pattern.

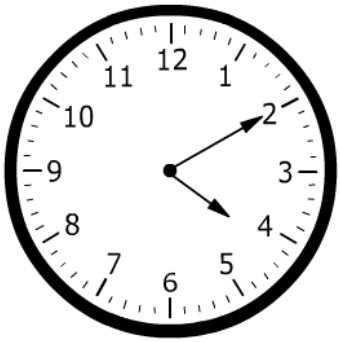

_____

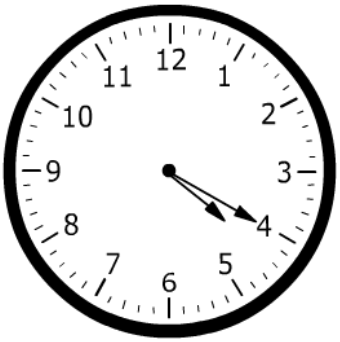

_____

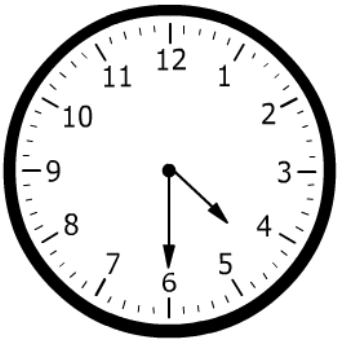

_____

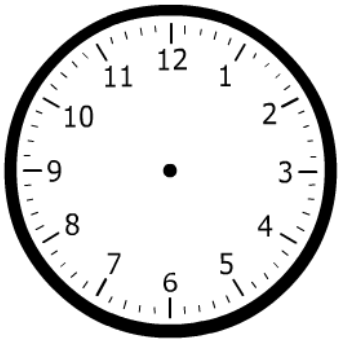

_____

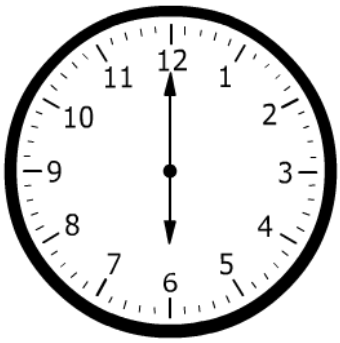

_____

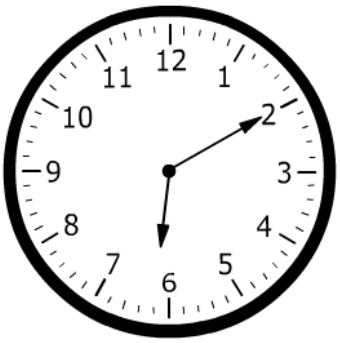

_____

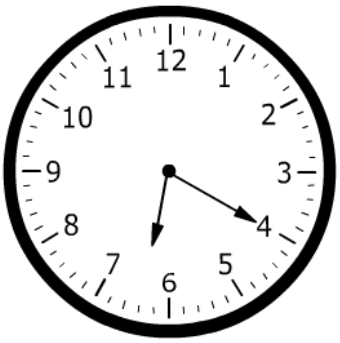

_____

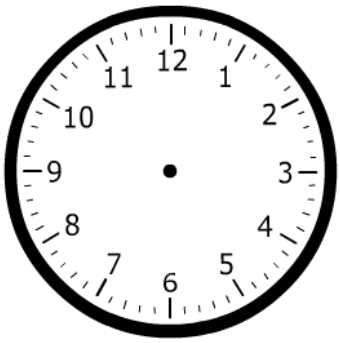

_____

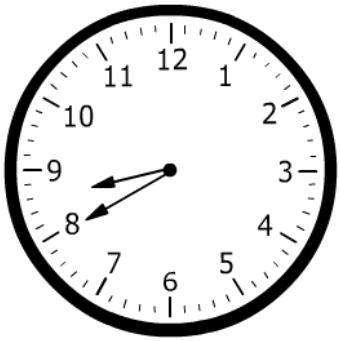

_____

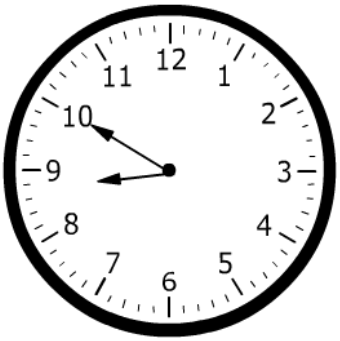

_____

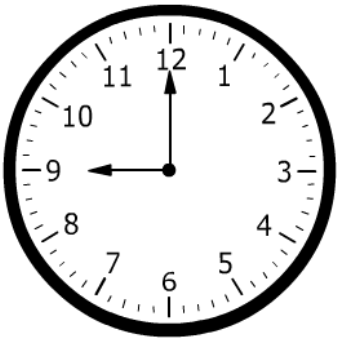

_____

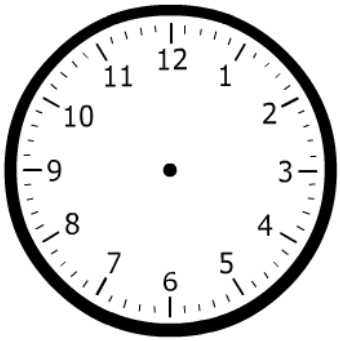

_____

Name:_____ Date:_____

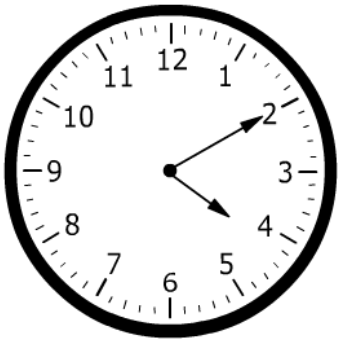

Write the time for each clock and draw the next clock in each pattern.

4:10

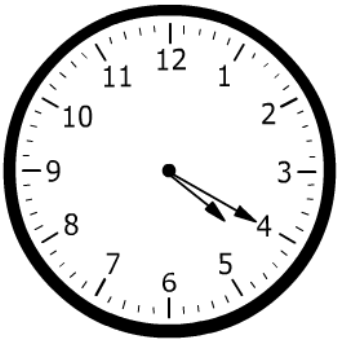

4:20

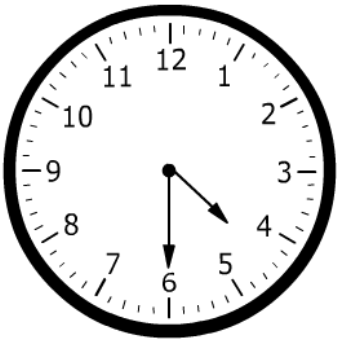

4:30

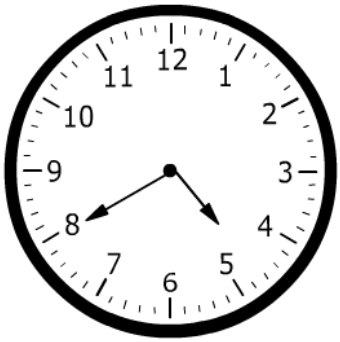

4:40

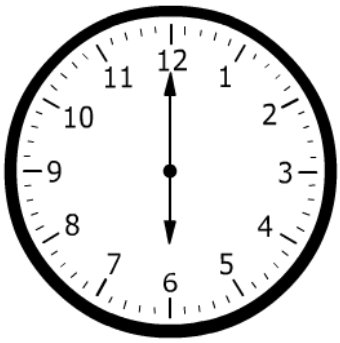

6:00

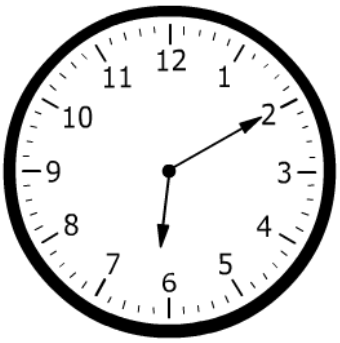

6:10

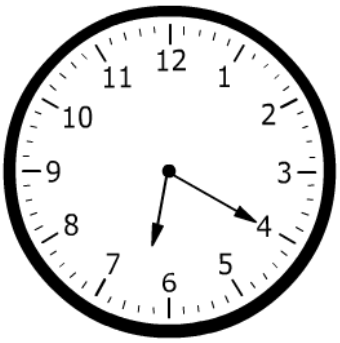

6:20

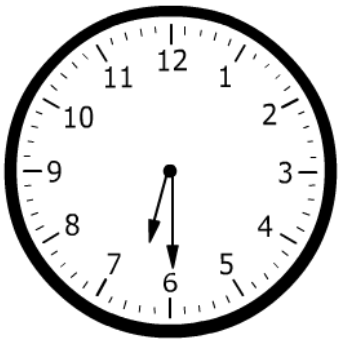

6:30

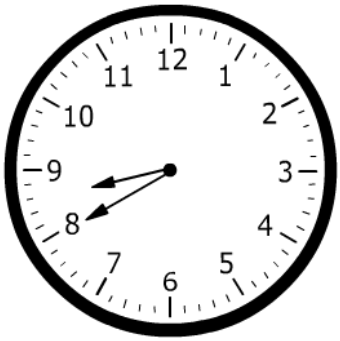

8:40

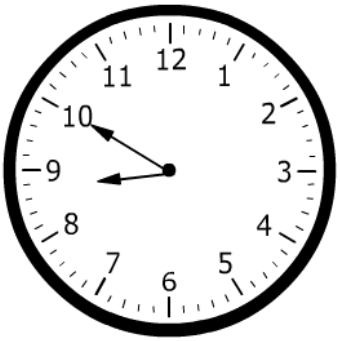

8:50

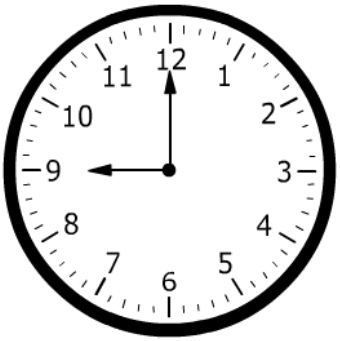

9:00

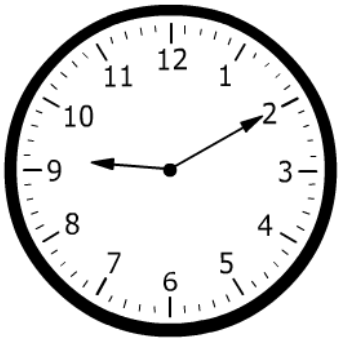

9:10