Name:_____ Date:_____

Write the time for each clock and draw the next clock in each pattern.

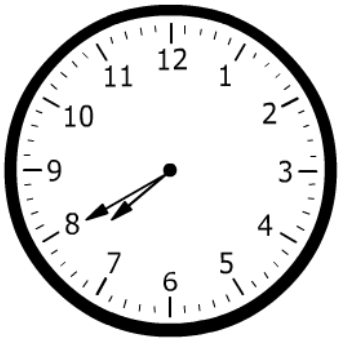

_____

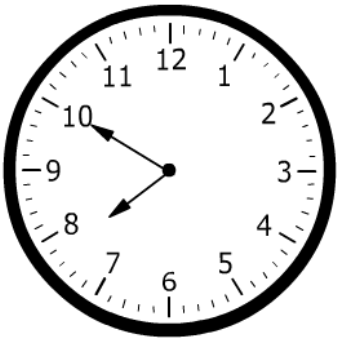

_____

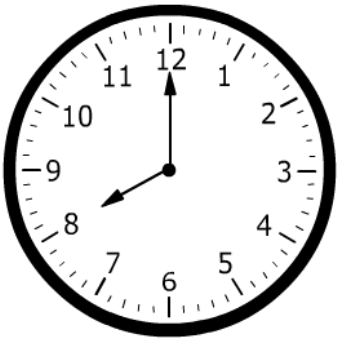

_____

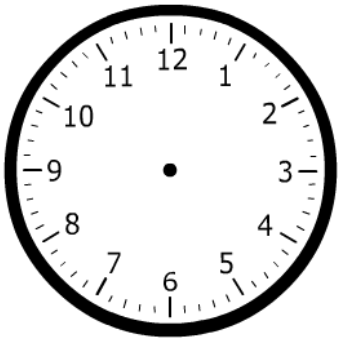

_____

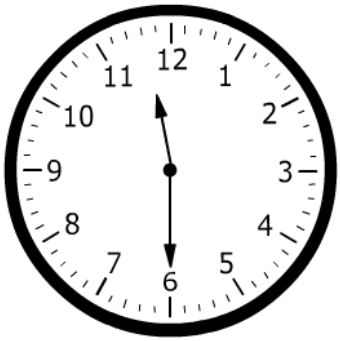

_____

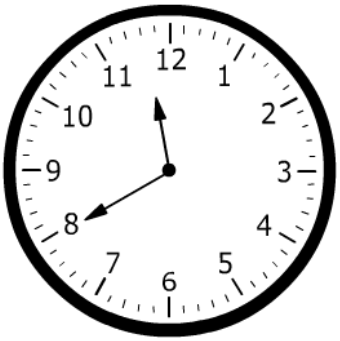

_____

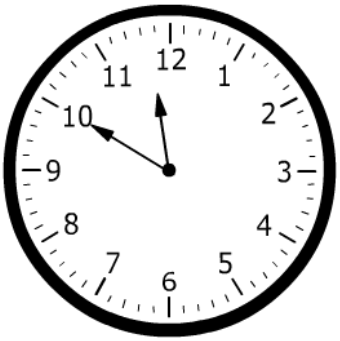

_____

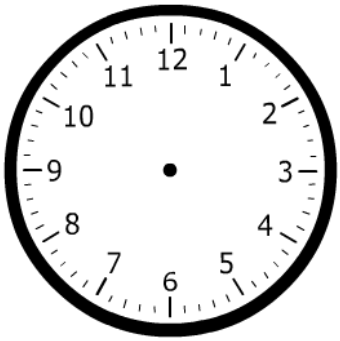

_____

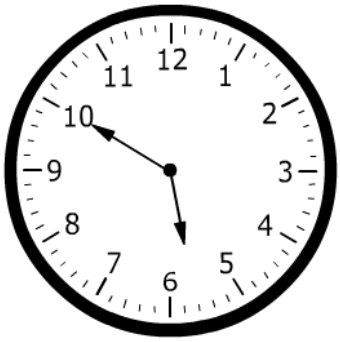

_____

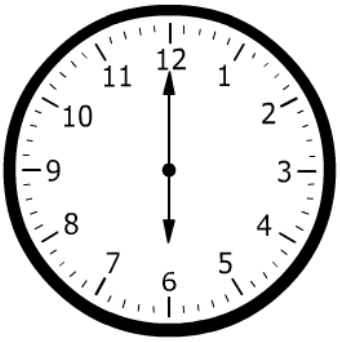

_____

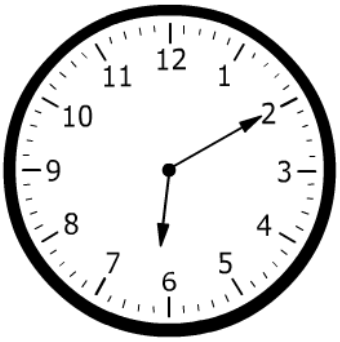

_____

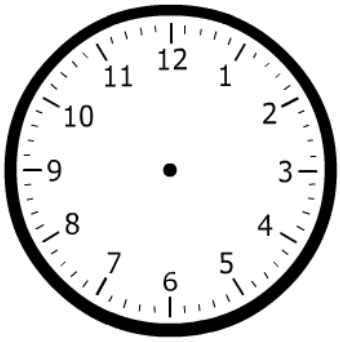

_____

Name:_____ Date:_____

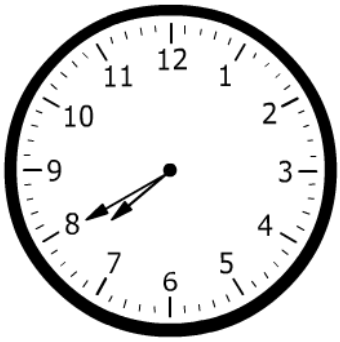

Write the time for each clock and draw the next clock in each pattern.

7:40

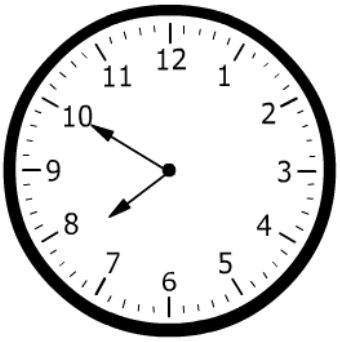

7:50

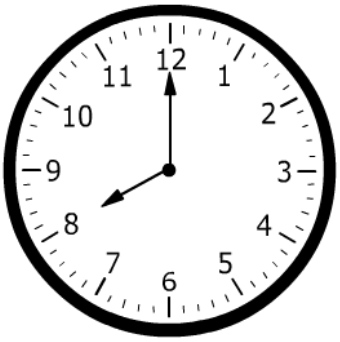

8:00

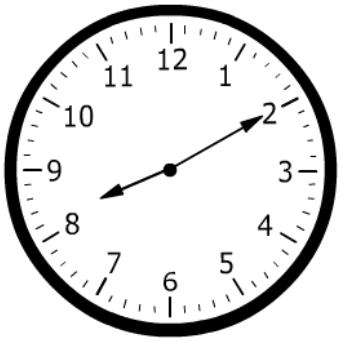

8:10

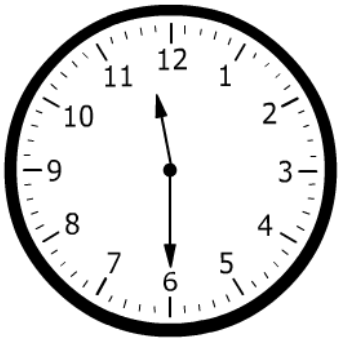

11:30

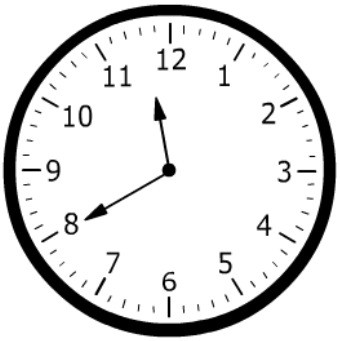

11:40

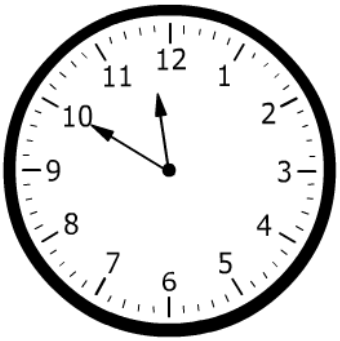

11:50

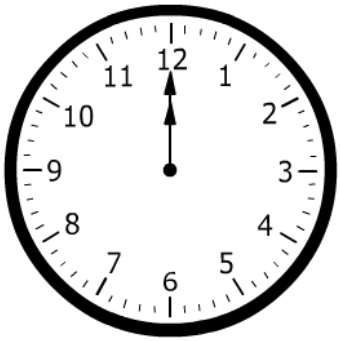

12:00

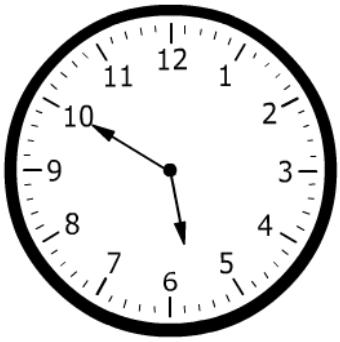

5:50

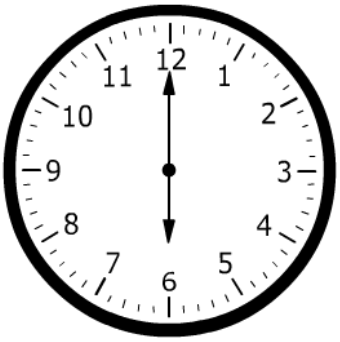

6:00

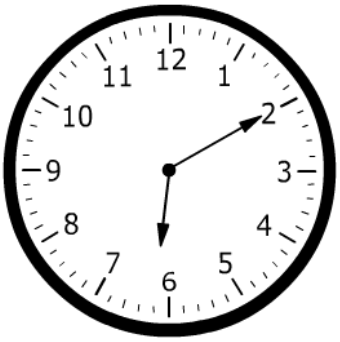

6:10

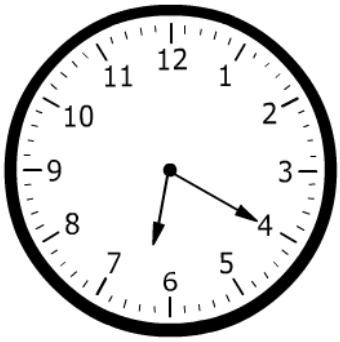

6:20