Name:_____ Date:_____

Write the time for each clock and draw the next clock in each pattern.

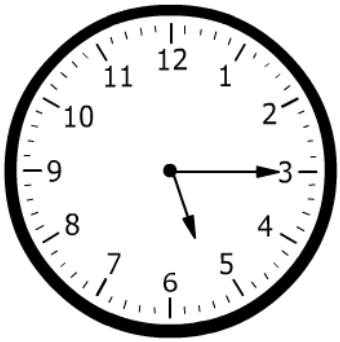

_____

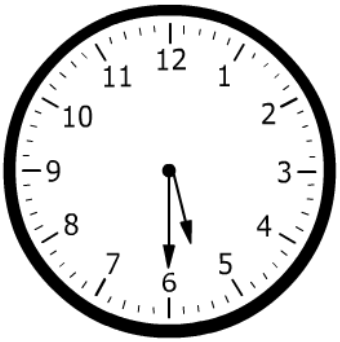

_____

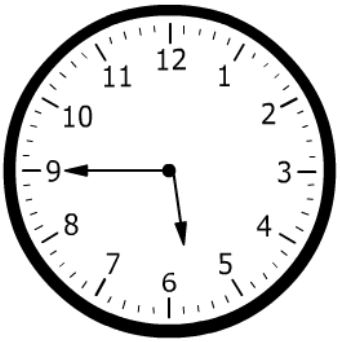

_____

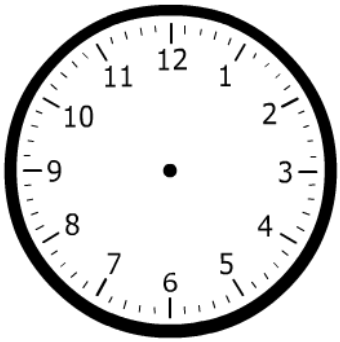

_____

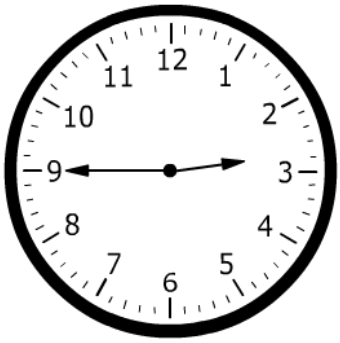

_____

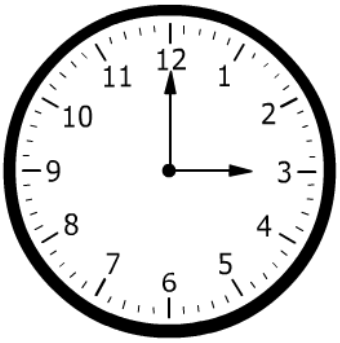

_____

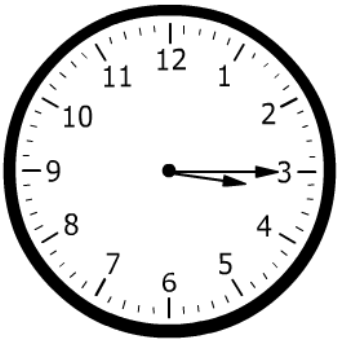

_____

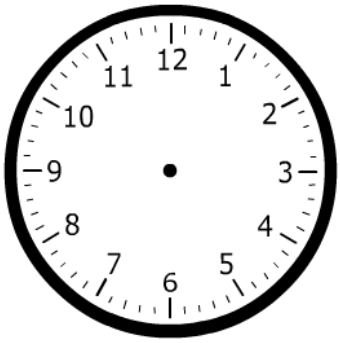

_____

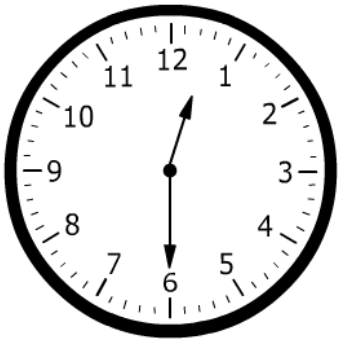

_____

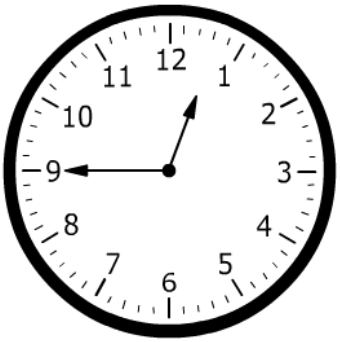

_____

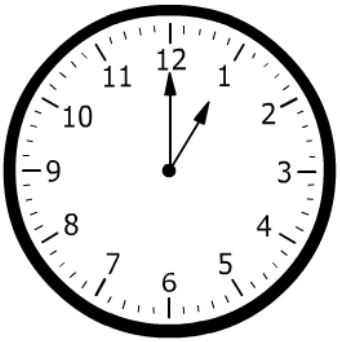

_____

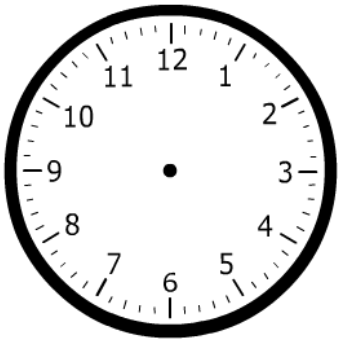

_____

Name:_____ Date:_____

Write the time for each clock and draw the next clock in each pattern.

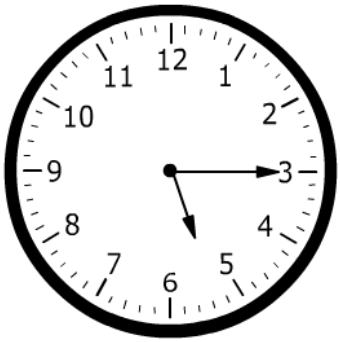

5:15

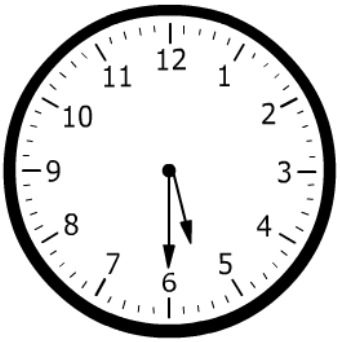

5:30

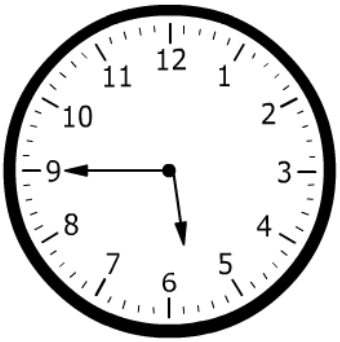

5:45

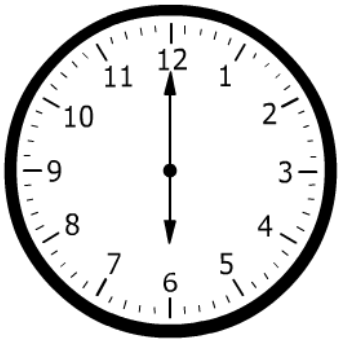

11:30

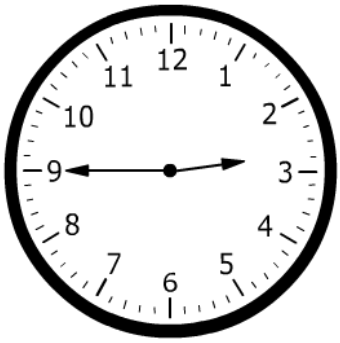

2:45

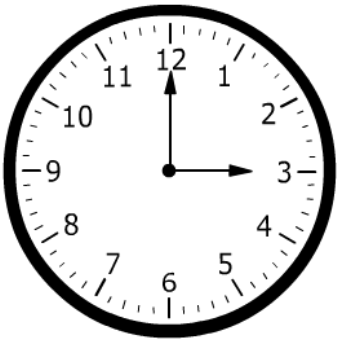

3:00

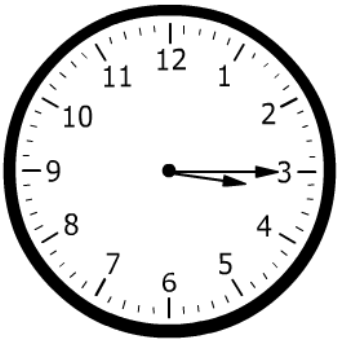

3:15

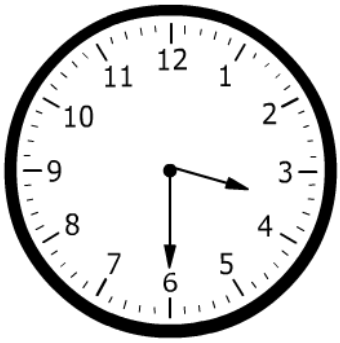

3:30

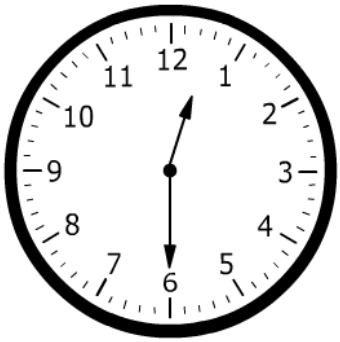

12:30

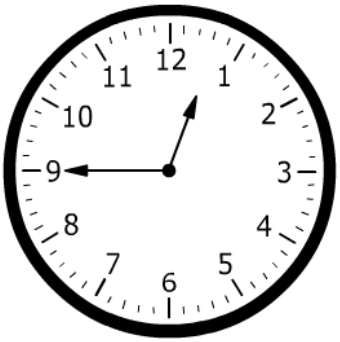

12:45

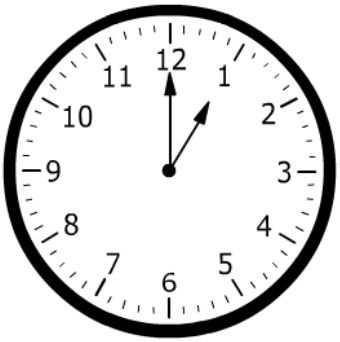

1:00

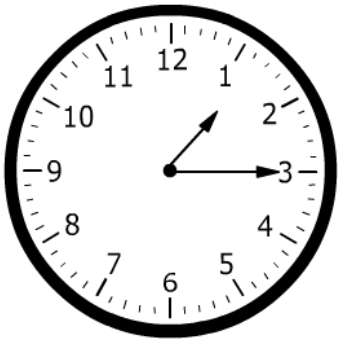

1:15