Bar Graph

Name:_____ Date:_____

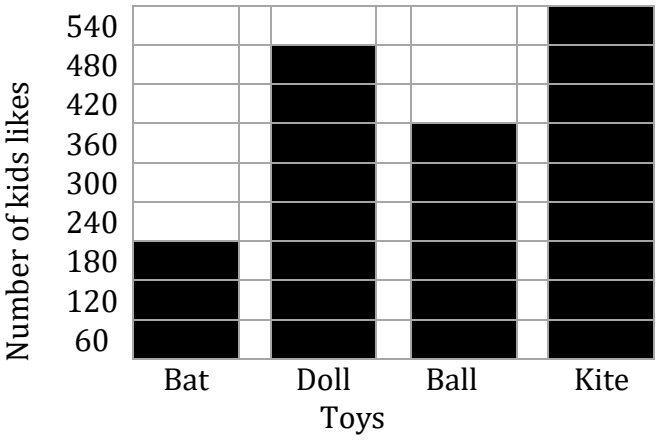

Use the bar graph to answer the questions.

1) Which toy did the kids like more, Bat or Doll?

Doll

2) Which toy is the favorite for 360 kids?

3) How many fewer kids were liked Kites than Bats?

4) How many Dolls and Balls were liked in all?

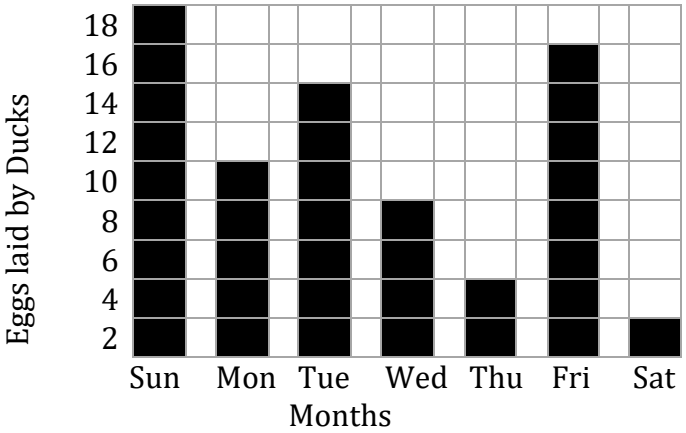

Henry has Ducks in his house. They lay eggs.

1) When the Ducks laid the least eggs?

2) The number of eggs laid on Friday is twice of the eggs laid on Wednesday. Is it correct?

3) Which day(s) did Ducks lay more than 10 eggs?

4) How many eggs did the Ducks lay on Friday than Monday?

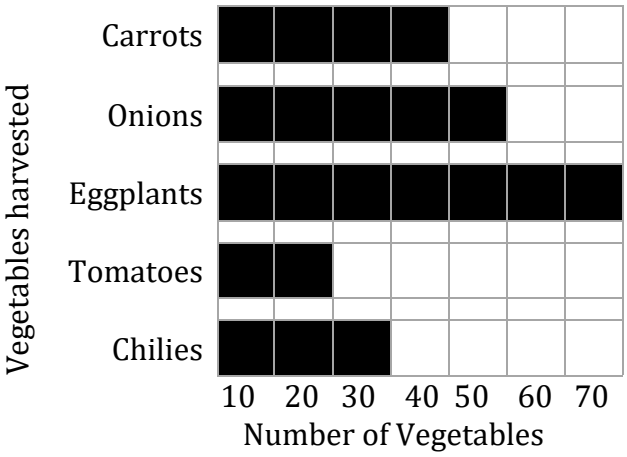

1) By counting up all the row totals find out how many vegetables were there altogether?

2) Which vegetable do the former harvested the most?

3) How many more Onions were harvested than Carrots?

4) What is the difference on number of vegetables harvested between Eggplants and Chilies?

Bar Graph

Name:_____ Date:_____

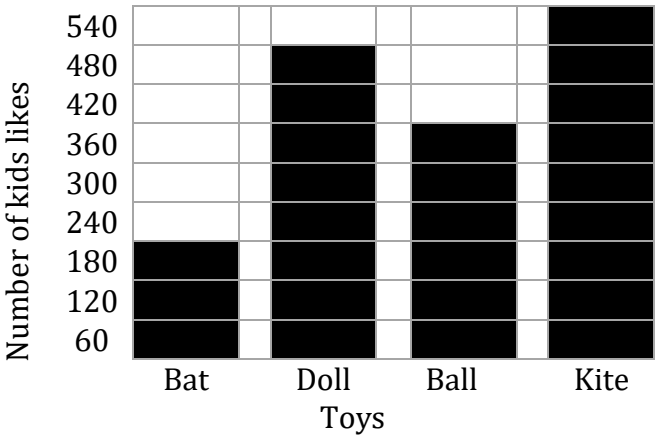

Use the bar graph to answer the questions.

1) Which toy did the kids like more, Bat or Doll?

Doll

2) Which toy is the favorite for 360 kids?

Ball

3) How many fewer kids were liked Kites than Bats?

360

4) How many Dolls and Balls were liked in all?

840

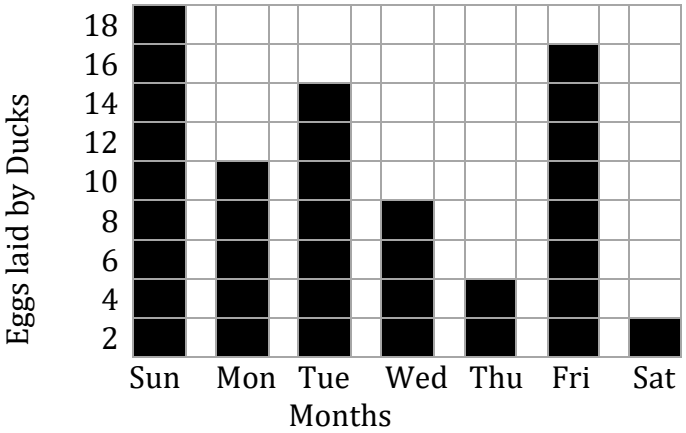

Henry has Ducks in his house. They lay eggs.

1) When the Ducks laid the least eggs?

Saturday

2) The number of eggs laid on Friday is twice of the eggs laid on Wednesday. Is it correct?

Yes, correct

3) Which day(s) did Ducks lay more than 10 eggs?

Sunday, Tuesday, Friday

4) How many eggs did the Ducks lay on Friday than Monday?

6

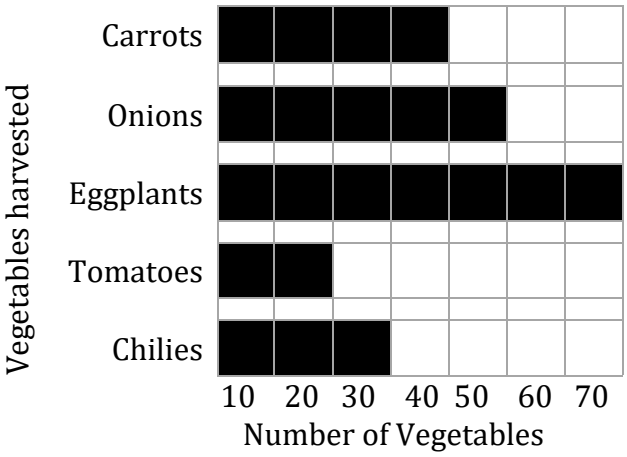

1) By counting up all the row totals find out how many vegetables were there altogether?

210

2) Which vegetable do the former harvested the most?

Eggplant

3) How many more Onions were harvested than Carrots?

10

4) What is the difference on number of vegetables harvested between Eggplants and Chilies?

40