Bar Graph

Name:_____ Date:_____

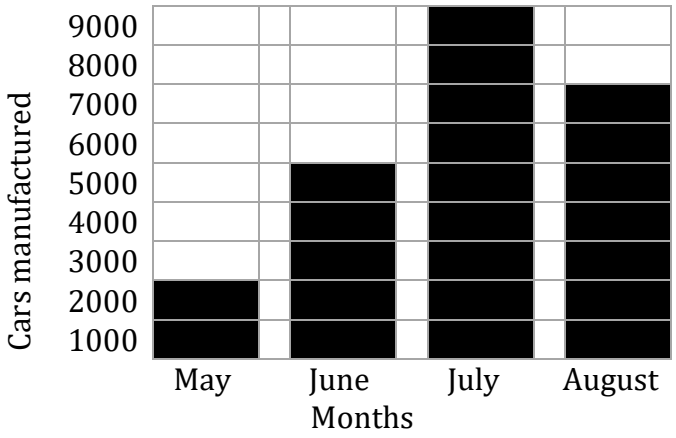

Use the bar graph to answer the questions.

1) Find the total number of Cars manufactured in May and July?

_____

2) Suppose 2000 more Cars manufactured in June, How many Cars would manufactured in that month?

_____

3) In May, Cars manufactured 1000 fewer than in August. How many Cars did they manufacture in May?

_____

4) How many more Cars were manufactured in August than in June?

_____

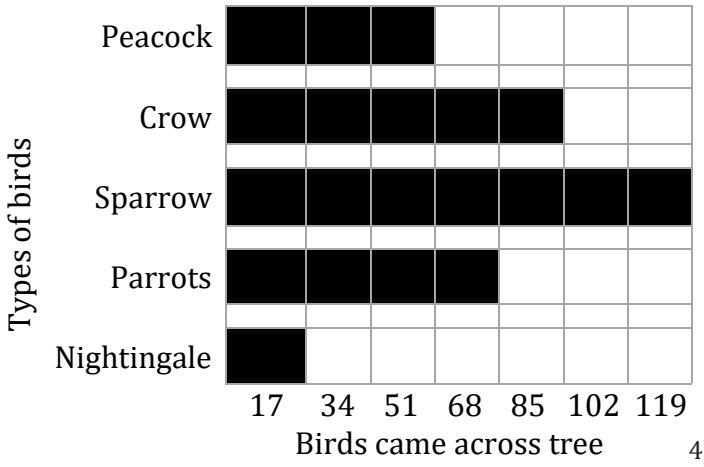

Anna saw the birds those came across the tree.

1) How many more Crows than Nightingales did Anna see?

_____

2) How many Sparrows did the Anna see?

_____

3) Were there fewer Parrots on the tree than the Peacocks?

_____

4) How many less Parrots than Crows did come across the tree?

_____

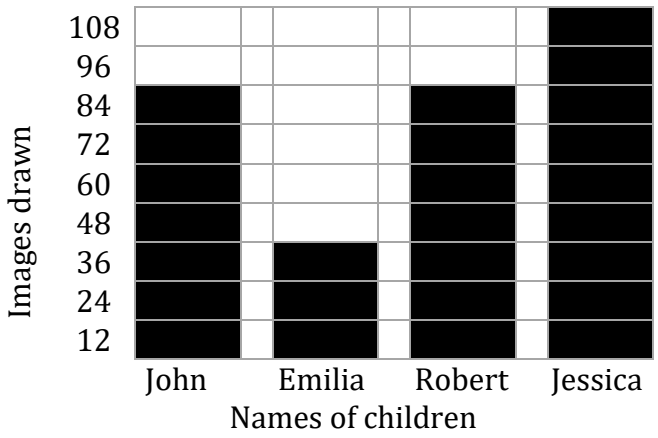

1) Are there any two children that are drawn the same number of images? Who are they?

_____

2) Who had drawn the more images?

_____

3) Write the names that have drawn less than 96 images.

_____

4) How many more images will Emilia need to draw to be equal with number of images drawn by Jessica?

_____

Bar Graph

Name:_____ Date:_____

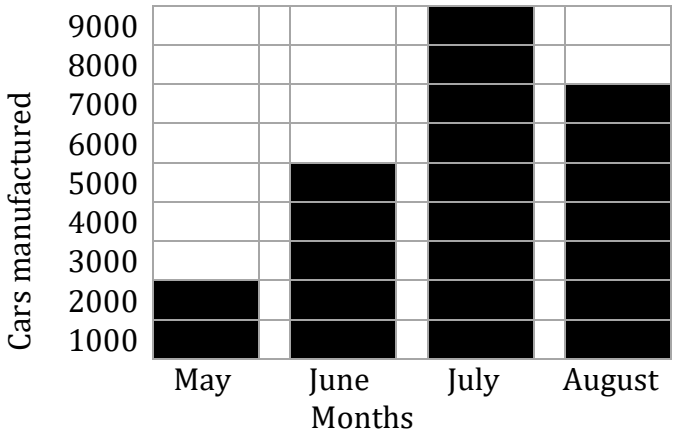

Use the bar graph to answer the questions.

1) Find the total number of Cars manufactured in May and July?

11000

2) Suppose 2000 more Cars manufactured in June, How many Cars would manufactured in that month?

7000

3) In May, Cars manufactured 1000 fewer than in August. How many Cars did they manufacture in May?

6000

4) How many more Cars were manufactured in August than in June?

2000

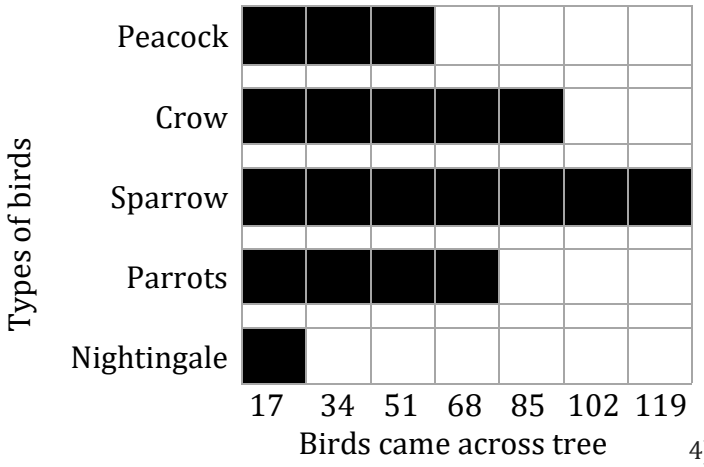

Anna saw the birds those came across the tree.

1) How many more Crows than Nightingales did Anna see?

68

2) How many Sparrows did the Anna see?

119

3) Were there fewer Parrots on the tree than the Peacocks?

No

4) How many less Parrots than Crows did come across the tree?

17

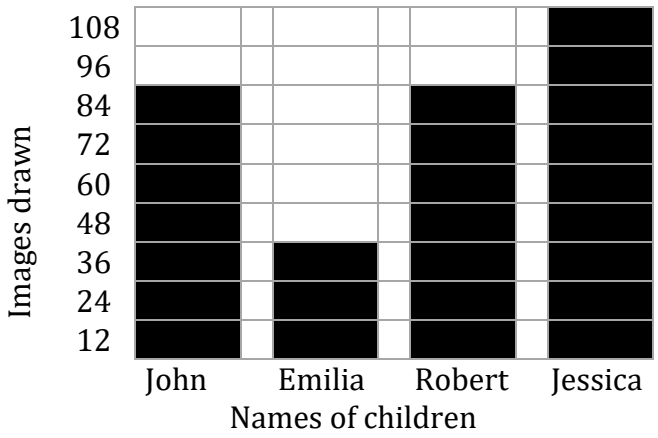

1) Are there any two children that are drawn the same number of images? Who are they?

Yes, John and Robert

2) Who had drawn the more images?

Jessica

3) Write the names that have drawn less than 96 images.

John, Robert and Emilia

4) How many more images will Emilia need to draw to be equal with number of images drawn by Jessica?

72