Bar Graph

Name:_____ Date:_____

Count the pictures to color the graph and answer the questions.

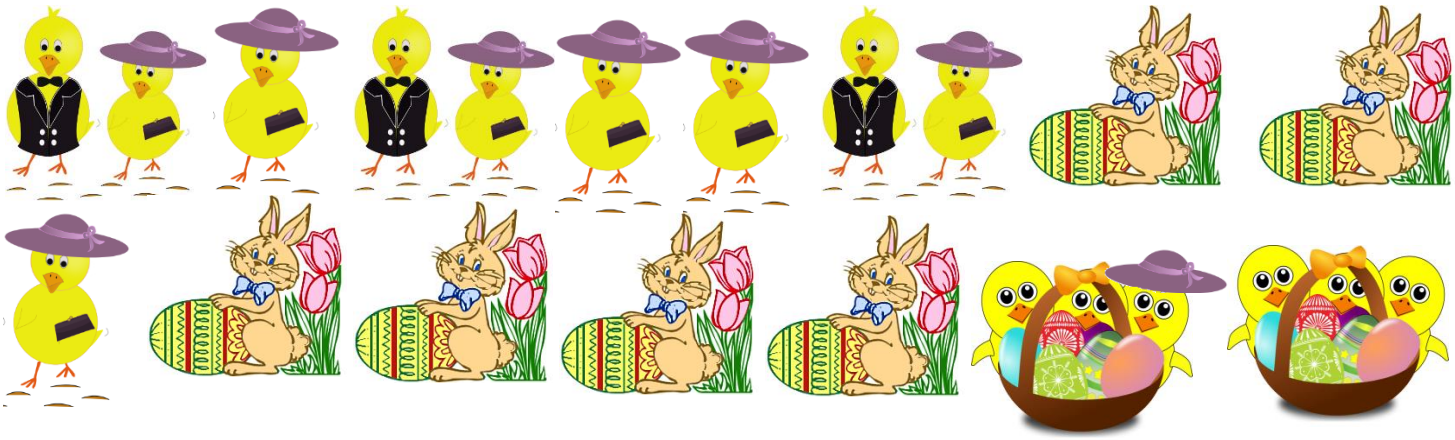

Color the graph using the pictures above.

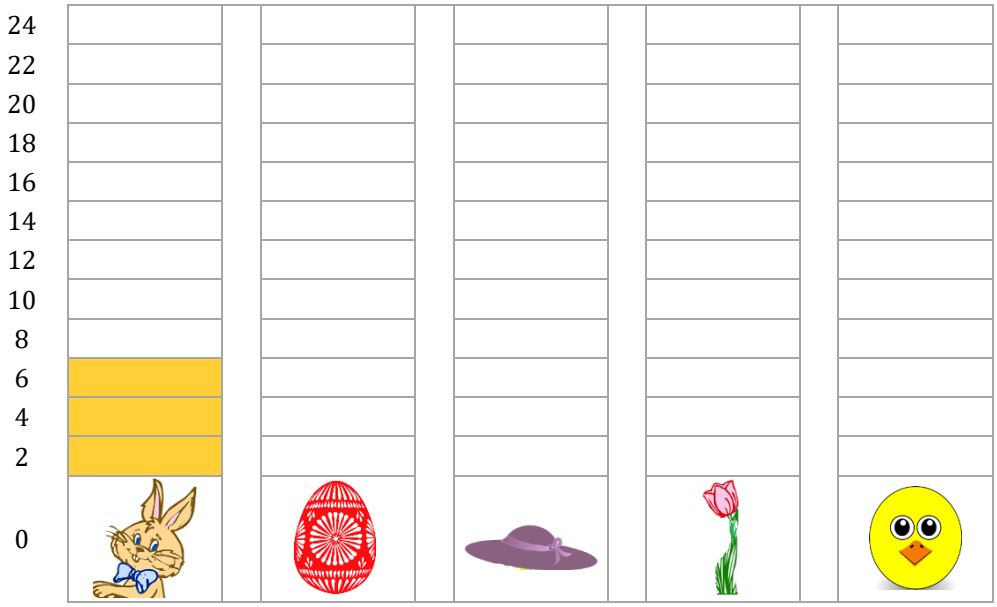

1)

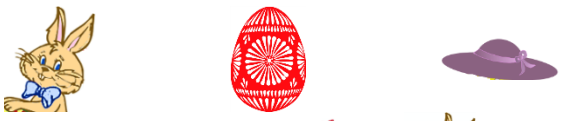

Which has the fewest?

2) Did more students like 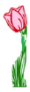 or 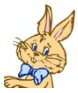 ?

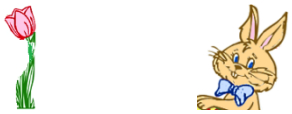

3) 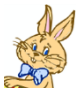 is thrice as liked as 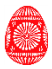 . Is it true or false?

4) 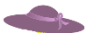 counts to 4. Is it true or false?

Bar Graph

Name:_____ Date:_____

Count the pictures to color the graph and answer the questions.

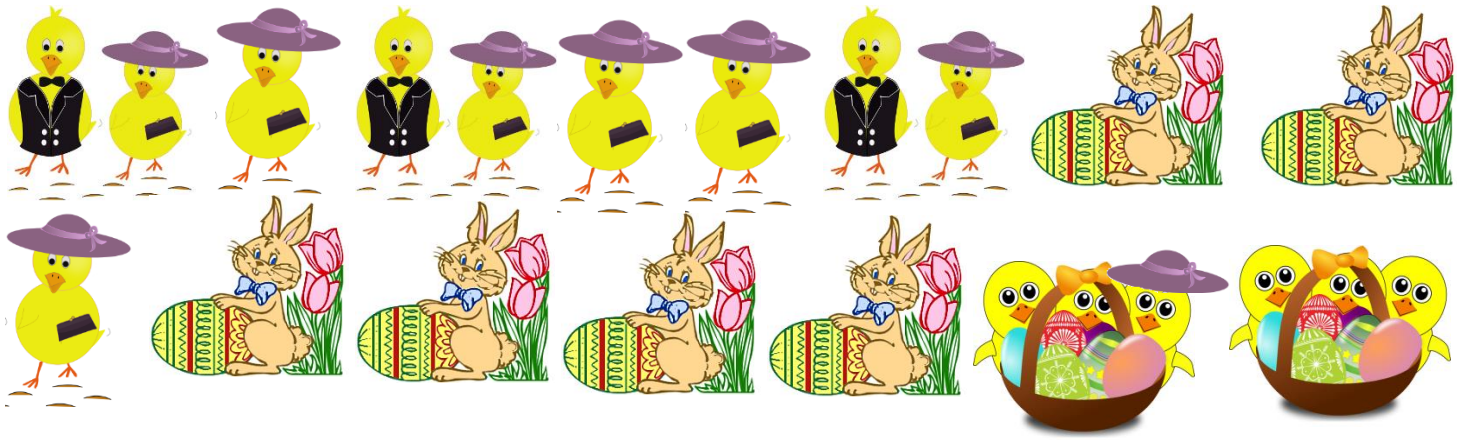

Color the graph using the pictures above.

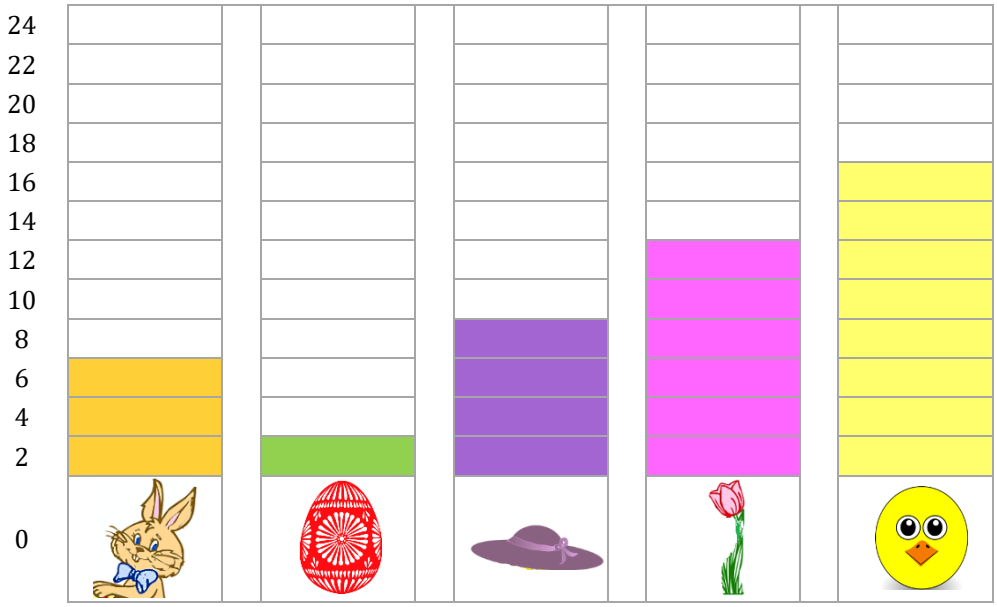

1)

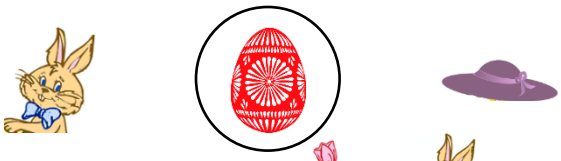

Which has the fewest?

2) Did more students like 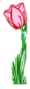 or 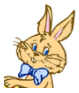 ?

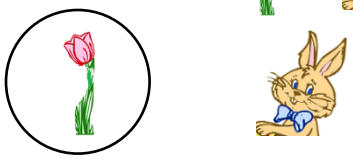

3) 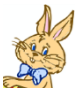 is thrice as liked as 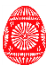 . Is it true or false? True

4) 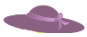 counts to 4. Is it true or false? False