Bar Graph

Name:_____ Date:_____

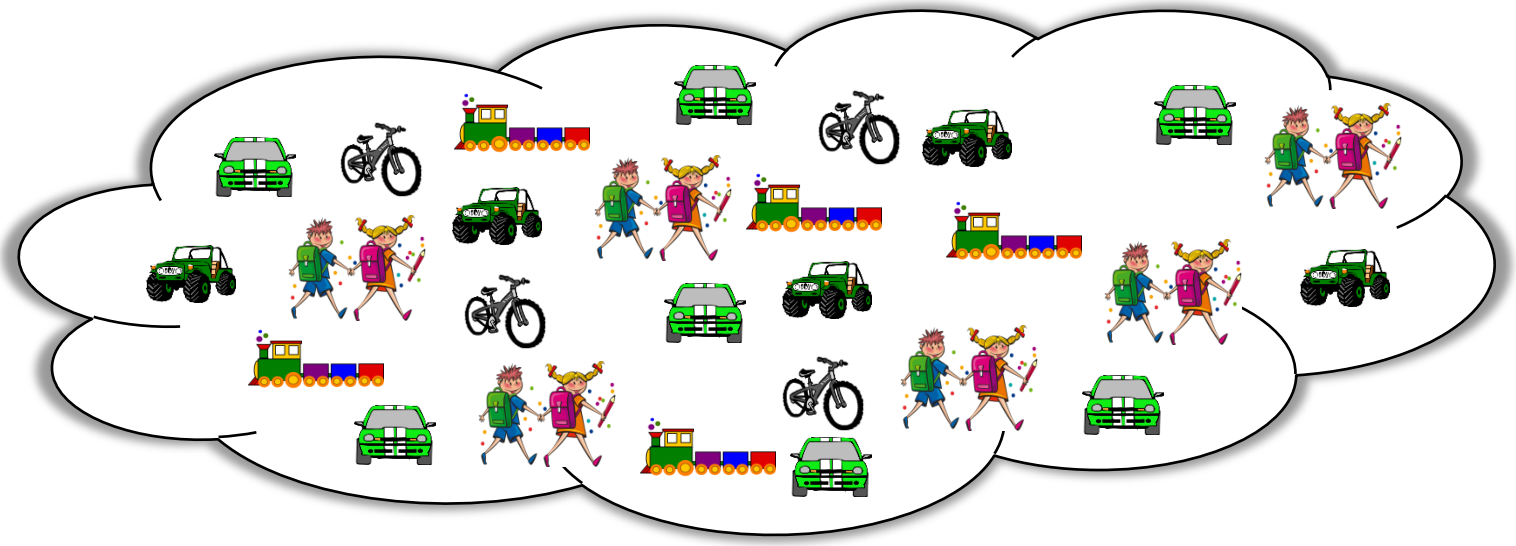

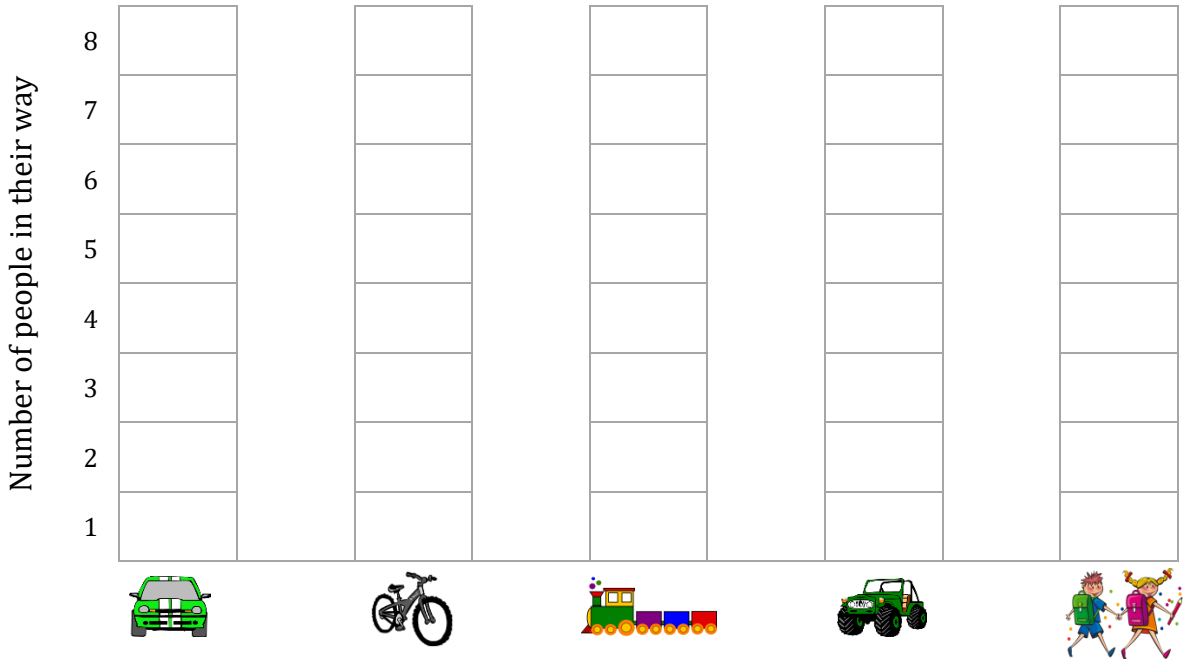

A group of people in Texas recorded their mode of transport. Draw a bar graph to represent the data and answer the questions.

1) How many people ride in a Car?

- ○ 2
- ○ 7
- ○ 8
- ○ 4

2) Which one is the least popular?

- ○ Car
- ○ Bicycle
- ○ Train
- ○ Jeep

3) How many more people choose Walking than Cycling?

- ○ 3
- ○ 4
- ○ 2
- ○ 1

Bar Graph

Name:_____ Date:_____

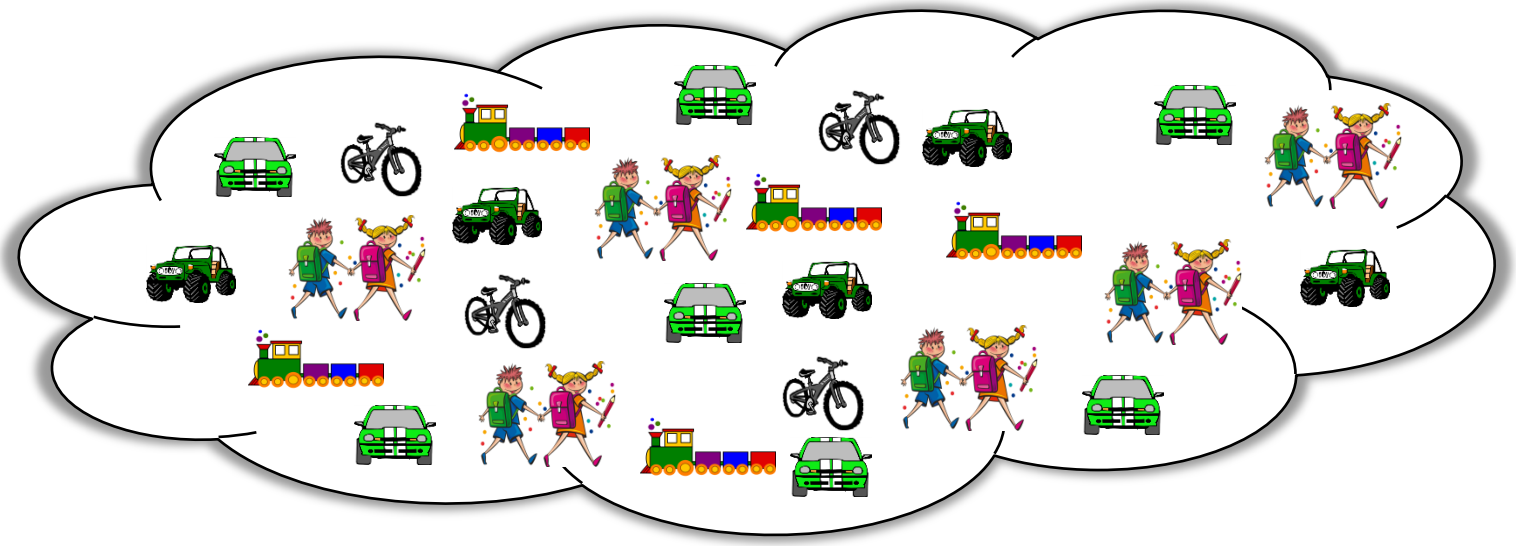

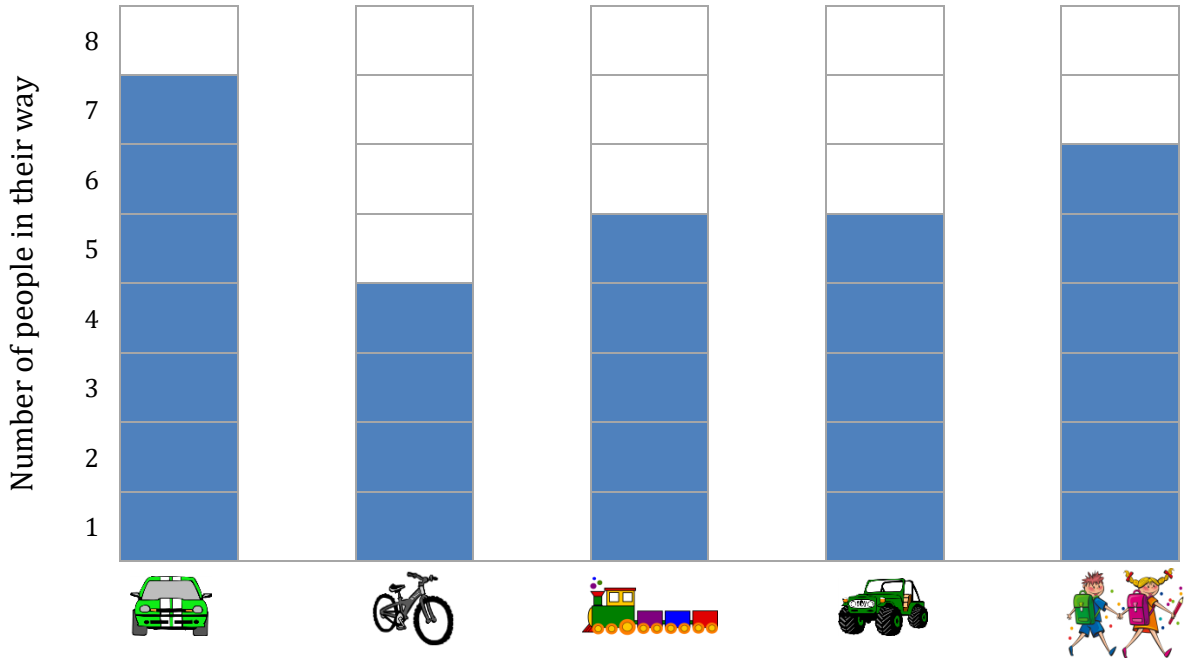

A group of people in Texas recorded their mode of transport. Draw a bar graph to represent the data and answer the questions.

1) How many people ride in a Car?

- ○ 2
- ● 7
- ○ 8
- ○ 4

2) Which one is the least popular?

- ○ Car
- ● Bicycle
- ○ Train
- ○ Jeep

3) How many more people choose Walking than Cycling?

- ○ 3
- ○ 4
- ● 2
- ○ 1