Bar Graph

Name:_____ Date:_____

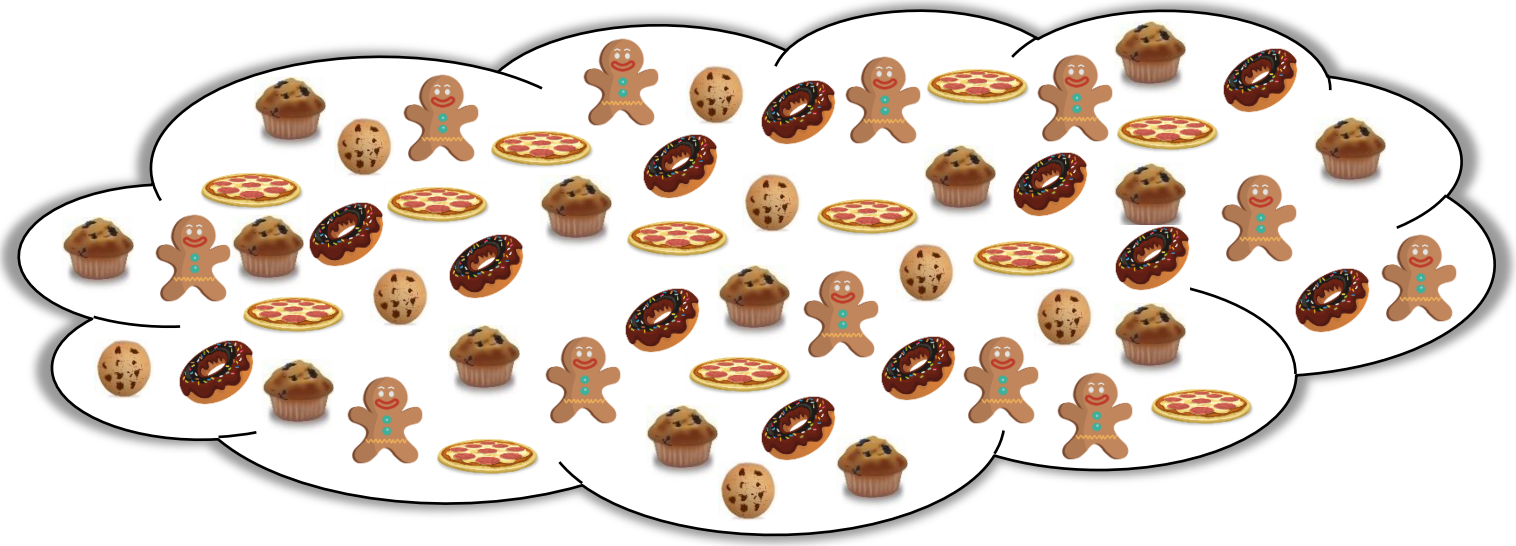

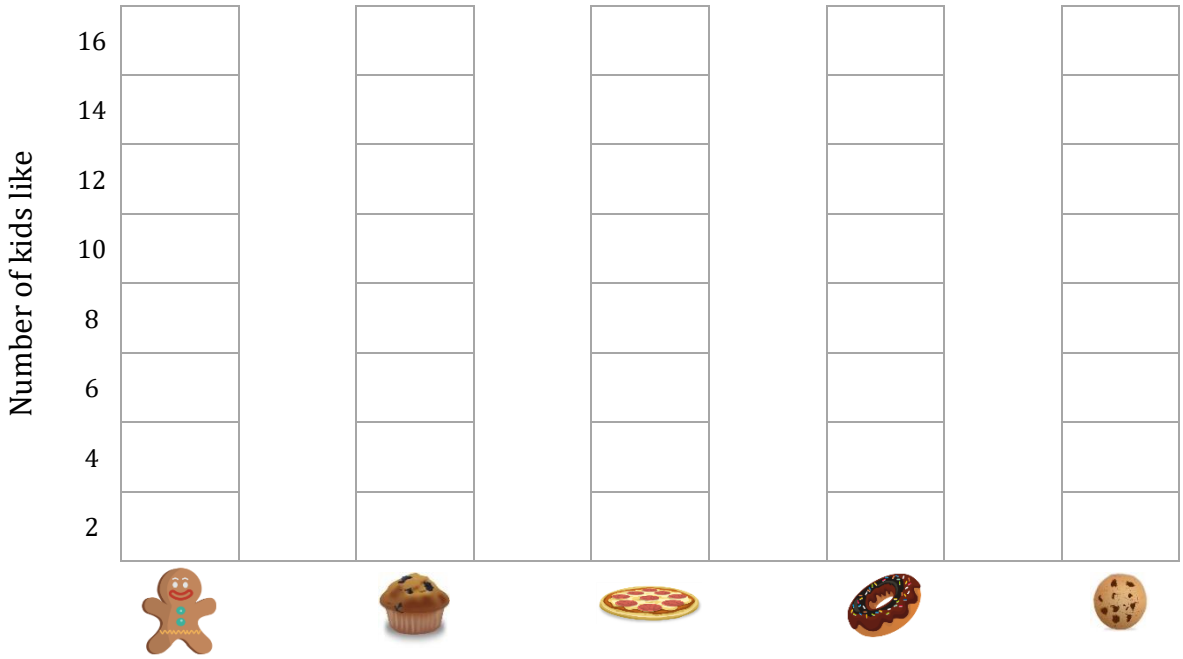

In Ourkids Montessori teacher asked kids to vote their favorite junk food. Draw a bar graph to represent the data and answer the questions.

1) The scale on this graph count by

- ○ 1s
- ○ 3s
- ○ 4s
- ○ 2s

2) How many kids like Ginger bread?

- ○ 6
- ○ 12
- ○ 14
- ○ 8

3) Which three has same number of votes?

- ○ Donut, pizza, Ginger bread
- ○ Ginger bread, Pizza, Cupcake
- ○ Cupcake, Chocolate cookie, Pizza
- ○ None

Bar Graph

Name:_____ Date:_____

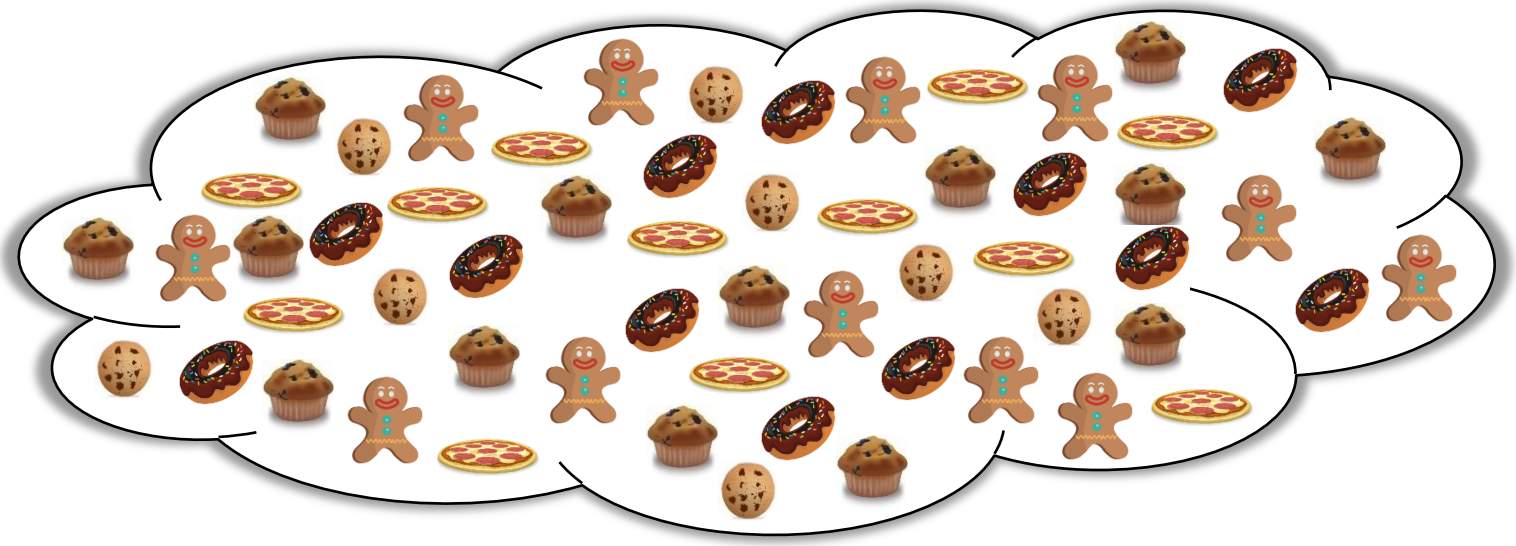

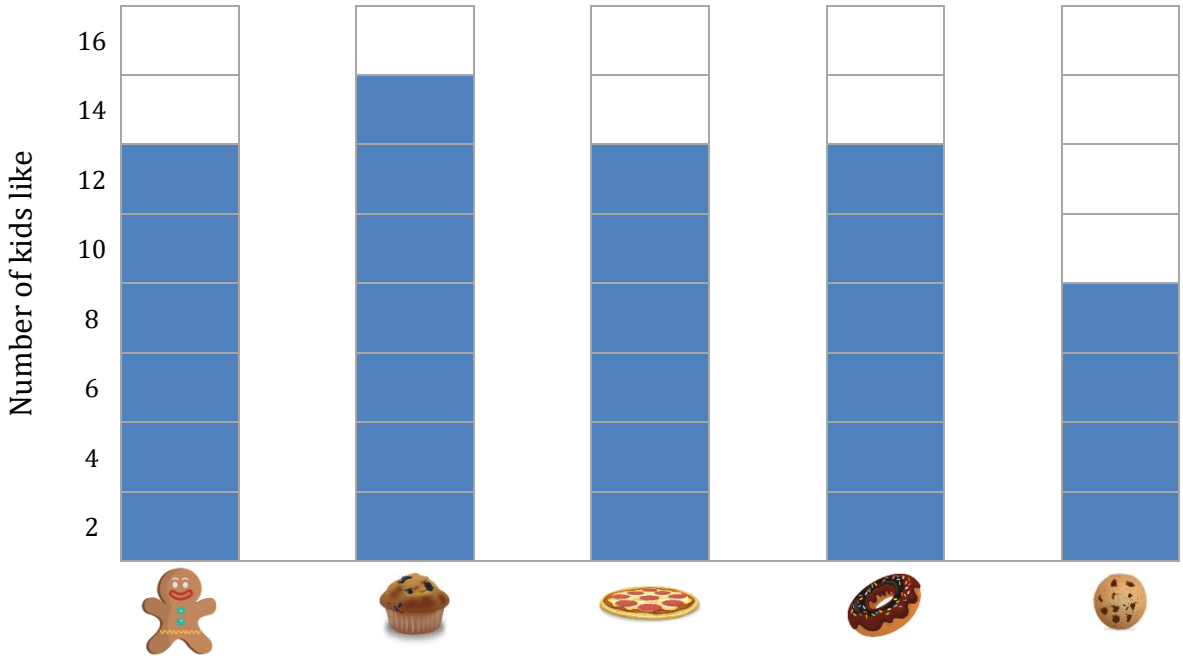

In Ourkids Montessori teacher asked kids to vote their favorite junk food. Draw a bar graph to represent the data and answer the questions.

1) The scale on this graph count by

- ○ 1s
- ○ 3s
- ○ 4s
- ● 2s

2) How many kids like Ginger bread?

- ○ 6
- ● 12
- ○ 14
- ○ 8

3) Which three has same number of votes?

- ● Donut, pizza, Ginger bread
- ○ Ginger bread, Pizza, Cupcake
- ○ Cupcake, Chocolate cookie, Pizza
- ○ None