Bar Graph

Name:_____ Date:_____

Mr. Bunny counts his birds to create a bar graph. Answer the questions using bar graph.

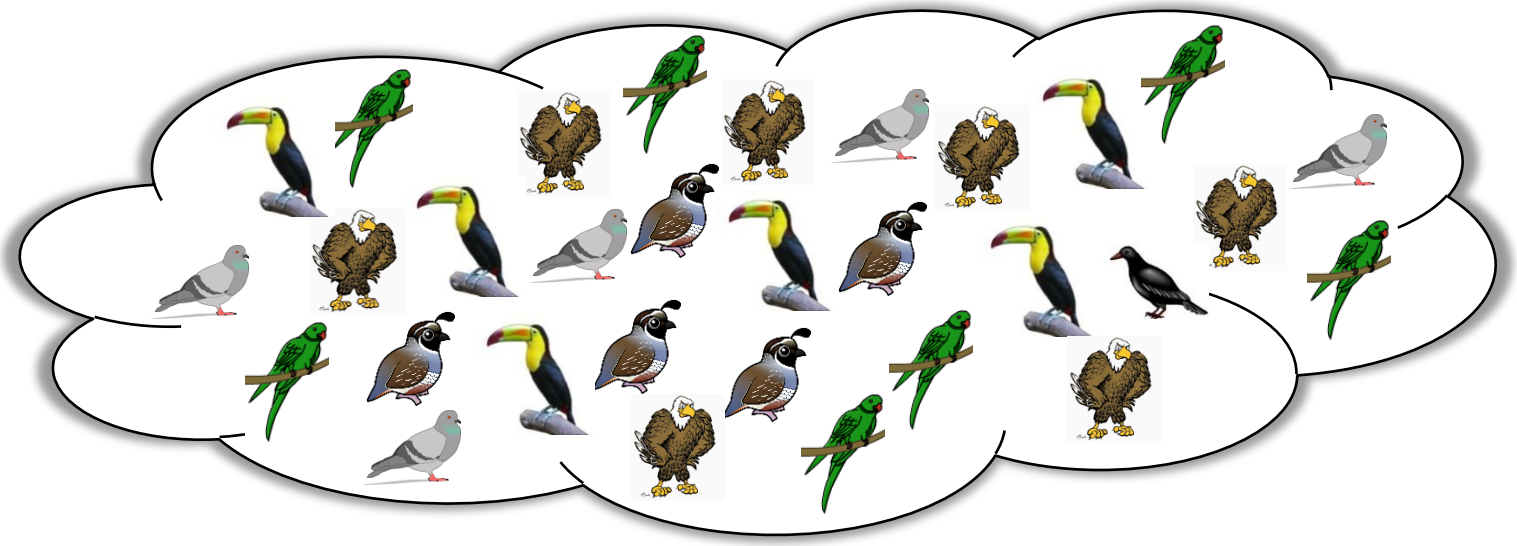

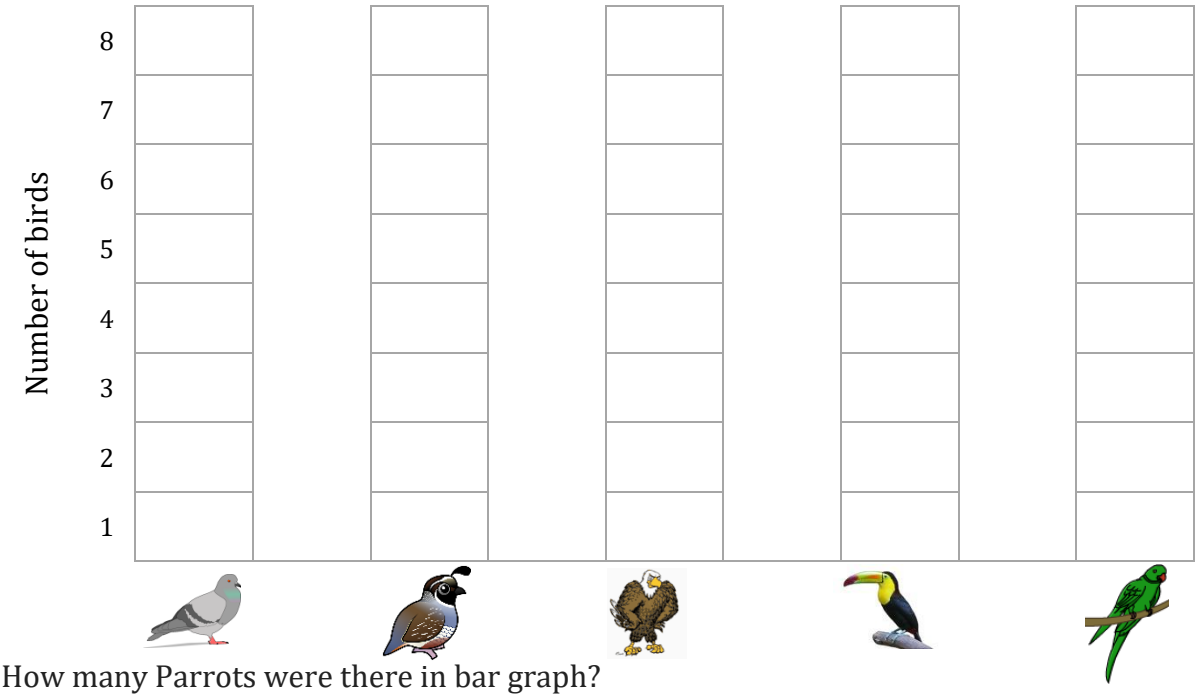

1) How many Parrots were there in bar graph?

- ○ 4
- ○ 6
- ○ 3
- ○ 7

2) How many birds are represented in the bar graph?

- ○ 31
- ○ 21
- ○ 37
- ○ 29

3) Which bird counts to 5?

- ○ Eagle
- ○ Quail
- ○ Parrot
- ○ Pigeon

Bar Graph

Name:_____ Date:_____

Mr. Bunny counts his birds to create a bar graph. Answer the questions using bar graph.

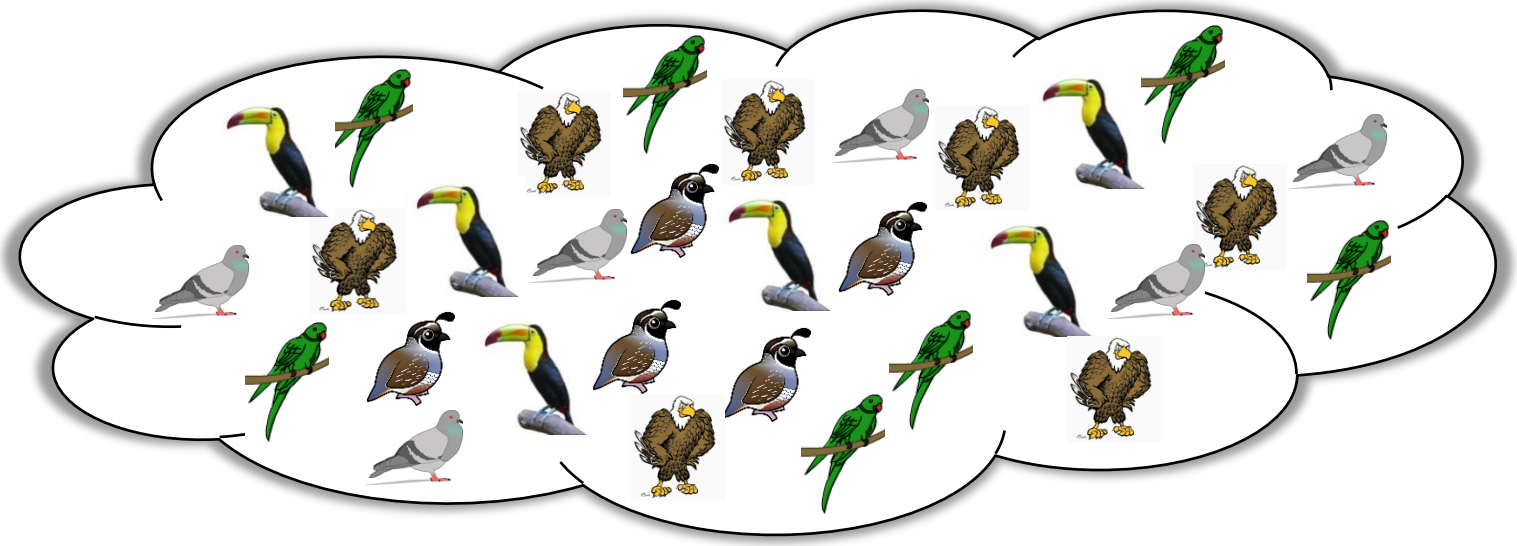

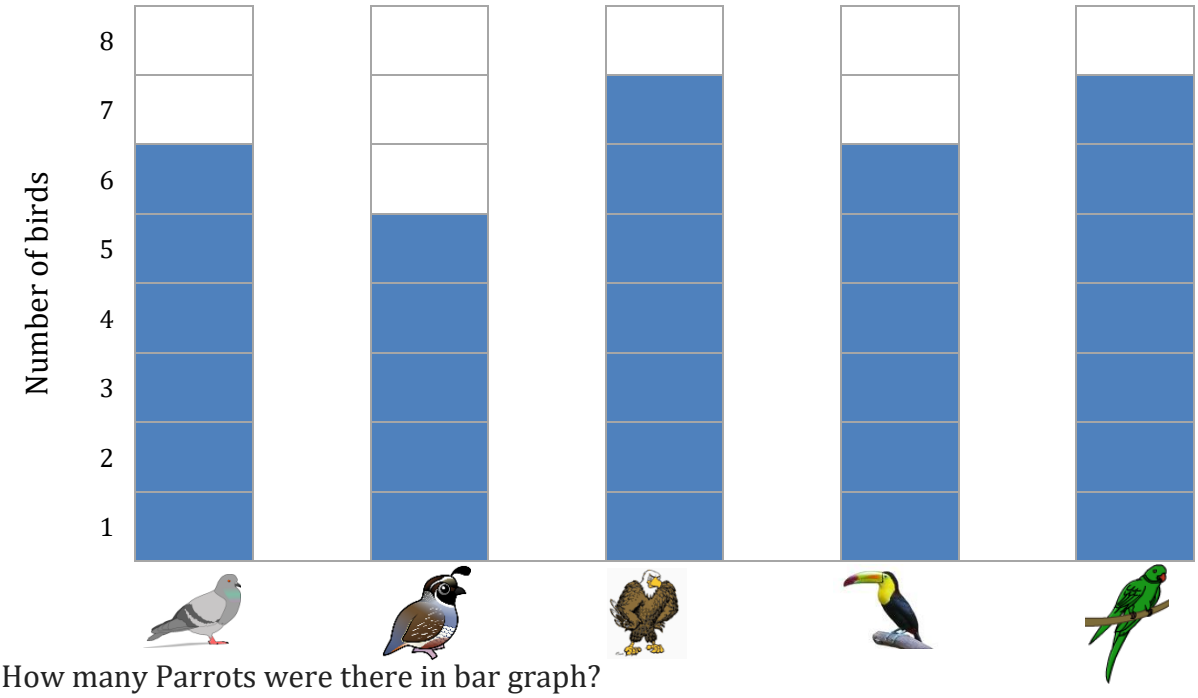

1) How many Parrots were there in bar graph?

- ○ 4
- ○ 6
- ○ 3
- ● 7

2) How many birds are represented in the bar graph?

- ● 31
- ○ 21
- ○ 37
- ○ 29

3) Which bird counts to 5?

- ○ Eagle
- ● Quail
- ○ Parrot
- ○ Pigeon