Bar Graph

Name:_____ Date:_____

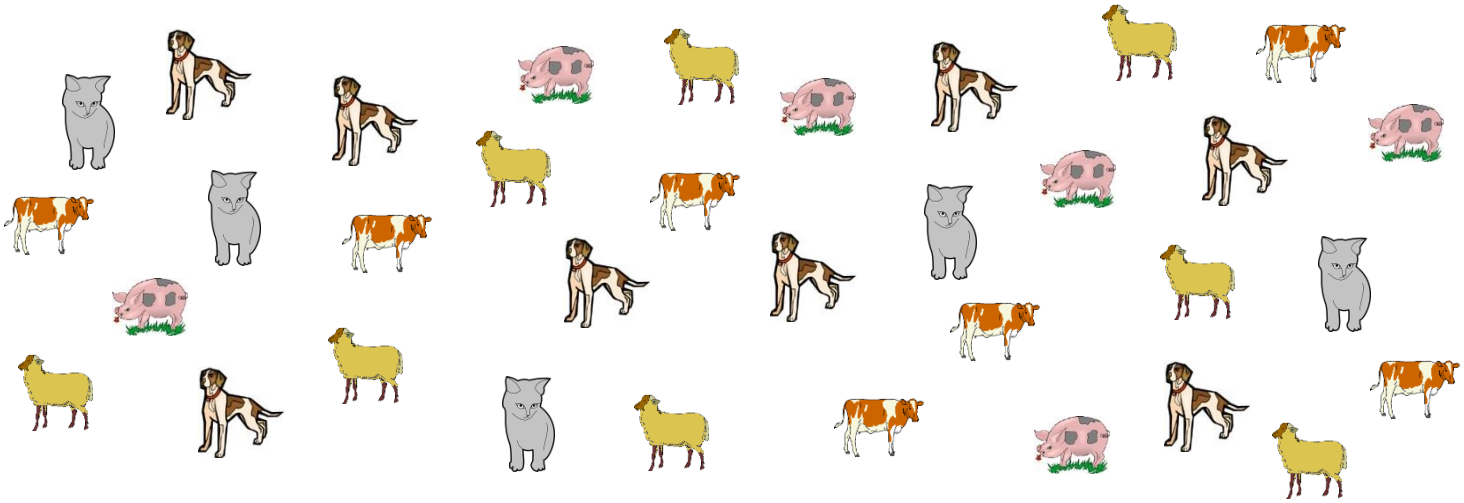

Kids went to the old MacDonald's farm and counted how many of each type of farm animals they saw in the farm. Make the tally marks and write the number to answer the questions.

Types of animals	Tally marks	Numbers
cow		
dog		
pig		
cat		
sheep		

8					
7					
6					
5					
4					
3					
2					
1					

1) How many total number of farm animals are there?

_____

2) How many dogs, pigs and sheep's are there altogether?

_____

3) How many more cows are there than cats?

_____

4) Which animal is less in number?

_____

5) Which of the two animals are equal in number?

_____

Bar Graph

Name:_____ Date:_____

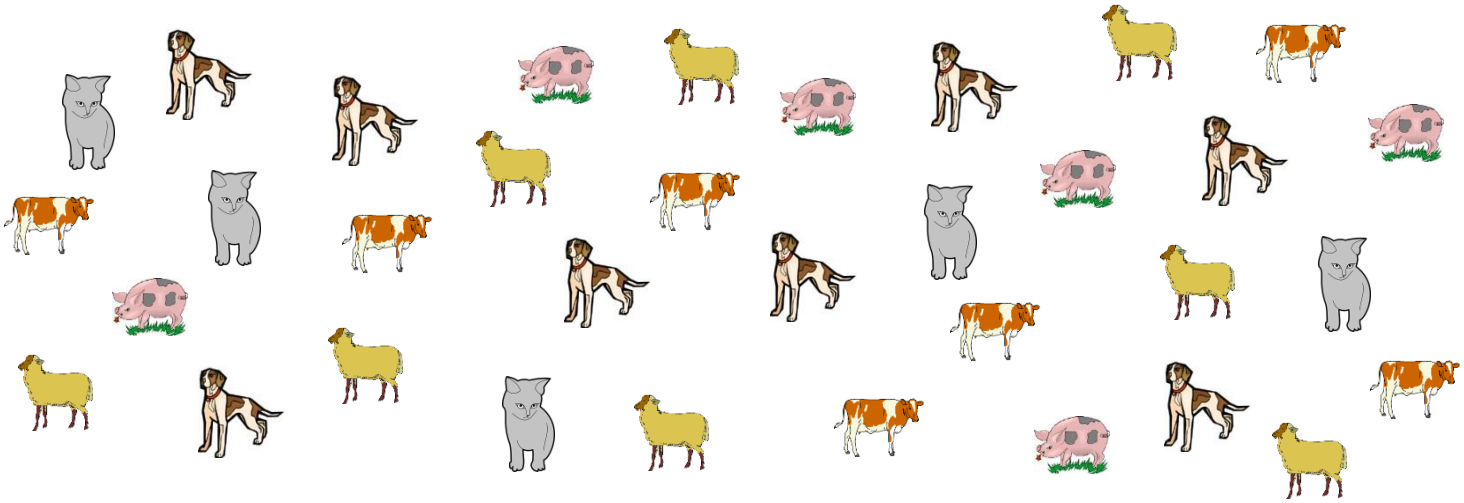

Kids went to the old MacDonald's farm and counted how many of each type of farm animals they saw in the farm. Make the tally marks and write the number to answer the questions.

Types of animals	Tally marks	Numbers
cow	𝍸 ||	7
dog	𝍸 |||	8
pig	𝍸 |	6
cat	𝍸	5
sheep	𝍸 |||	8

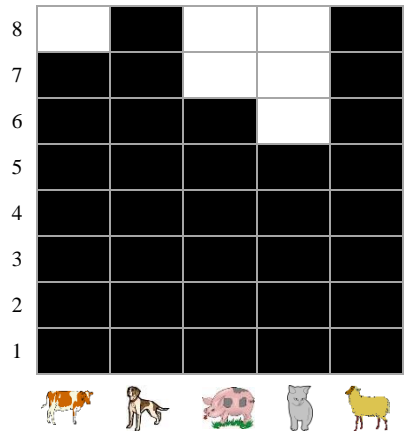

1) How many total number of farm animals are there?

34

2) How many dogs, pigs and sheep's are there altogether?

22

3) How many more cows are there than cats?

2

4) Which animal is less in number?

Cat

5) Which of the two animals are equal in number?

Dog and Sheep