Bar Graph

Name:_____ Date:_____

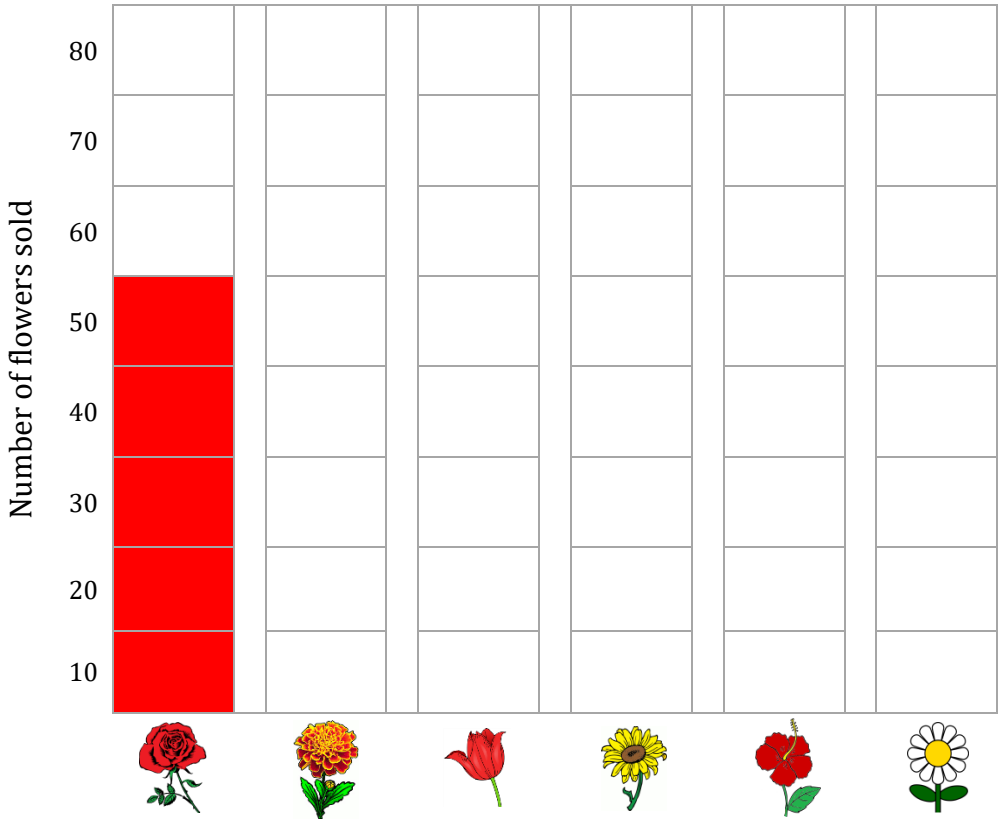

Use the information below to color in the graph showing floral sales. Answer the questions using bar graph.

50 Roses	**10 Marigolds**	**20 Tulips**
40 Sun flowers	**30 Hibiscuses**	**60 Daisies**

1) What is the difference on sales of flowers between daisies and roses?

10

2) How many flowers were sold?

3) There are fewer hibiscuses than roses. Is it True or False?

4) Which flower did they sell more?

- ● Daisy
- ○ Sunflower
- ○ Marigold
- ○ Rose

Bar Graph

Name:_____ Date:_____

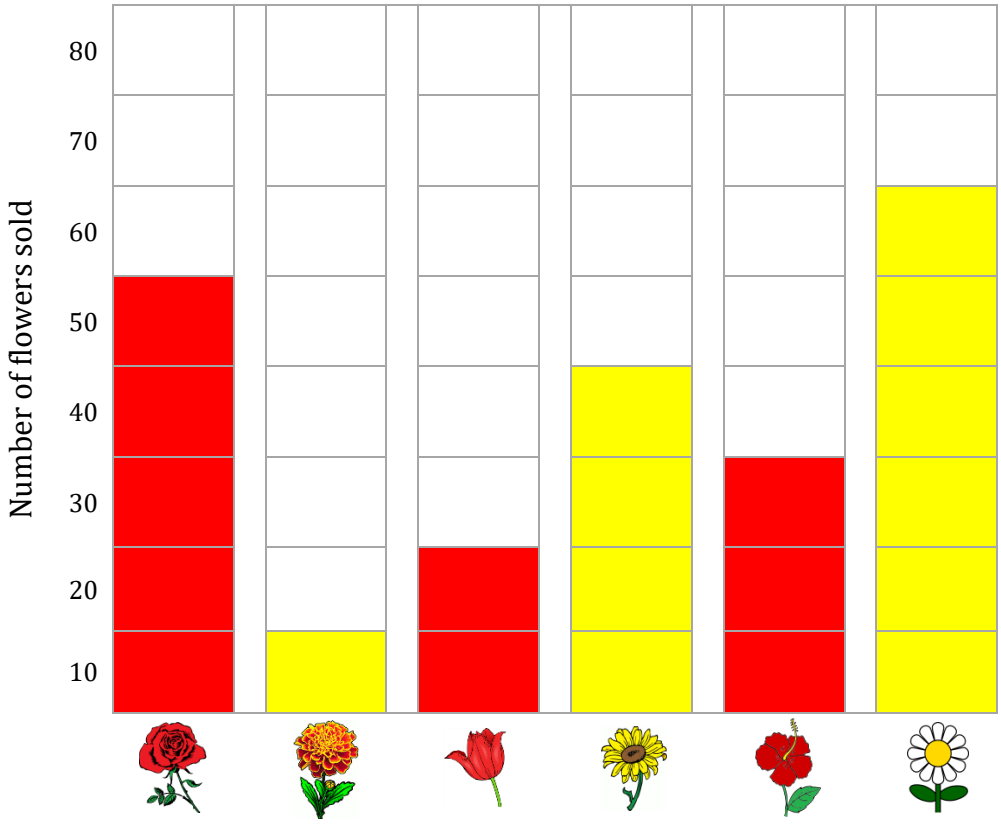

Use the information below to color in the graph showing floral sales. Answer the questions using bar graph.

50 Roses	**10 Marigolds**	**20 Tulips**
40 Sun flowers	**30 Hibiscuses**	**60 Daisies**

1) What is the difference on sales of flowers between daisies and roses?

10

2) How many flowers were sold?

210

3) There are fewer hibiscuses than roses. Is it True or False?

True

4) Which flower did they sell more?

- ● Daisy
- ○ Sunflower
- ○ Marigold
- ○ Rose