# Bar Graph

Name:_____ Date:_____

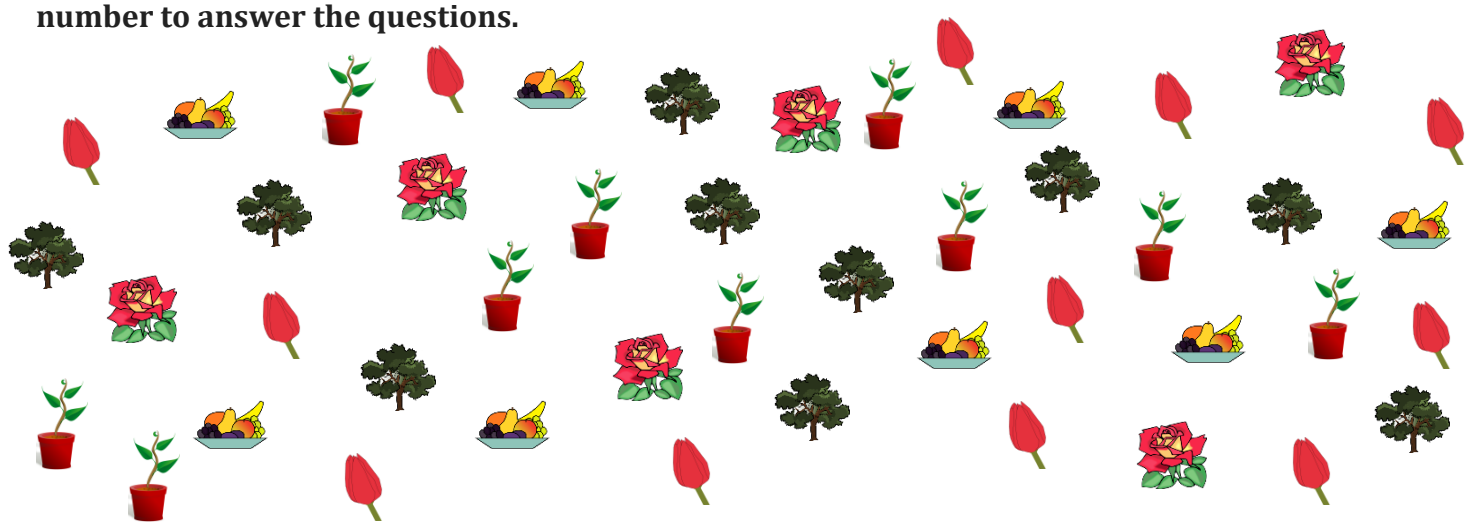

**In a community people grow few plants and trees and recorded the information of trees, plants, buds, flowers and fruits that grow in the community. Make the tally marks and write the number to answer the questions.**

| | Tally marks | Numbers |
|---|---|---|
| tree | | |
| flower | | |
| fruits | | |
| buds | | |
| plant | | |

| | | | | | |
|---|---|---|---|---|---|
| 16 | | | | | |
| 14 | | | | | |
| 12 | | | | | |
| 10 | | | | | |
| 8 | | | | | |
| 6 | | | | | |
| 4 | | | | | |
| 2 | | | | | |

1) How many plants and trees are there in the community?

_____

2) How many more fruits are there than flowers?

_____

3) Which two are equal in number?

_____

4) What is the difference in the number of buds and flowers?

_____

5) Which counts more than 10?

_____

# Bar Graph

Name:_____ Date:_____

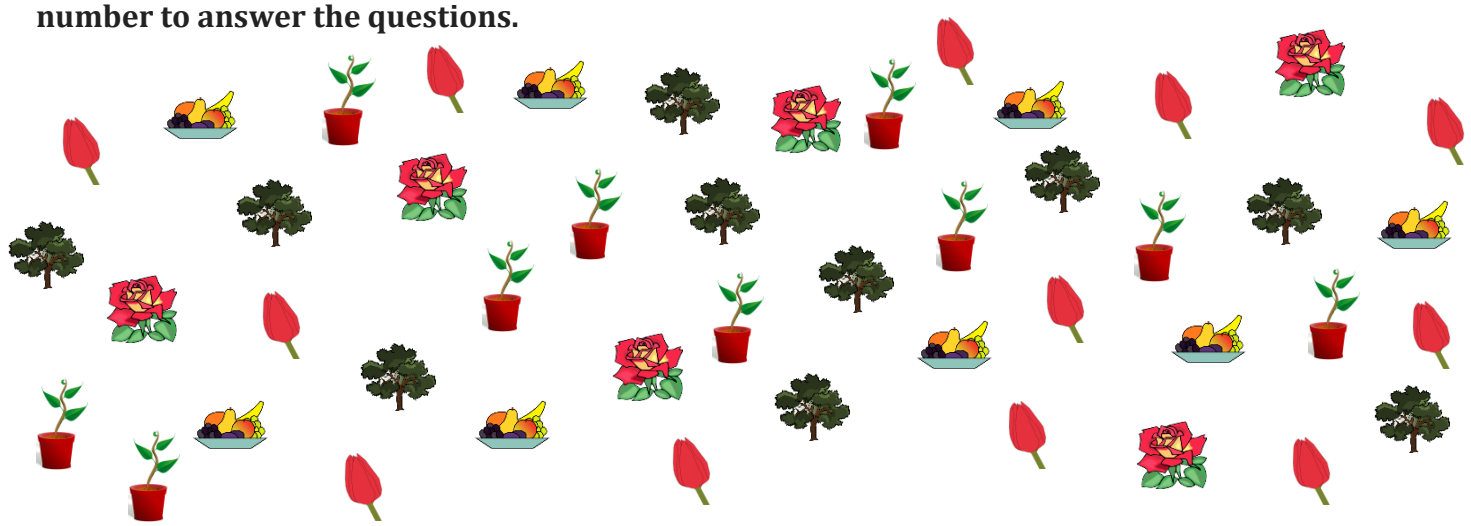

**In a community people grow few plants and trees and recorded the information of trees, plants, buds, flowers and fruits that grow in the community. Make the tally marks and write the number to answer the questions.**

| | Tally marks | Numbers |
|---|---|---|
| tree | 𝍸 𝍸 | 10 |
| flower | 𝍸 \| | 6 |
| fruits | 𝍸 \|\|\| | 8 |
| buds | 𝍸 𝍸 \|\| | 12 |
| plant | 𝍸 𝍸 | 10 |

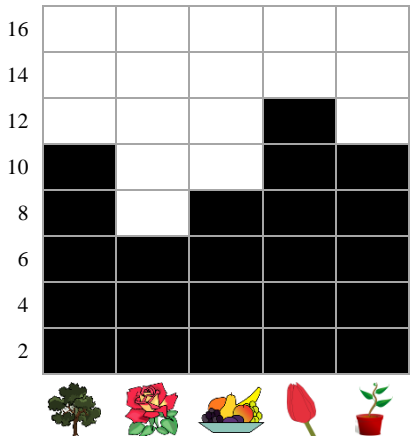


1) How many plants and trees are there in the community?

20

2) How many more fruits are there than flowers?

2

3) Which two are equal in number?

Trees and Plants

4) What is the difference in the number of buds and flowers?

6

5) Which counts more than 10?

Buds