Bar Graph

Name:_____ Date:_____

Use the tally chart below to color in the graph showing the pets that farmer had. Answer the questions using bar graph.

Tally Chart

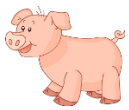	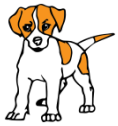	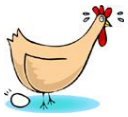	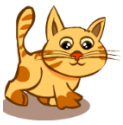	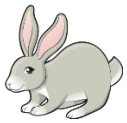
𝍸 𝍸 𝍸 𝍸	𝍸 𝍸 ||||	𝍸 𝍸 𝍸 |	𝍸 |||	𝍸 𝍸 ||

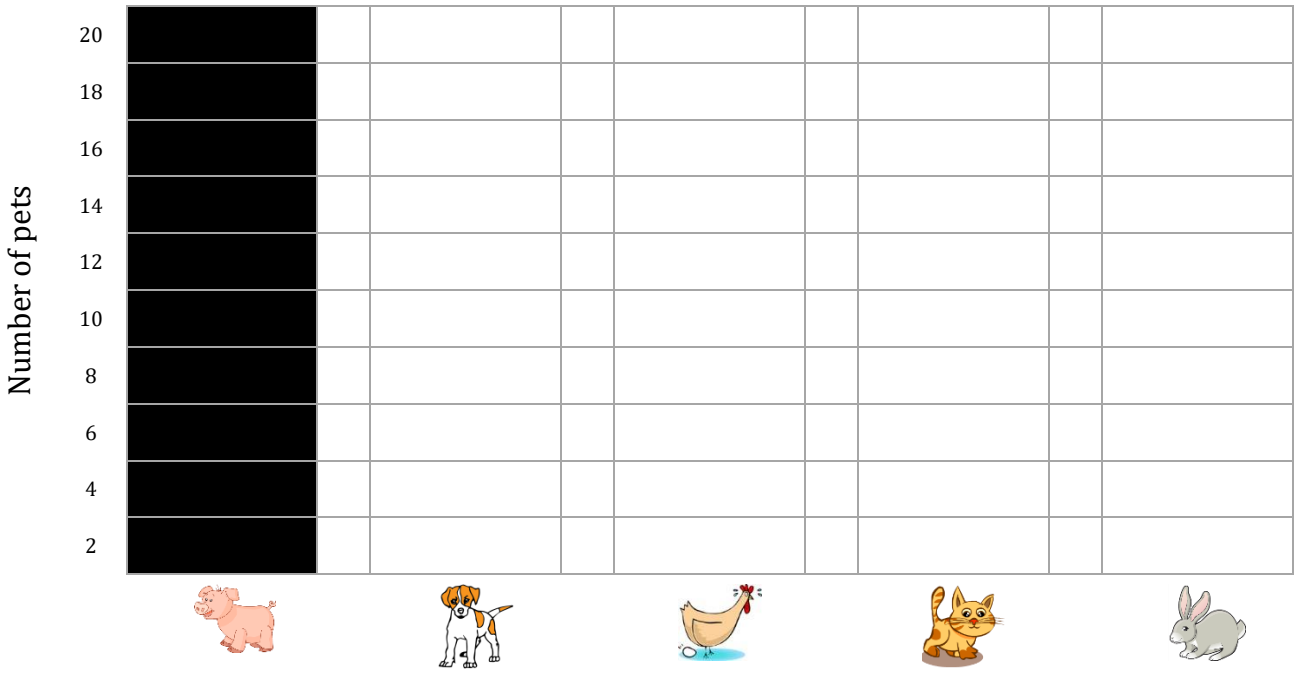

Make a Graph

Answer the questions:

1) Which was the least popular pet?

Cat

2) How many fewer Cats are there than Pigs?

_____

3) How many Rabbits do the former have?

_____

4) By counting up all the column totals find out how many pets were there altogether?

_____

Bar Graph

Name:_____ Date:_____

Use the tally chart below to color in the graph showing the pets that farmer had. Answer the questions using bar graph.

Tally Chart

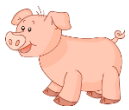	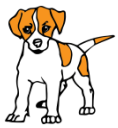	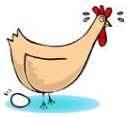	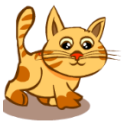	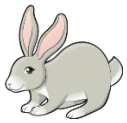
𝍸 𝍸 𝍸 𝍸	𝍸 𝍸 ||||	𝍸 𝍸 𝍸 |	𝍸 |||	𝍸 𝍸 ||

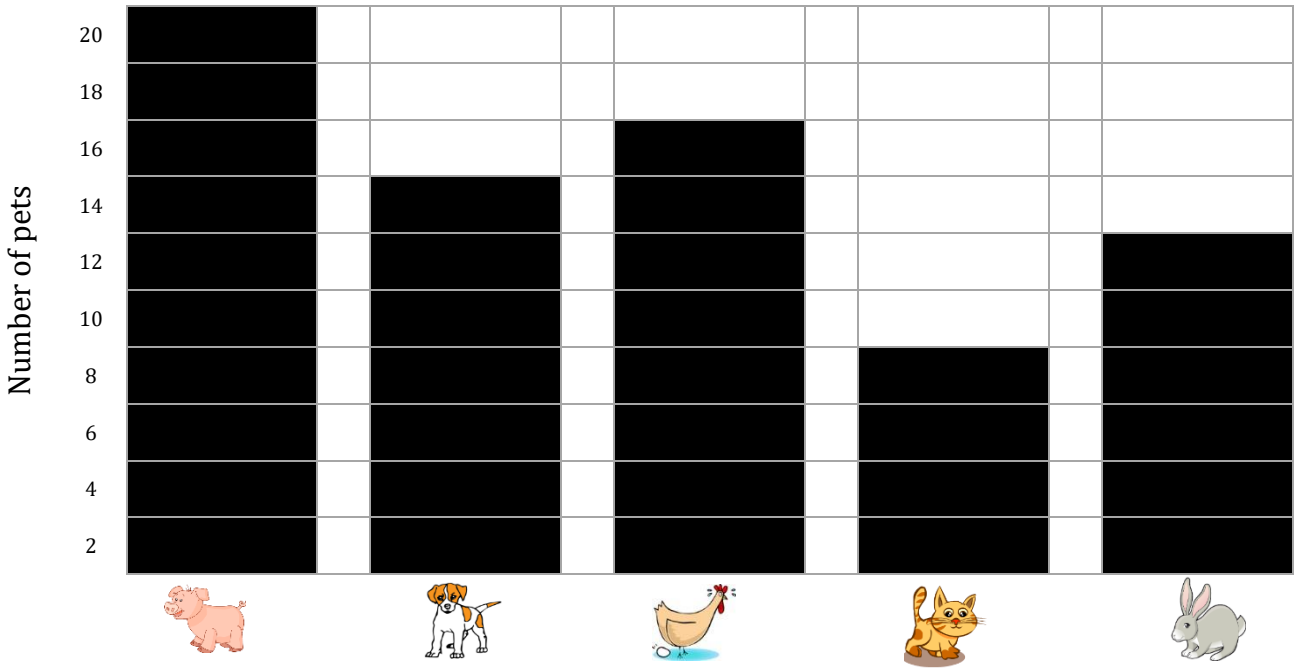

Make a Graph

Answer the questions:

1) Which was the least popular pet?

Cat

2) How many fewer Cats are there than Pigs?

12

3) How many Rabbits do the former have?

12

4) By counting up all the column totals find out how many pets were there altogether?

70