Bar Graph

Name:_____ Date:_____

Use the tally chart below to color in the bar graph on shapes. Answer the questions using bar graph.

Tally Chart

○	♡	□	☆	△
𝍸 𝍸 𝍸 𝍸 𝍸 |||	𝍸 𝍸 𝍸 |	𝍸 𝍸 𝍸 𝍸 𝍸 ||	𝍸 𝍸 𝍸 𝍸 𝍸 𝍸 𝍸 𝍸	𝍸 𝍸 𝍸 𝍸 ||||

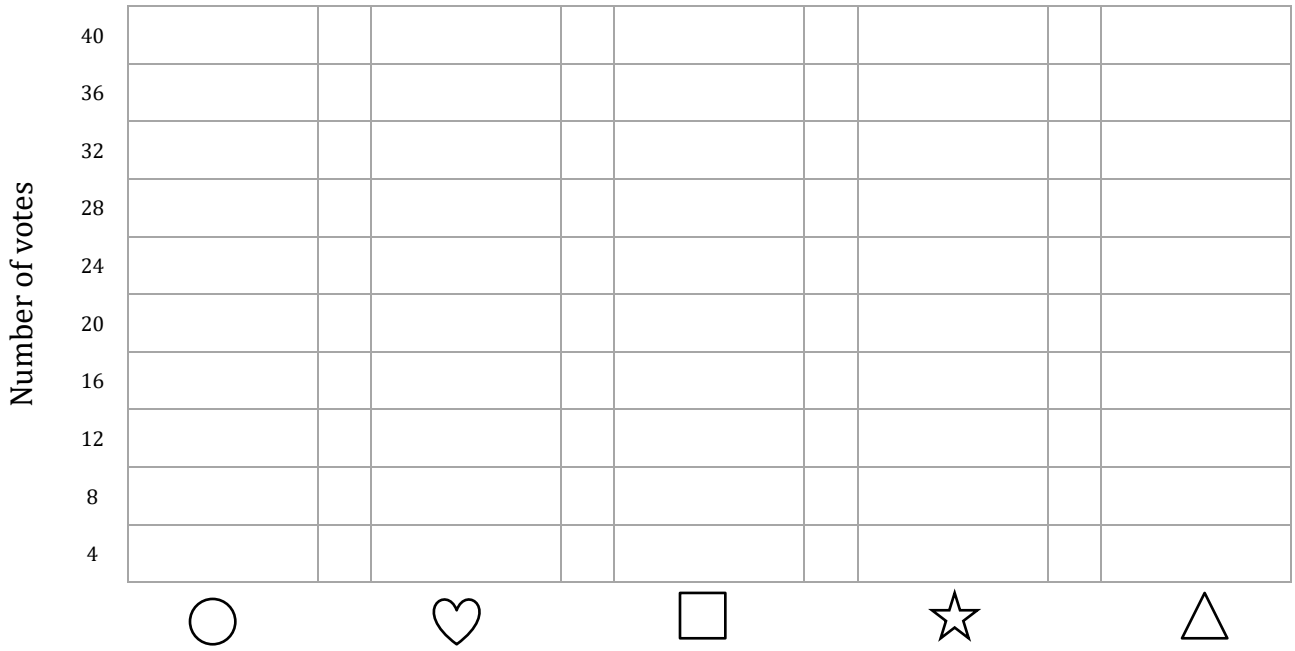

Make a Graph

Answer the questions:

1) Which shape got the fewest votes?

_____

2) How many voted for ○ ?

_____

3) □ Got more votes than ♡ . Is it true or false?

_____

4) How many votes did the ☆ and △ get?

_____

Bar Graph

Name:_____ Date:_____

Use the tally chart below to color in the bar graph on shapes. Answer the questions using bar graph.

Tally Chart

○	♡	□	☆	△
𝍸 𝍸 𝍸 𝍸 𝍸 |||	𝍸 𝍸 𝍸 |	𝍸 𝍸 𝍸 𝍸 𝍸 ||	𝍸 𝍸 𝍸 𝍸 𝍸 𝍸 𝍸 𝍸	𝍸 𝍸 𝍸 𝍸 𝍸 𝍸 𝍸 𝍸 ||||

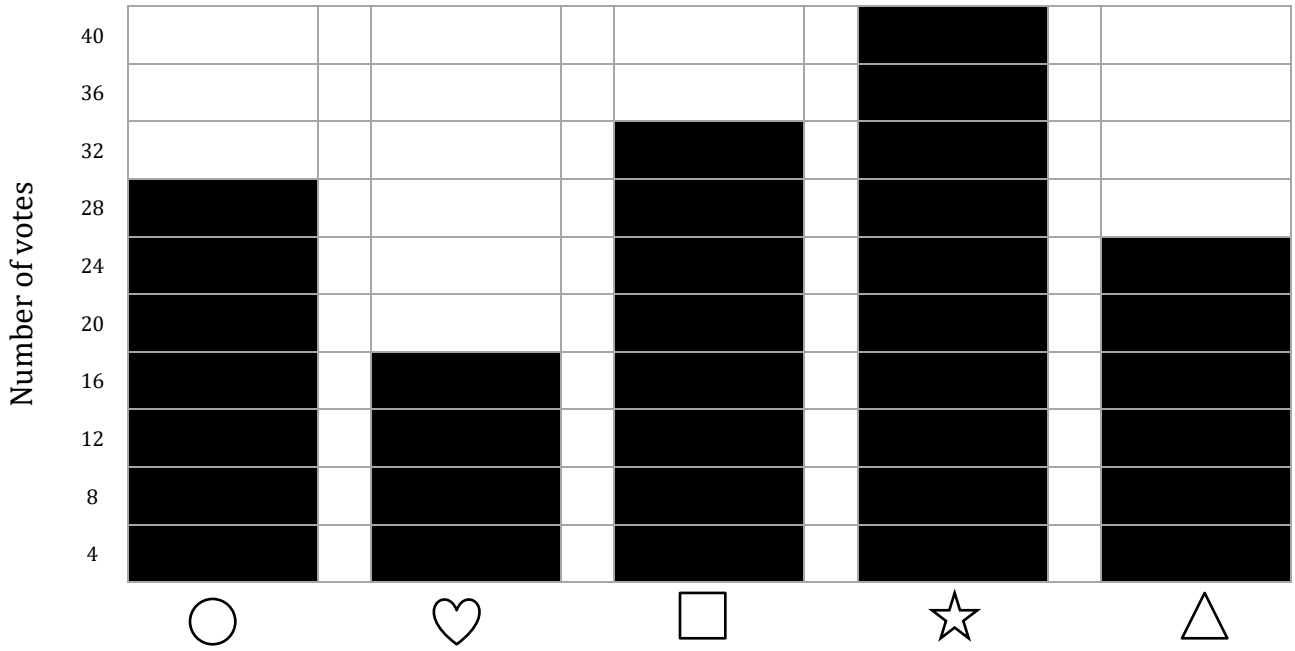

Make a Graph

Answer the questions:

1) Which shape got the fewest votes?

♡ _____

2) How many voted for ○ ?

28 _____

3) □ Got more votes than ♡ . Is it true or false?

True _____

4) How many votes did the ☆ and △ get?

64 _____