Color, Count and Graph

Name:_____ Date:_____

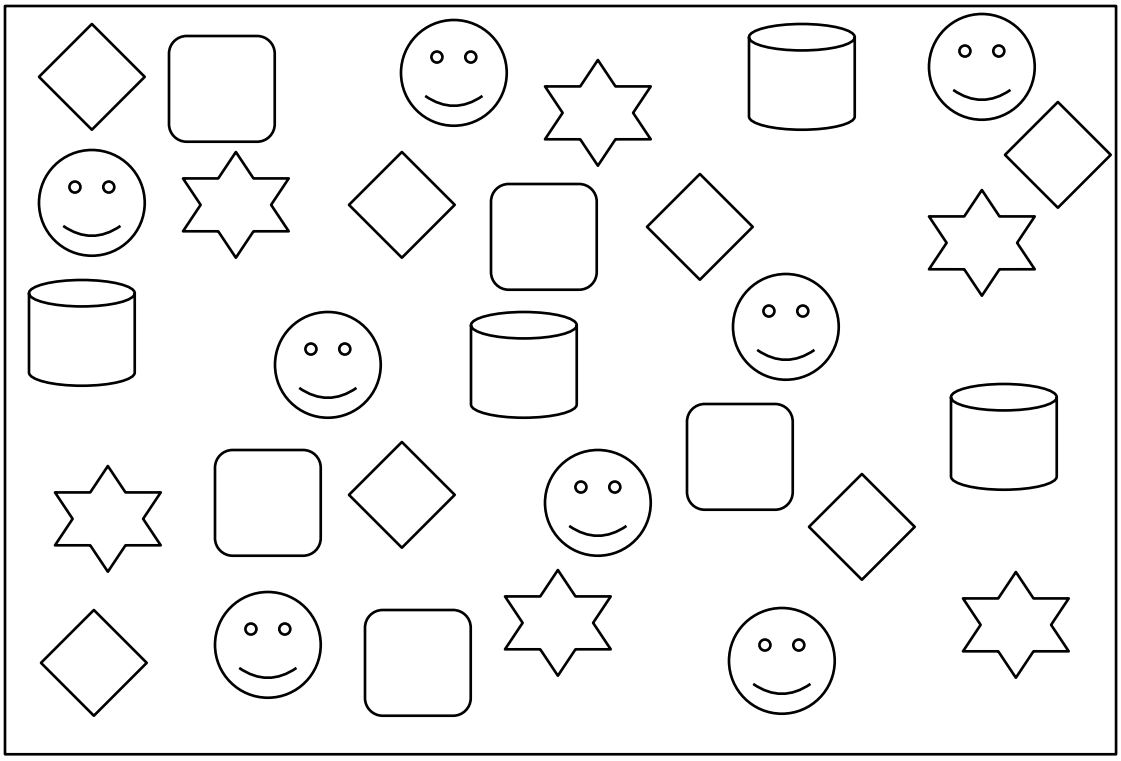

Count how many of object in the box below. Color the graph using the hint.

Hint

- Orange
- Green
- Yellow
- Pink
- Blue

Color, Count and Graph

Name:_____ Date:_____

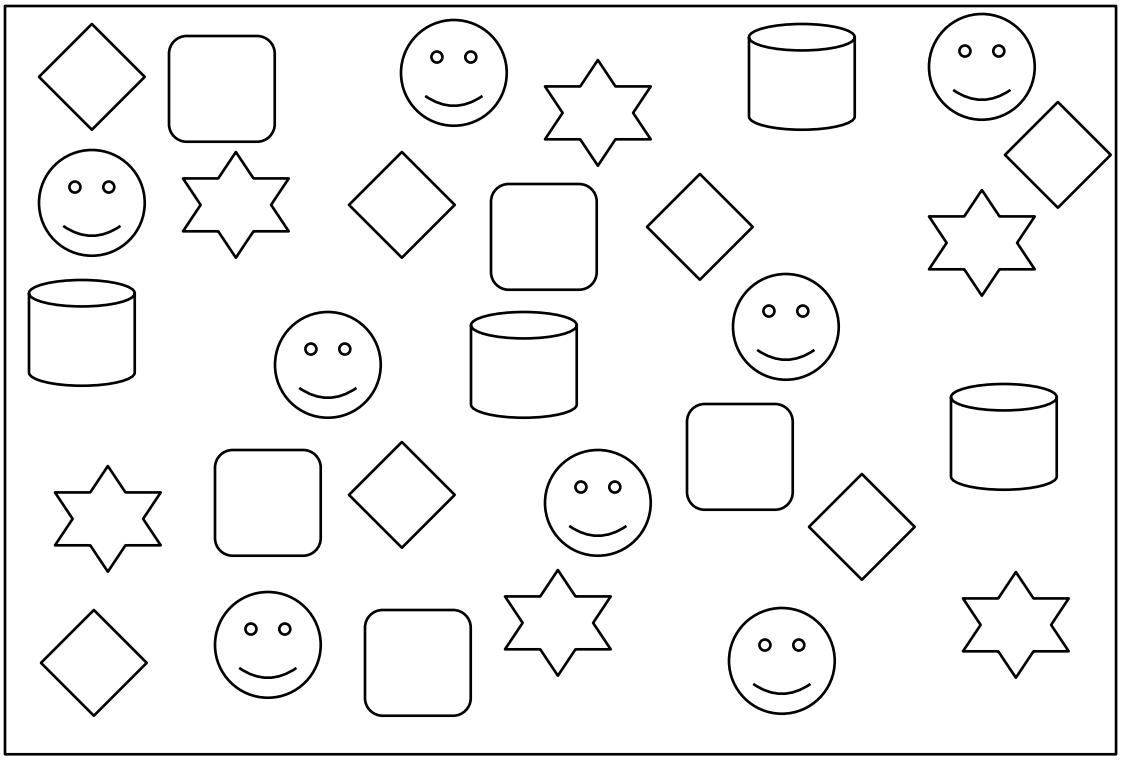

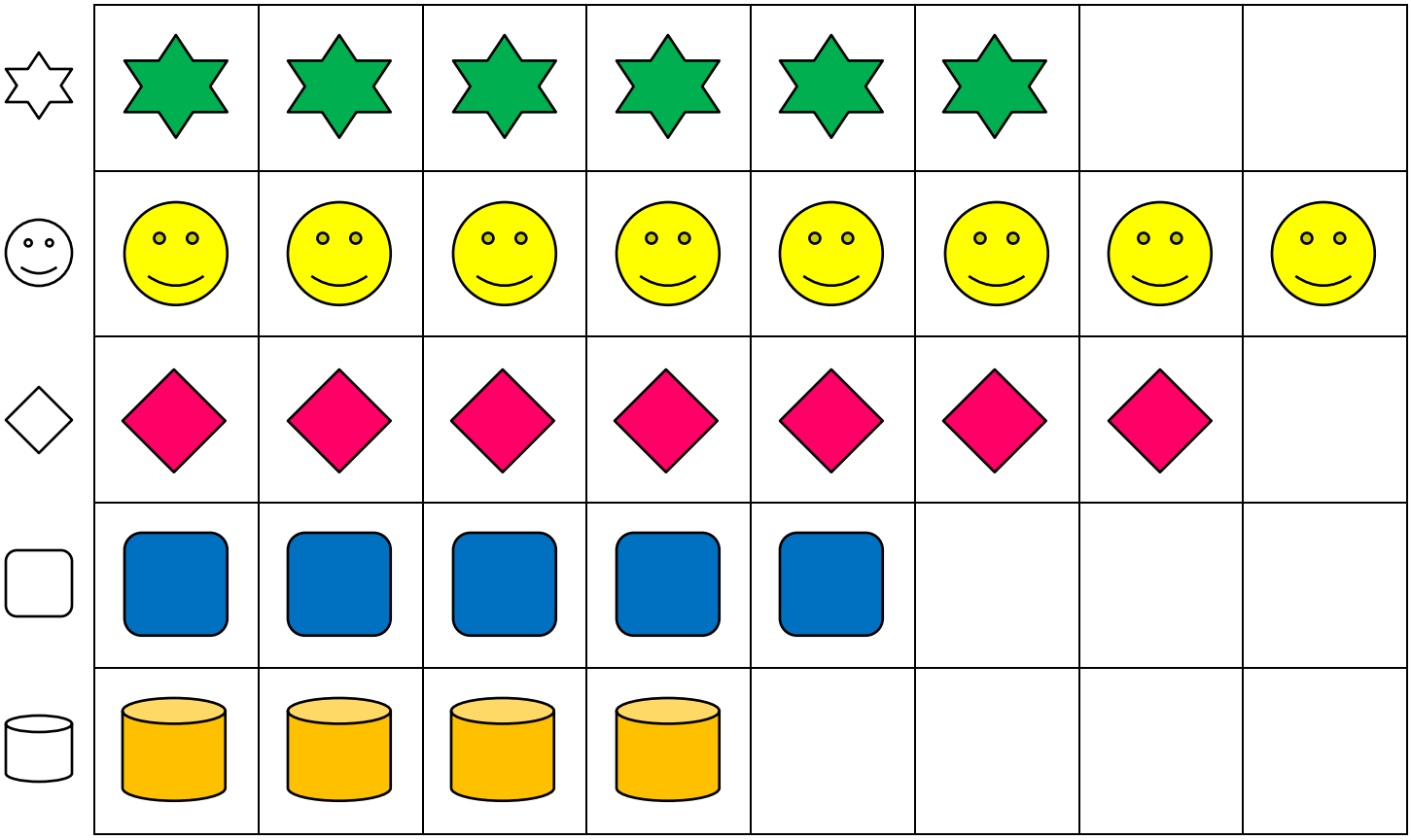

Count how many of object in the box below. Color the graph using the hint.

Hint

- Orange
- Green
- Yellow
- Pink
- Blue