Pictograph – Flowers

Name:_____ Date:_____

Cut out each flower and paste it on the graph above the same kind. Based on the graph, answer the questions.

5						
4						
3						
2						
1						
	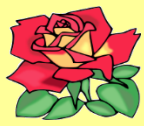	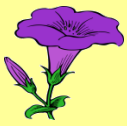	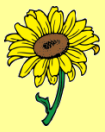	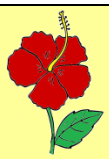	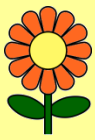	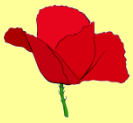

1) How many 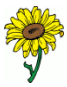 are there? _____

2) How many more 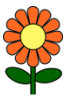 than 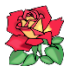 ? _____

3) How many 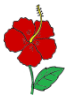 are there? _____

4) Which has the least? 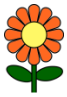 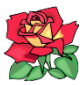 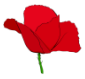

5)

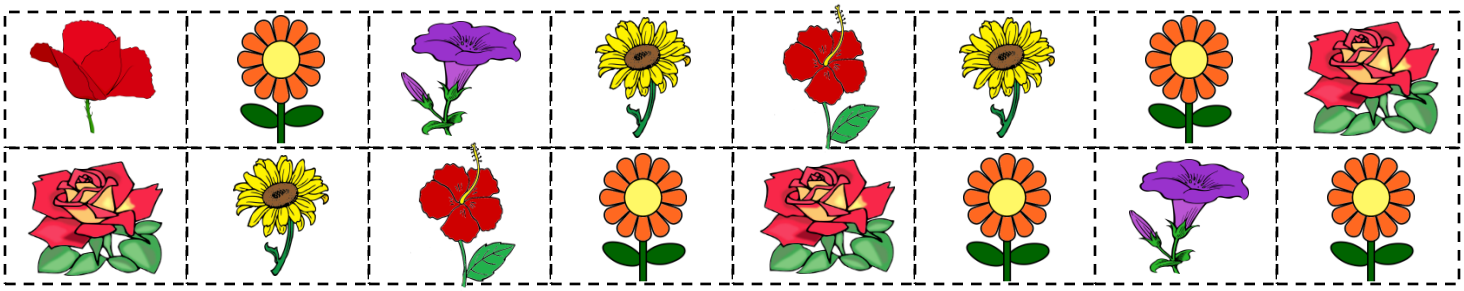

Which item is more? _____

Pictograph – Flowers

Name:_____ Date:_____

Cut out each flower and paste it on the graph above the same kind. Based on the graph, answer the questions.

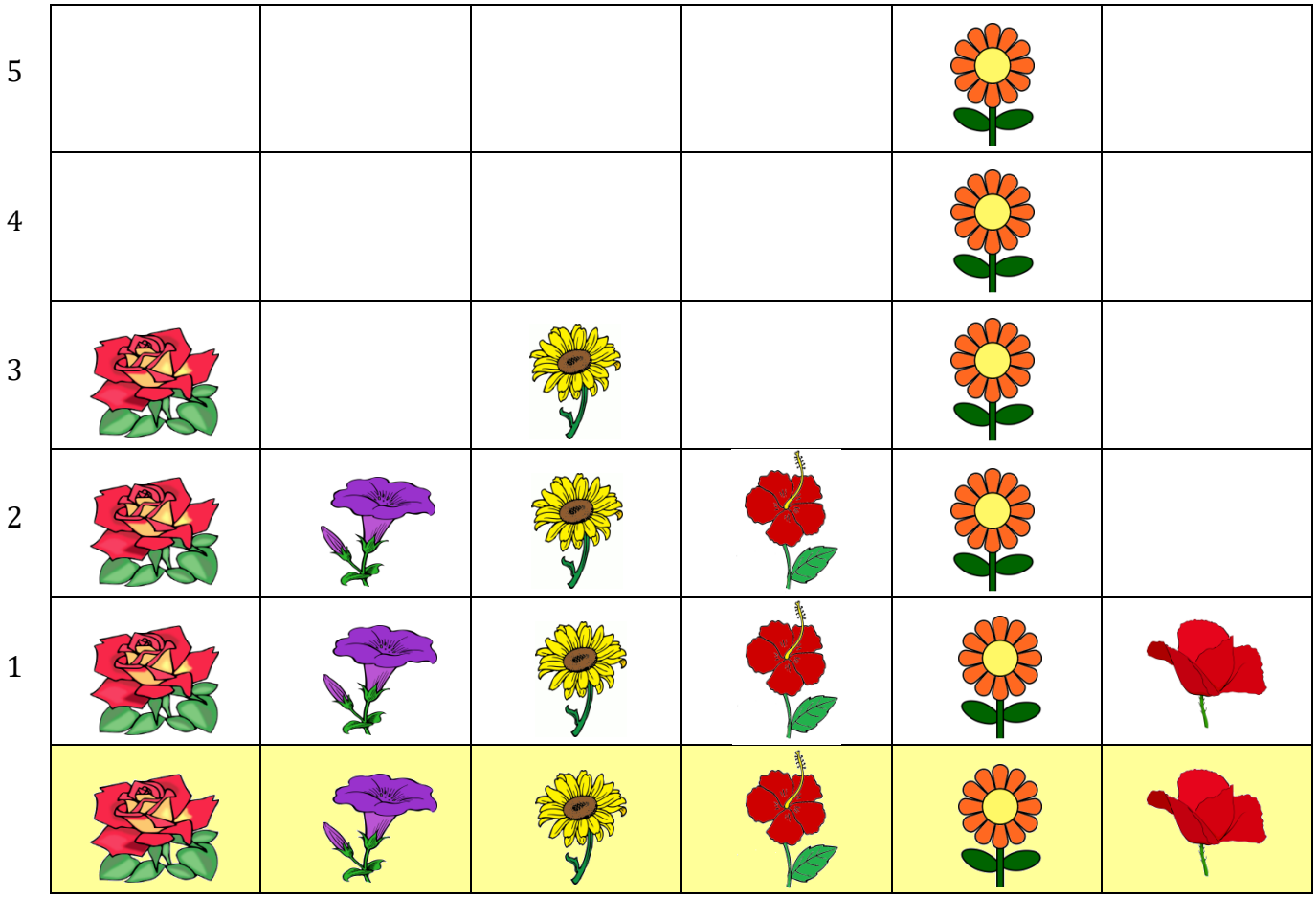

1) How many 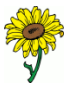 are there? 3

2) How many more 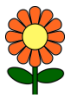 than 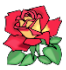 ? 2

3) How many 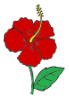 are there? 2

4) Which has the least?

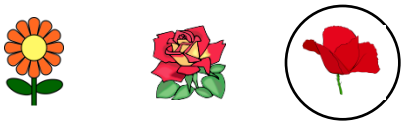

5) Which item is more? Daisy