Pictograph - Fruits

Name:_____ Date:_____

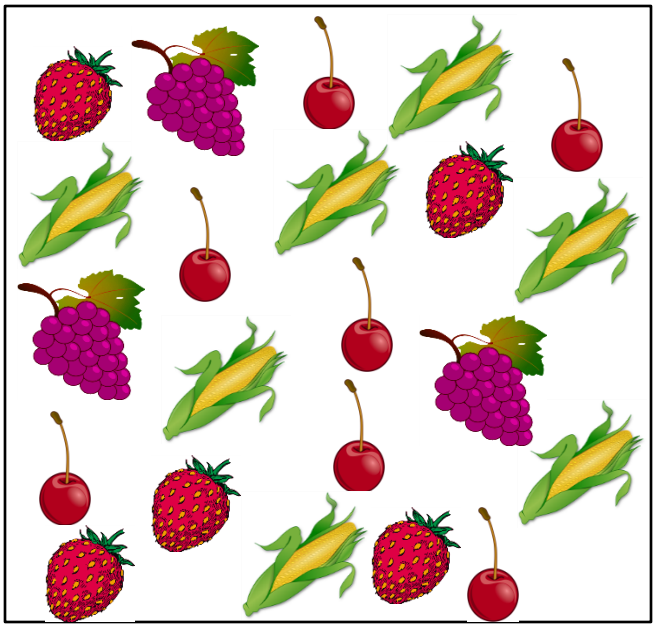

The Pictograph shows the number of fruits brought by the students. Use the graph to answer the questions.

Fruits Collection	

Hint

= 2 Fruits

Pictograph - Fruits

Name:_____ Date:_____

The Pictograph shows the number of fruits brought by the students. Use the graph to answer the questions.

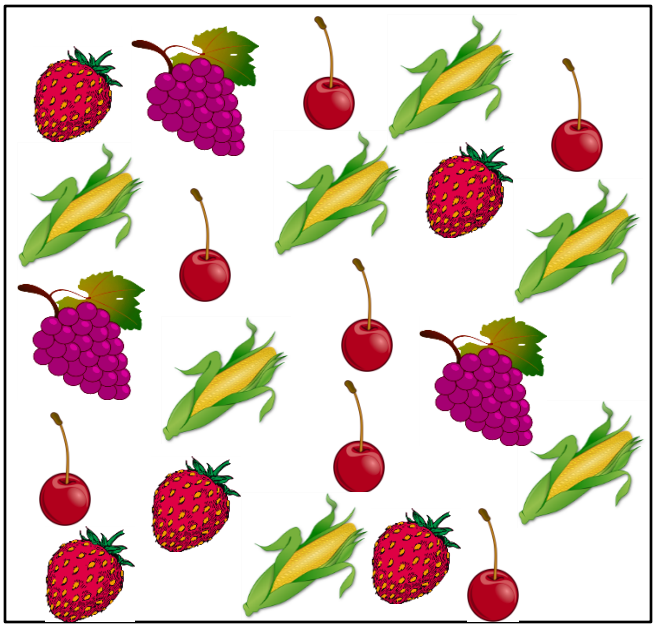

Fruits Collection	

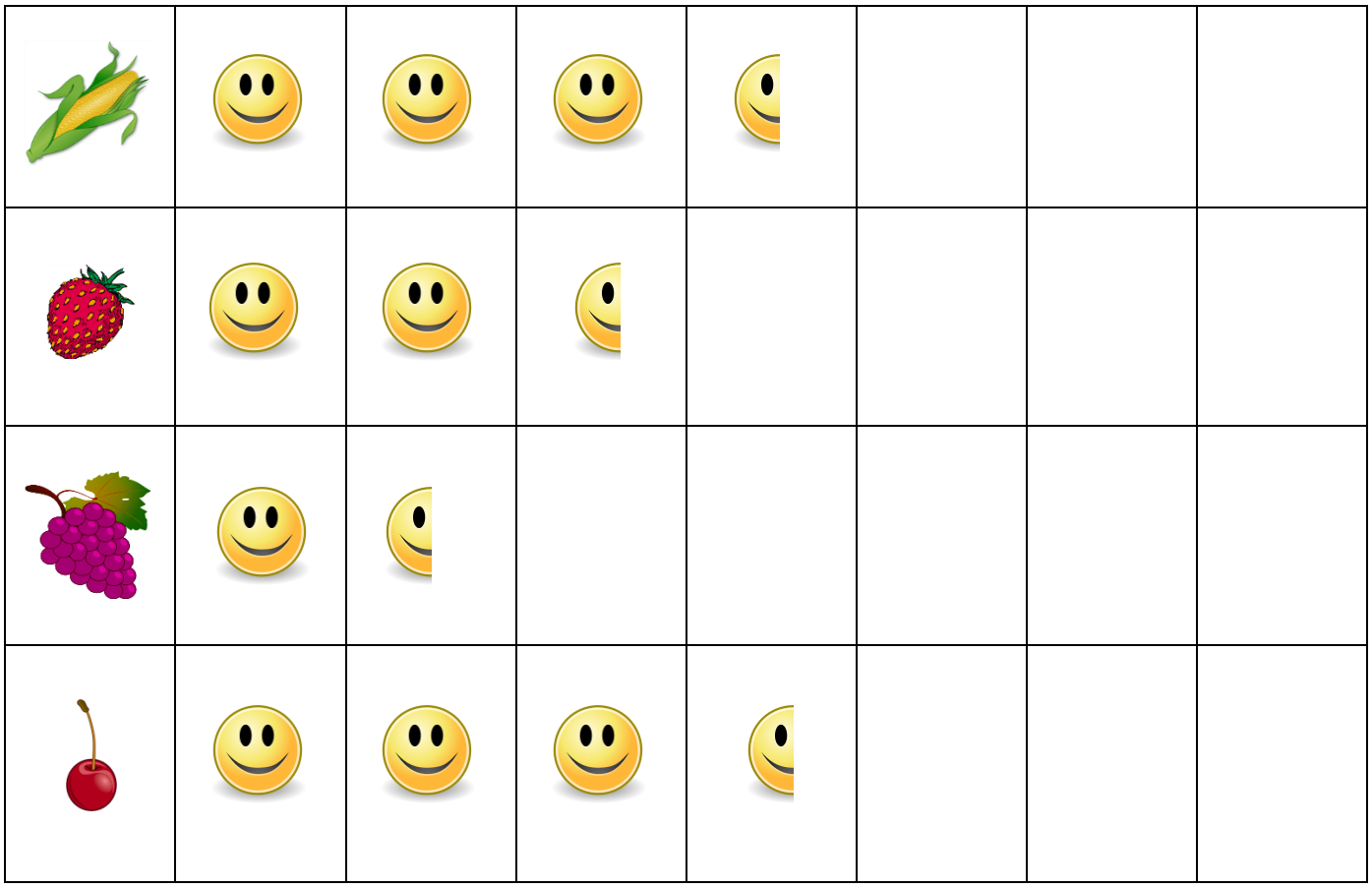

Hint

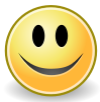

= 2 Fruits