Pictograph – Vegetables

Name:_____ Date:_____

Cut out each vegetable and paste it on the graph above the same kind. Based on the graph, answer the questions.

5						
4						
3						
2						
1						
	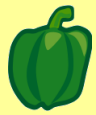	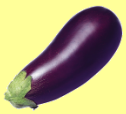	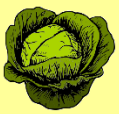	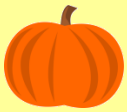	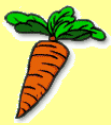	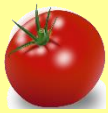

1) How many 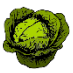 are there? 5

2) How many 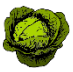 and 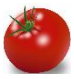 are there? _____

3) How many vegetables were there in all? _____

4) Which has the most? 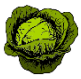 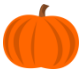 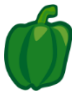

5)

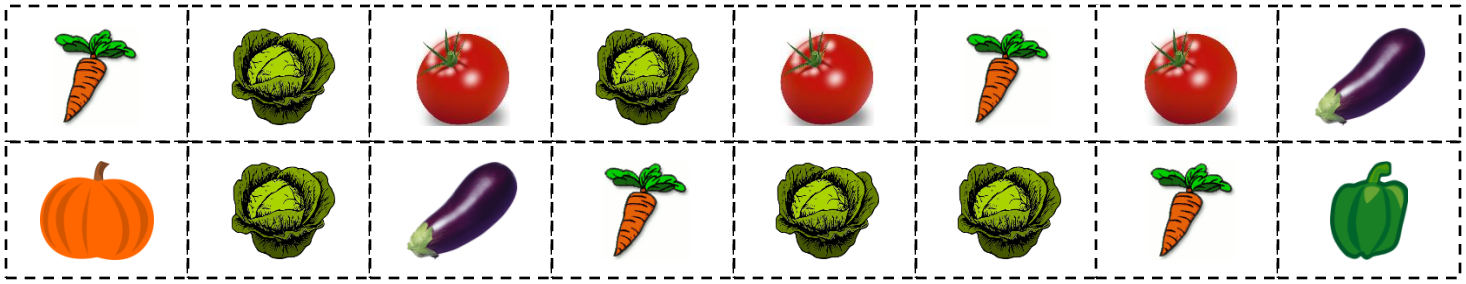

Which vegetable is purple in color? _____

Pictograph – Vegetables

Name:_____ Date:_____

Cut out each vegetable and paste it on the graph above the same kind. Based on the graph, answer the questions.

5			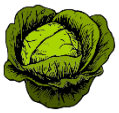			
4			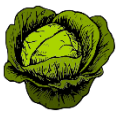		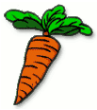	
3			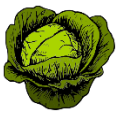		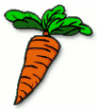	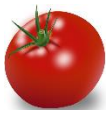
2		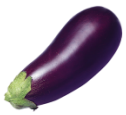	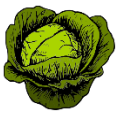		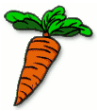	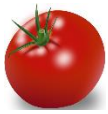
1	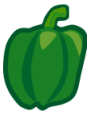	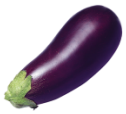	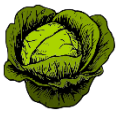	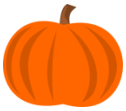	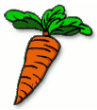	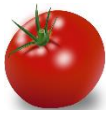
	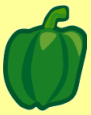	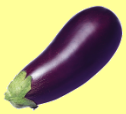	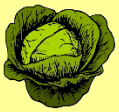	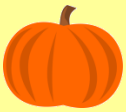	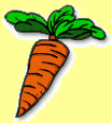	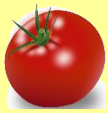

1) How many 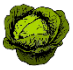 are there? 5

2) How many 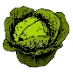 and 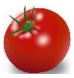 are there? 8

3) How many vegetables were there in all? 16

4) Which has the most? 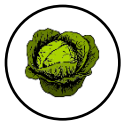 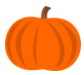 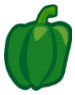

5) Which vegetable is purple in color? Eggplant