Animals Tally Chart

Name:_____ Date:_____

The table below shows the number of animals that Emily found in the farm. Use the table to complete the tally chart.

Cat	Dog	Goat	Pig	Cow
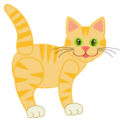	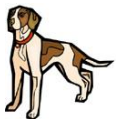	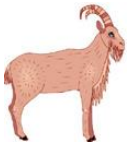	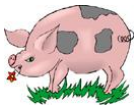	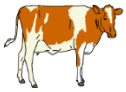
20	**30**	**15**	**10**	**14**

Animals	Tally Chart
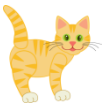	𝍸 𝍸 𝍸 𝍸
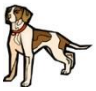	
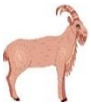	
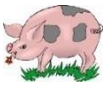	
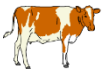	

1) Do they have more dogs or cows? Dogs

2) How many animals are there in total? _____

3) How many cats are there? _____

4) Which is the least counted animal? _____

Animals Tally Chart

Name:_____ Date:_____

The table below shows the number of animals that Emily found in the farm. Use the table to complete the tally chart.

Cat	Dog	Goat	Pig	Cow
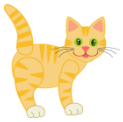	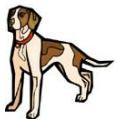	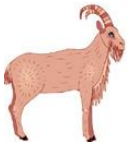	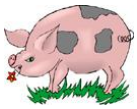	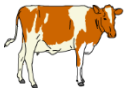
20	**30**	**15**	**10**	**14**

Animals	Tally Chart
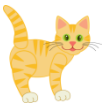	𝍸 𝍸 𝍸 𝍸
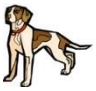	𝍸 𝍸 𝍸 𝍸 𝍸 𝍸
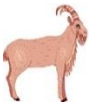	𝍸 𝍸 𝍸
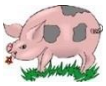	𝍸 𝍸
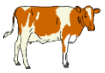	𝍸 𝍸 ||||

1) Do they have more dogs or cows? Dogs

2) How many animals are there in total? 89

3) How many cats are there? 20

4) Which is the least counted animal? Pig