Tally Chart

Name:_____ Date:_____

Use the tally chart to answer the questions.

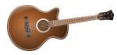	𝍸 ||||
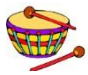	𝍸 𝍸 ||||
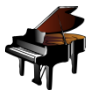	𝍸 𝍸 𝍸 ||
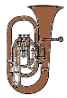	𝍸 ||

1) How many fewer kids learn tuba than drum?

_____

2) If 7 more children learn piano, which one will top the chart, piano or tuba?

_____

3) Which musical instrument has only 5 more children learning it than guitar?

_____

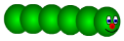	𝍸 𝍸 |||
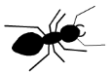	𝍸 𝍸 𝍸 ||
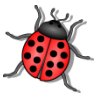	𝍸 𝍸 𝍸 𝍸 |||
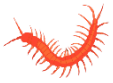	𝍸 𝍸 𝍸 ||

1) Do you see more ladybugs or caterpillar?

_____

2) Which of the two types of insects that counts to 17 exactly?

_____

3) How many insets are there in total?

_____

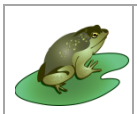	𝍸
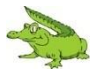	𝍸 |
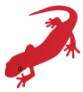	𝍸 𝍸 |
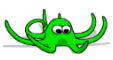	𝍸 𝍸 𝍸 |

1) Which one counts more?

_____

2) Is there any two in same number?

_____

3) Write the name of the red reptile?

_____

Tally Chart

Name:_____ Date:_____

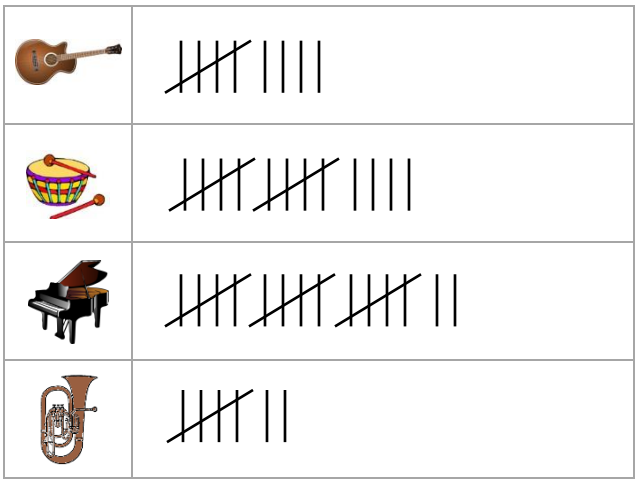

Use the tally chart to answer the questions.

1) How many fewer kids learn tuba than drum?

7

2) If 7 more children learn piano, which one will top the chart, piano or tuba?

Piano

3) Which musical instrument has only 5 more children learning it than guitar?

Drum

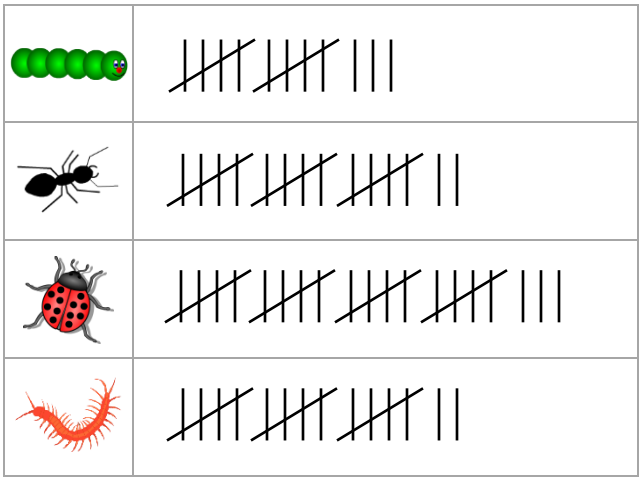

1) Do you see more ladybugs or caterpillar?

Ladybug

2) Which of the two types of insects that counts to 17 exactly?

Ant and Centipede

3) How many insets are there in total?

70

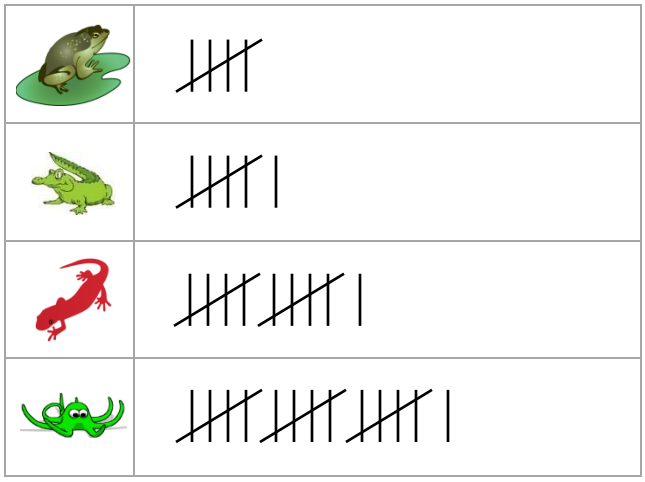

1) Which one counts more?

Octopus

2) Is there any two in same number?

No

3) Write the name of the red reptile?

Lizard