Tally Chart

Name:_____ Date:_____

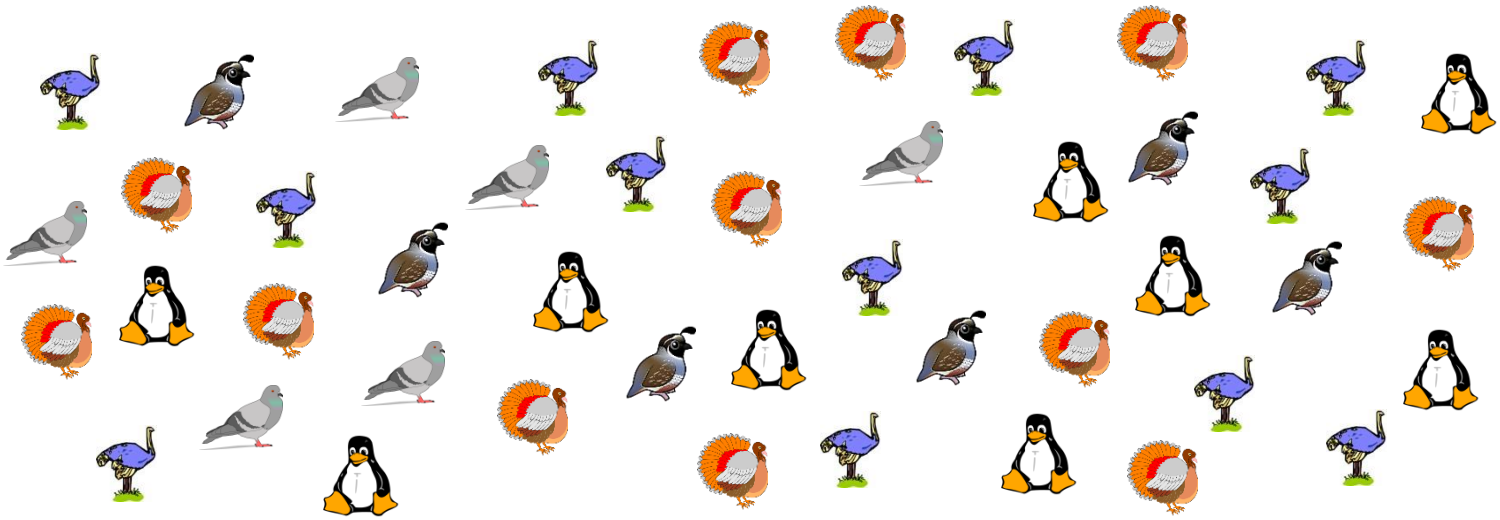

Students counted how many of each type of birds they saw while going to school. Make the tally chart and write the number to answer the questions.

Types of birds	Tally marks	Numbers
pigeon	𝍸 |	
penguin		
quail		
turkey		
ostrich		

24					
21					
18					
15					
12					
9					
6					
3					

1) How many types birds are there?

_____

2) How many turkeys and ostriches did students saw all together while going to the school?

_____

3) How many fewer quails than penguin are there?

_____

4) What is the scale on the graph count by?

_____

5) Did more students saw pigeon or ostrich?

_____

Tally Chart

Name:_____ Date:_____

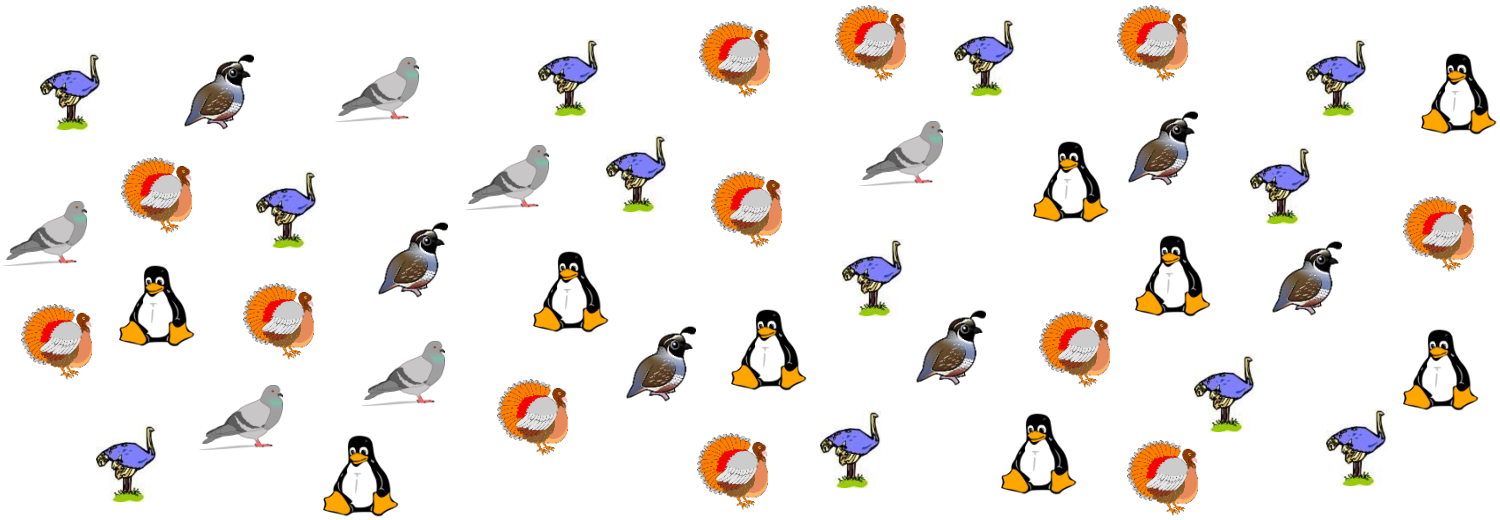

Students counted how many of each type of birds they saw while going to school. Make the tally chart and write the number to answer the questions.

Types of birds	Tally marks	Numbers
pigeon	𝍸 |	6
penguin	𝍸 ||||	9
quail	𝍸 |	6
turkey	𝍸 𝍸 ||	12
ostrich	𝍸 𝍸 ||	12

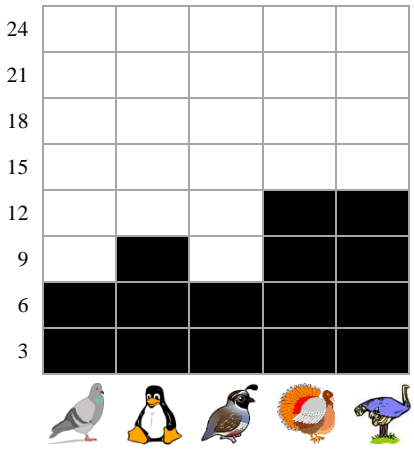

1) How many types birds are there?

5

2) How many turkeys and ostriches did students saw all together while going to the school?

24

3) How many fewer quails than penguin are there?

3

4) What is the scale on the graph count by?

3

5) Did more students saw pigeon or ostrich?

Ostrich