Count, Tally and Graph

Name:_____ Date:_____

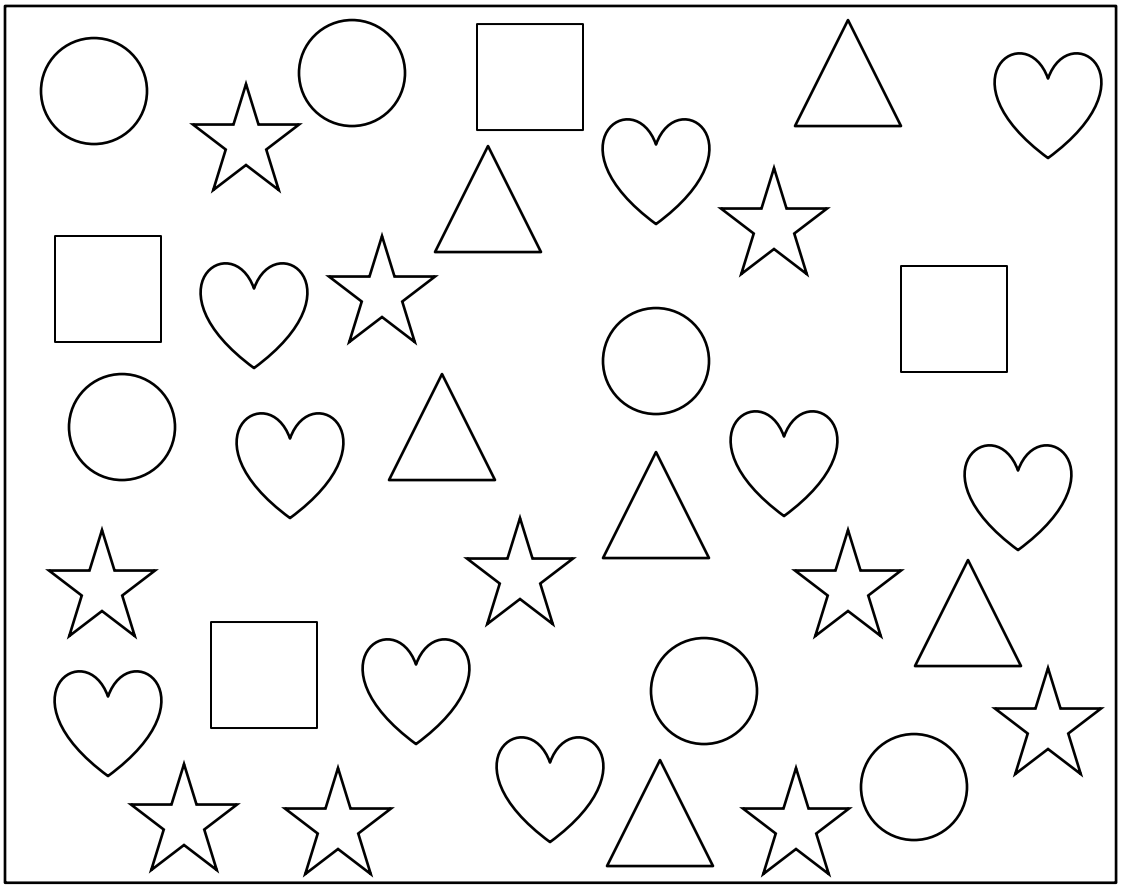

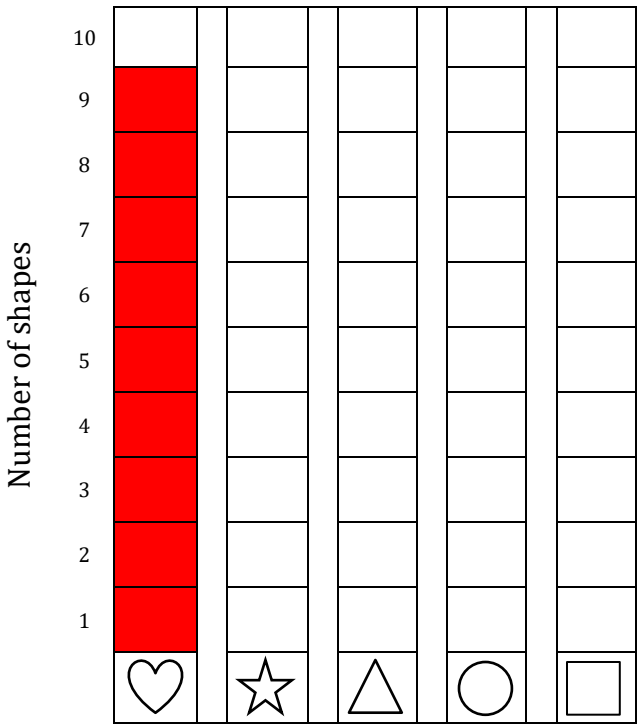

Count how many of shapes in the box below and fill the tally chart. Color the graph using the hint.

Hint

- **Red**
- **Yellow**
- **Green**
- **Orange**
- **Blue**

Shapes	Tally Chart
♡	~~||||~~ ||||
☆	
△	
○	
□	

Count, Tally and Graph

Name:_____ Date:_____

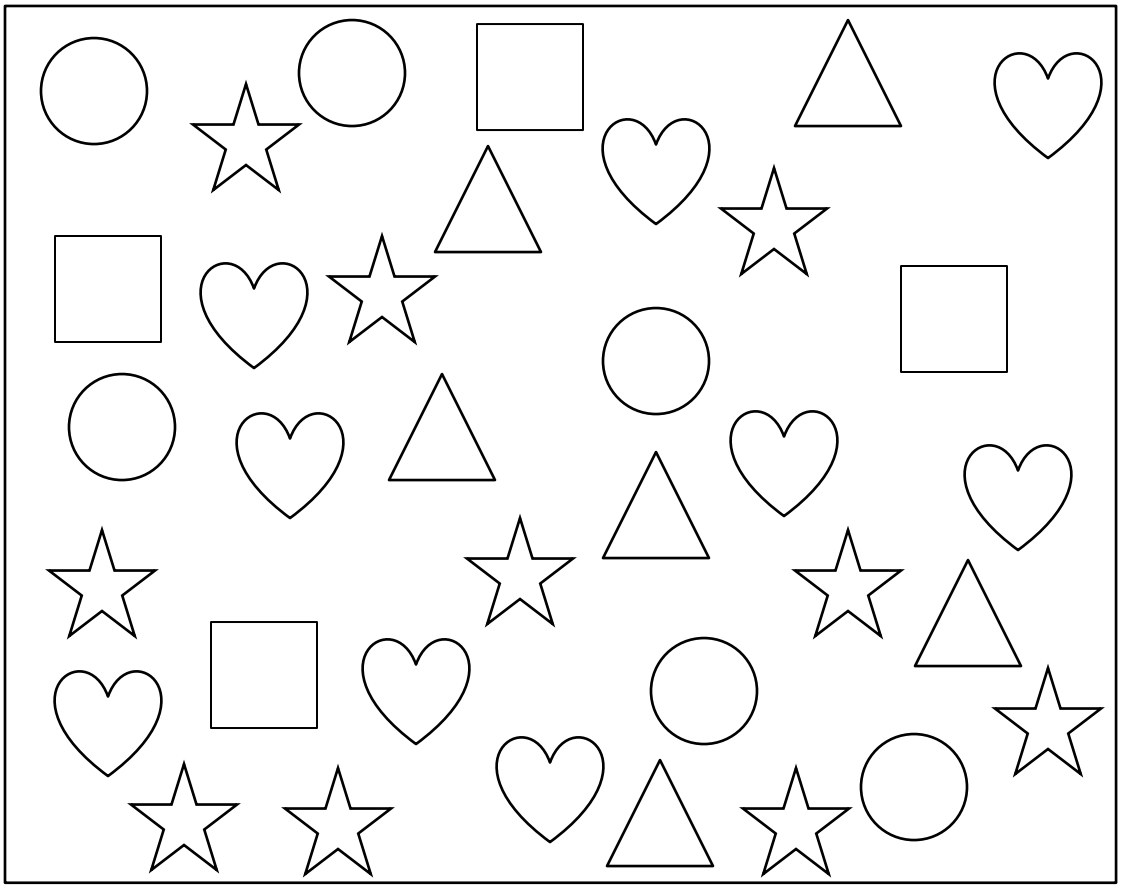

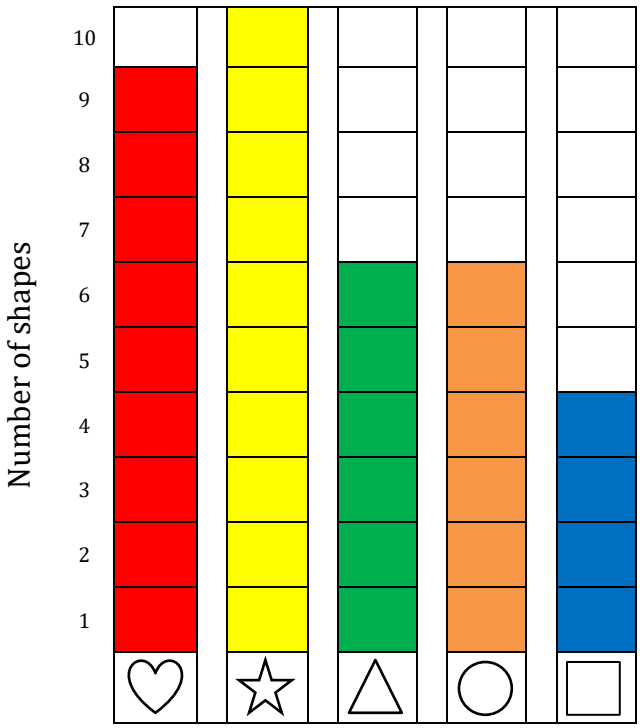

Count how many of shapes in the box below and fill the tally chart. Color the graph using the hint.

Hint

- Red
- Yellow
- Green
- Orange
- Blue

Shapes	Tally Chart
♡	~~||||~~ ||||
☆	~~||||~~ ~~||||~~
△	~~||||~~ |
○	~~||||~~ |
□	||||