


Count, Tally and Graph











Name: _____






Date: _____

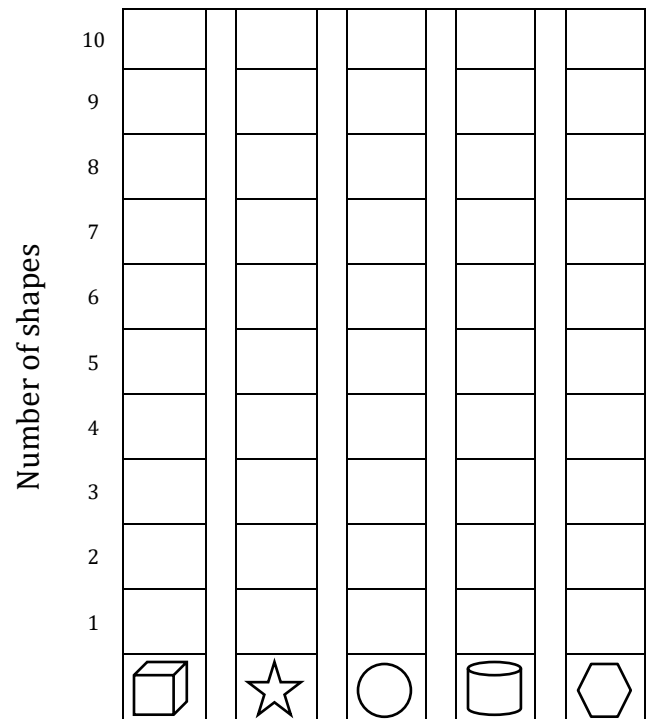
Count how many of shapes in the box below and fill the tally chart. Color the graph using the hint.



Hint

-   **Green**
-   **Red**
-   **Yellow**
-   **Blue**
-   **Orange**

Shapes	Tally Chart
	
	
	
	
	




Count, Tally and Graph











Name: _____

Date: _____

Count how many of shapes in the box below and fill the tally chart. Color the graph using the hint.



Hint

-   **Green**
-   **Red**
-   **Yellow**
-   **Blue**
-   **Orange**

Shapes	Tally Chart
