Count, Tally and Graph

Name:_____ Date:_____

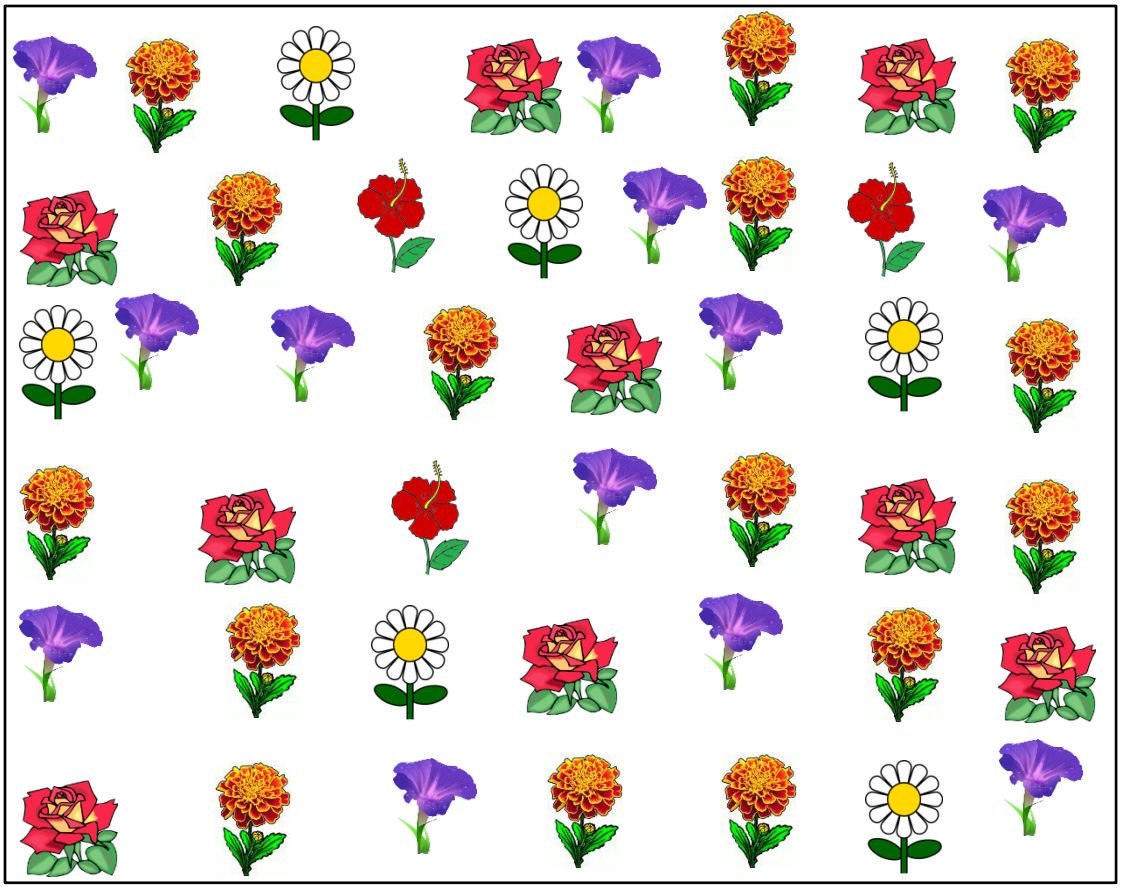

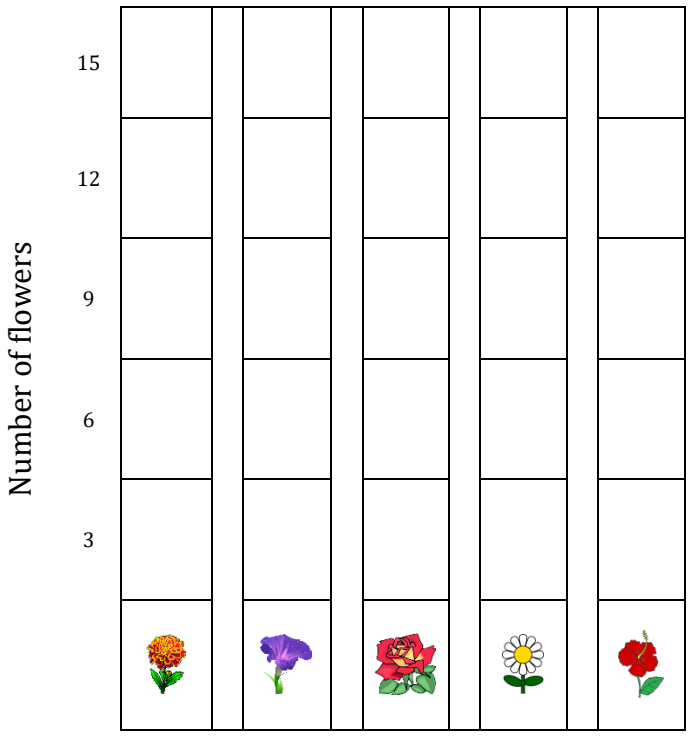

Count how many of flowers in the box below and fill the tally chart. Color the graph using the hint.

Hint

- Orange
- Violet
- Pink
- Yellow
- Red

Flowers	Tally Chart

Count, Tally and Graph

Name:_____ Date:_____

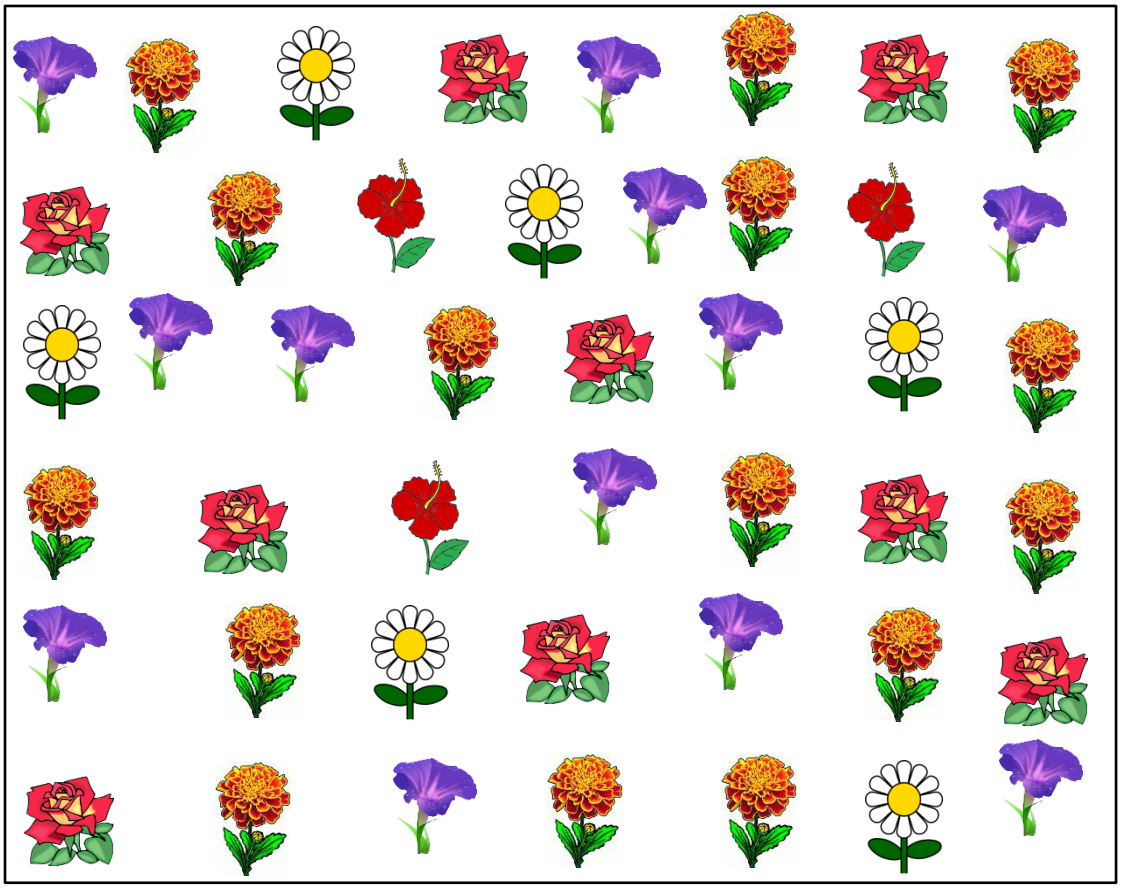

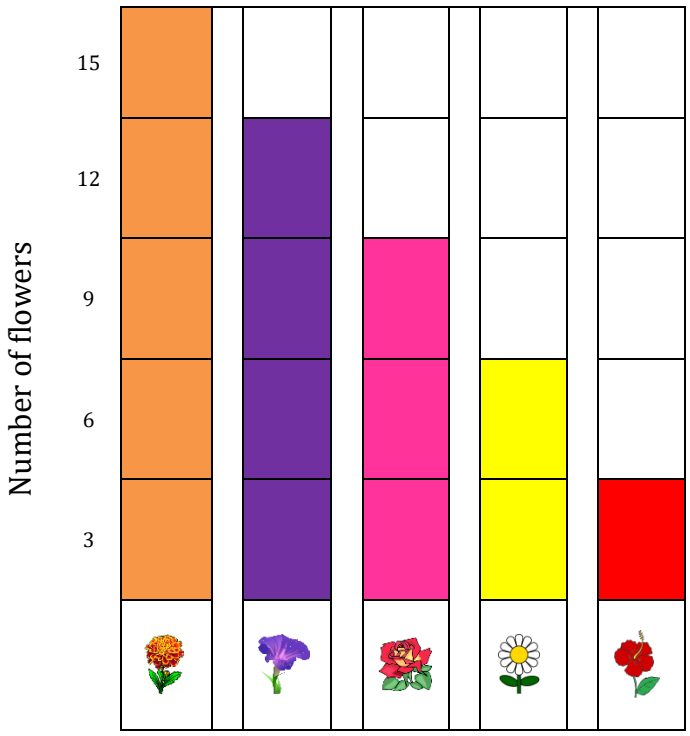

Count how many of flowers in the box below and fill the tally chart. Color the graph using the hint.

Hint

- Orange
- Violet
- Pink
- Yellow
- Red

Flowers	Tally Chart
	~~||||~~ ~~||||~~ ~~||||~~
	~~||||~~ ~~||||~~ ||
	~~||||~~ ||||
	~~||||~~ |
	|||