Count, Tally and Graph

Name:_____ Date:_____

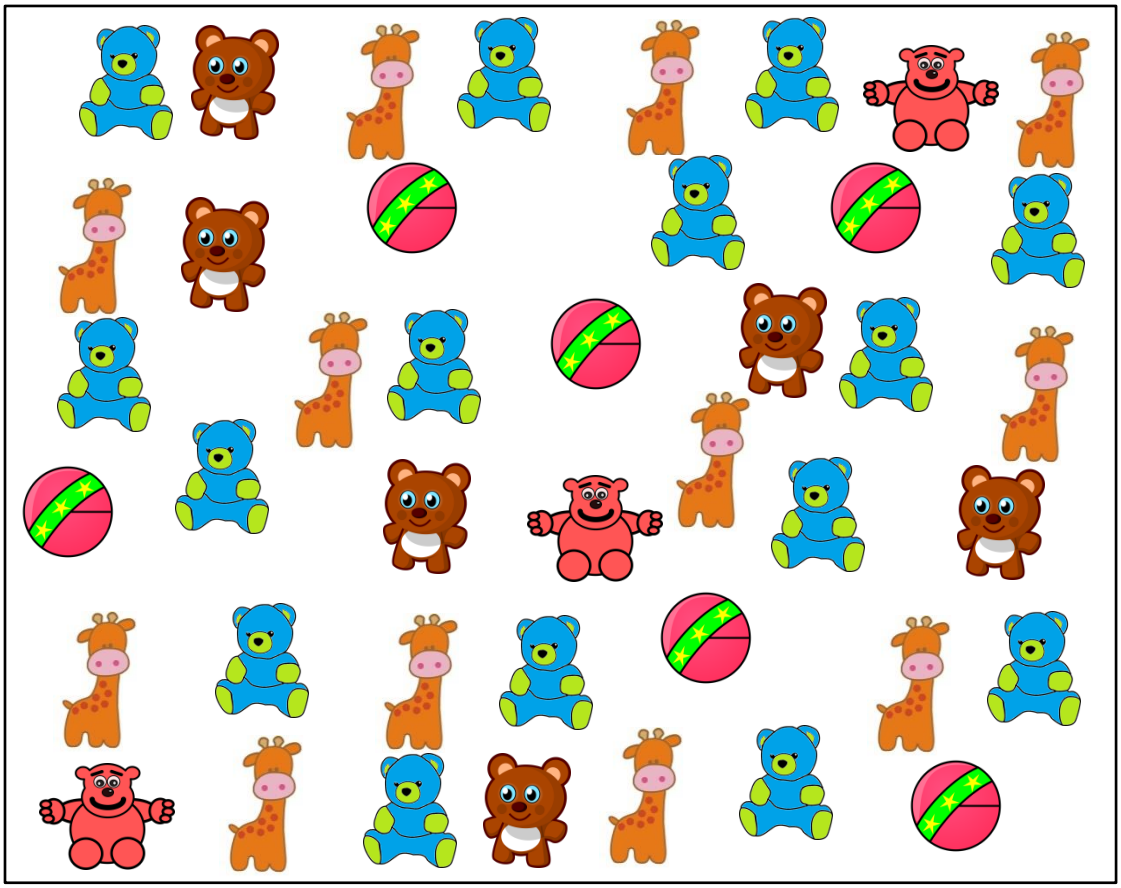

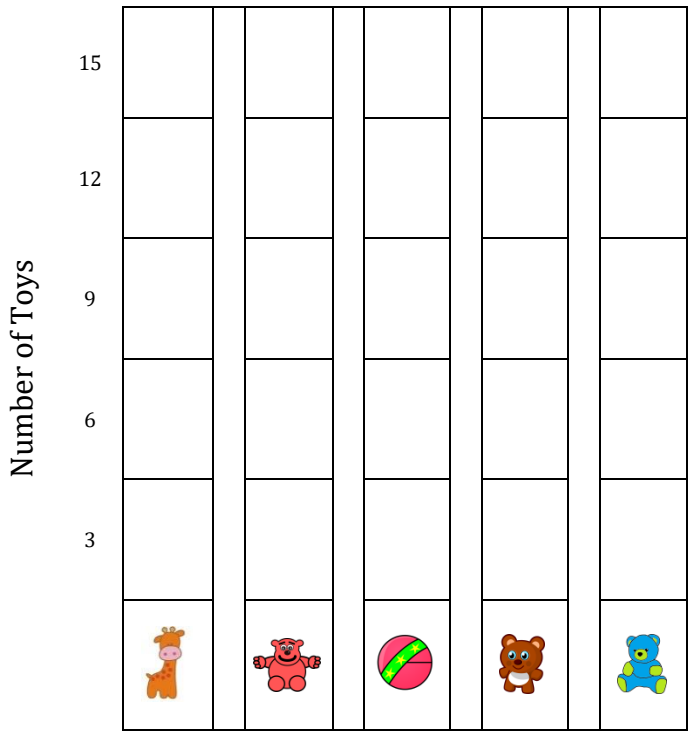

Count how many of toys in the box below and fill the tally chart. Color the graph using the hint.

Hint

- Orange
- Red
- Pink
- Brown
- Blue

Toys	Tally Chart

Count, Tally and Graph

Name:_____ Date:_____

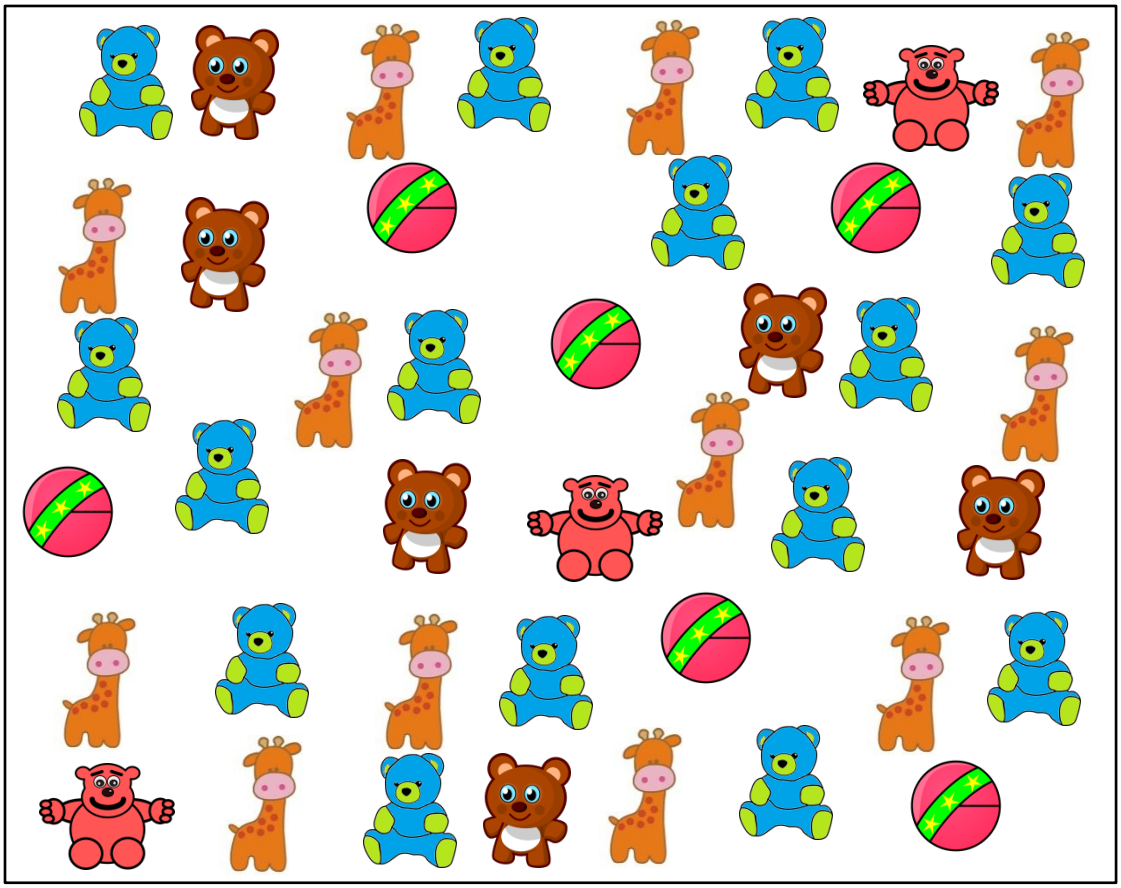

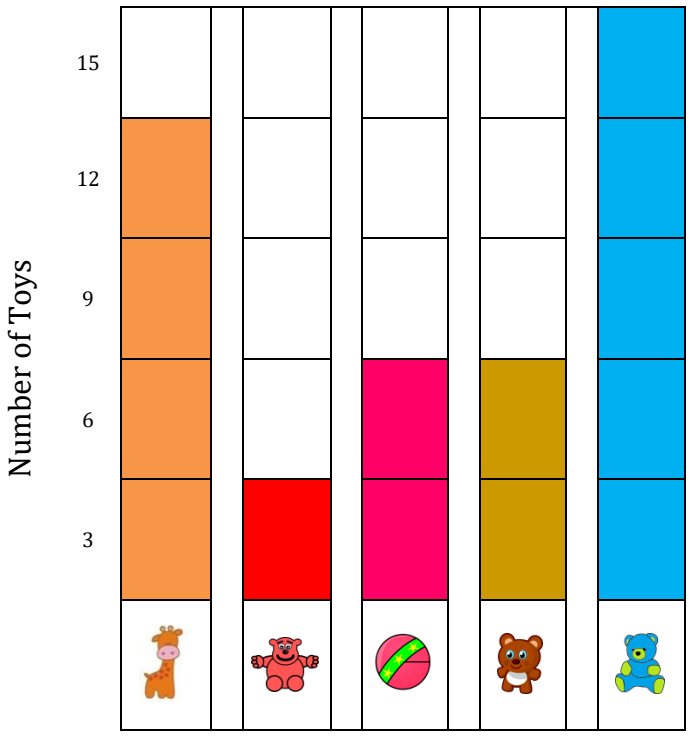

Count how many of toys in the box below and fill the tally chart. Color the graph using the hint.

Hint

- Orange
- Red
- Pink
- Brown
- Blue

Toys	Tally Chart
	𝍸 𝍸 ||
	|||
	𝍸 |
	𝍸 |
	𝍸 𝍸 𝍸