Count, Tally and Graph

Name:_____ Date:_____

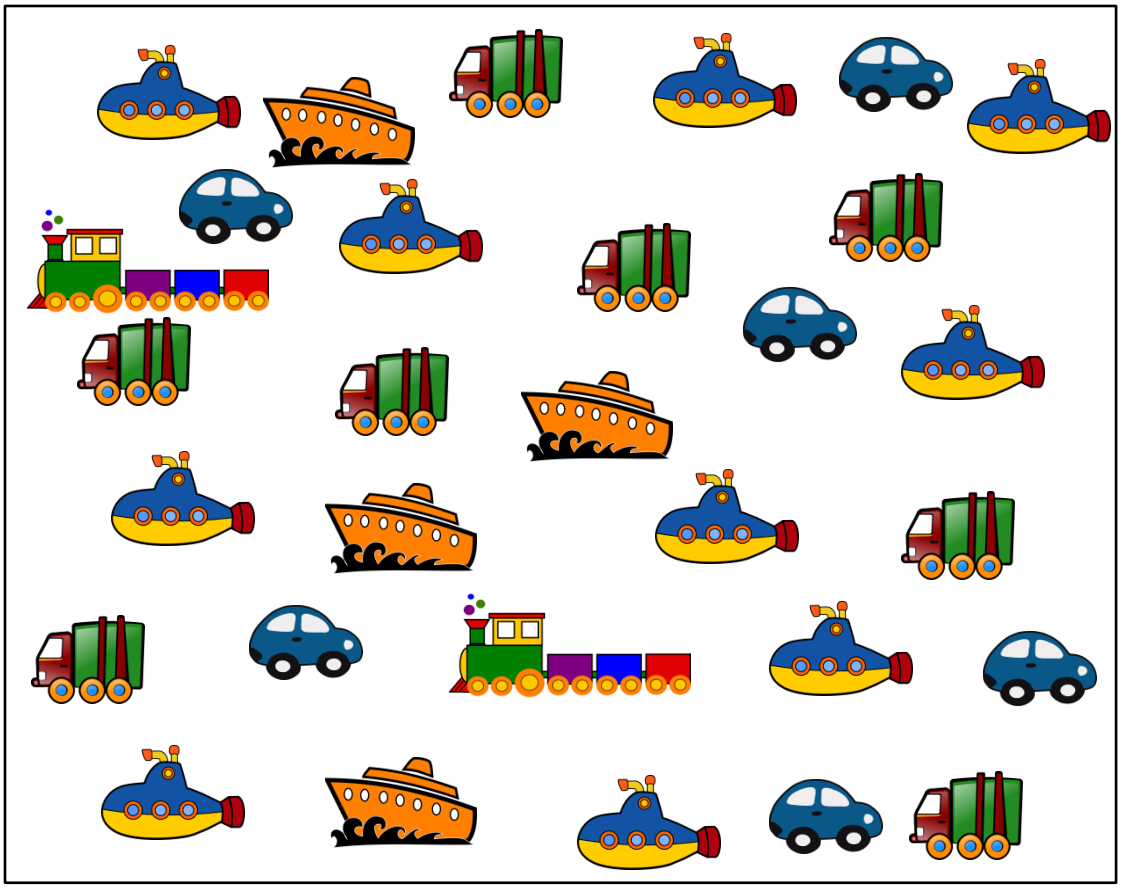

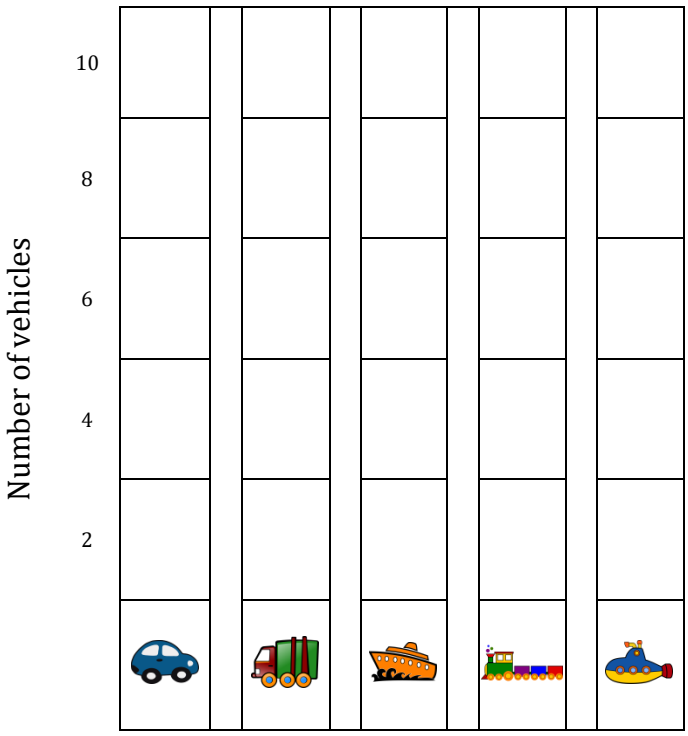

Count how many of vehicles in the box below and fill the tally chart. Color the graph using the hint.

Hint

- Blue
- Green
- Orange
- Red
- Yellow

Vehicles	Tally Chart

Count, Tally and Graph

Name:_____ Date:_____

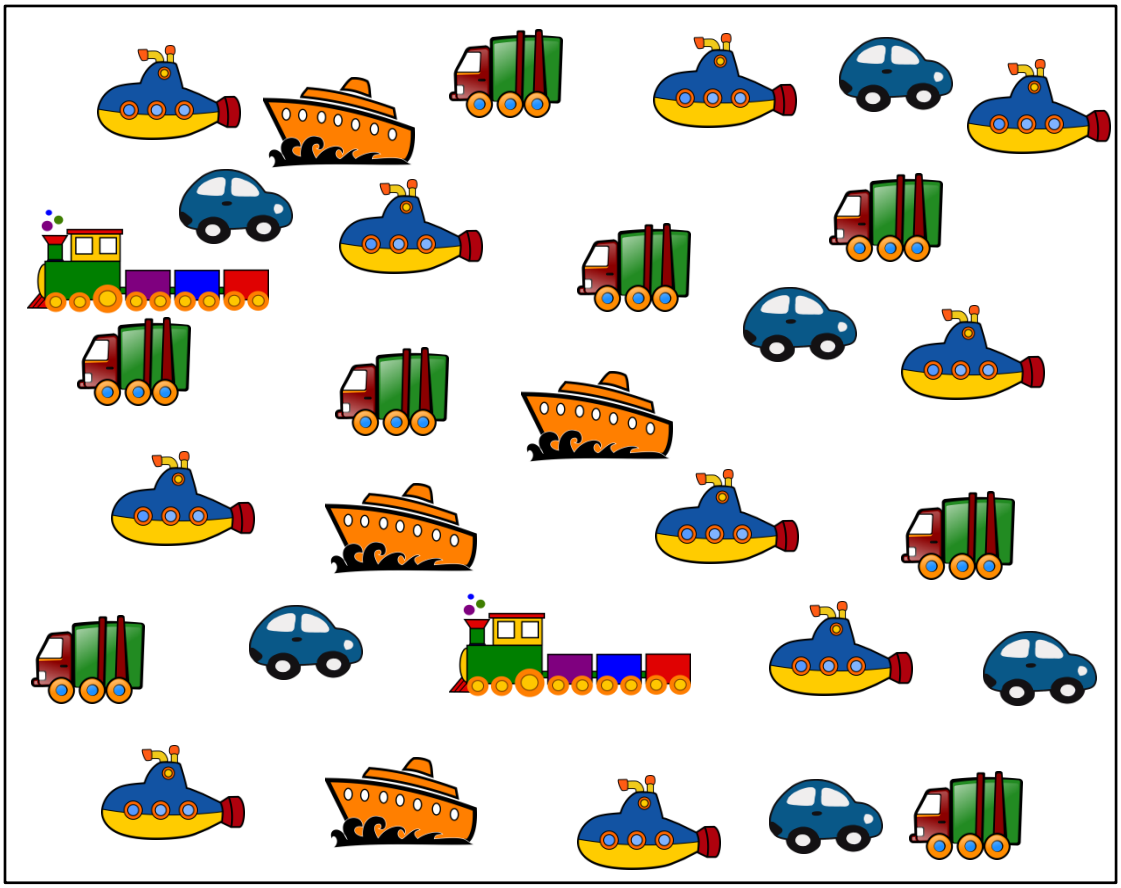

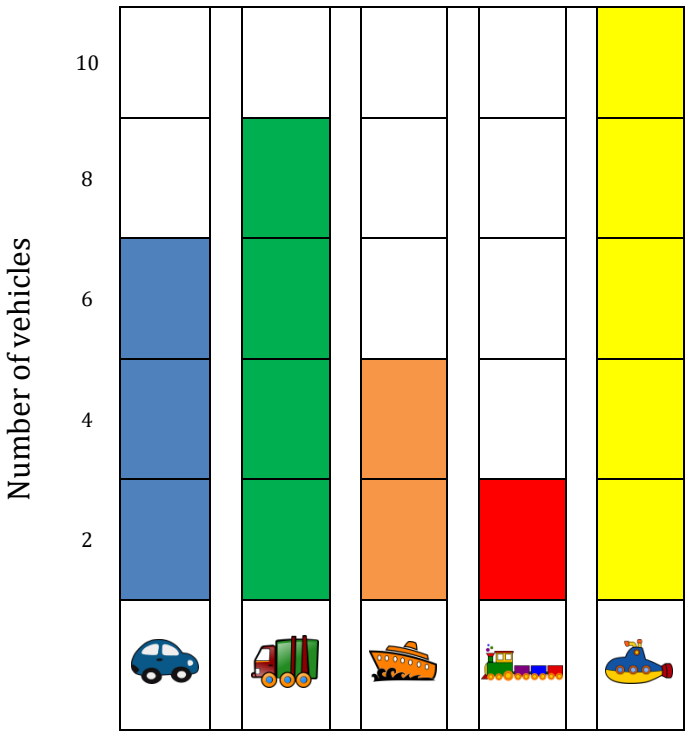

Count how many of vehicles in the box below and fill the tally chart. Color the graph using the hint.

Hint

- Blue
- Green
- Orange
- Red
- Yellow

Vehicles	Tally Chart