Tally Chart

Name:_____ Date:_____

Count the pictures to make the tally chart, complete the graph and write the answers using the tally chart.

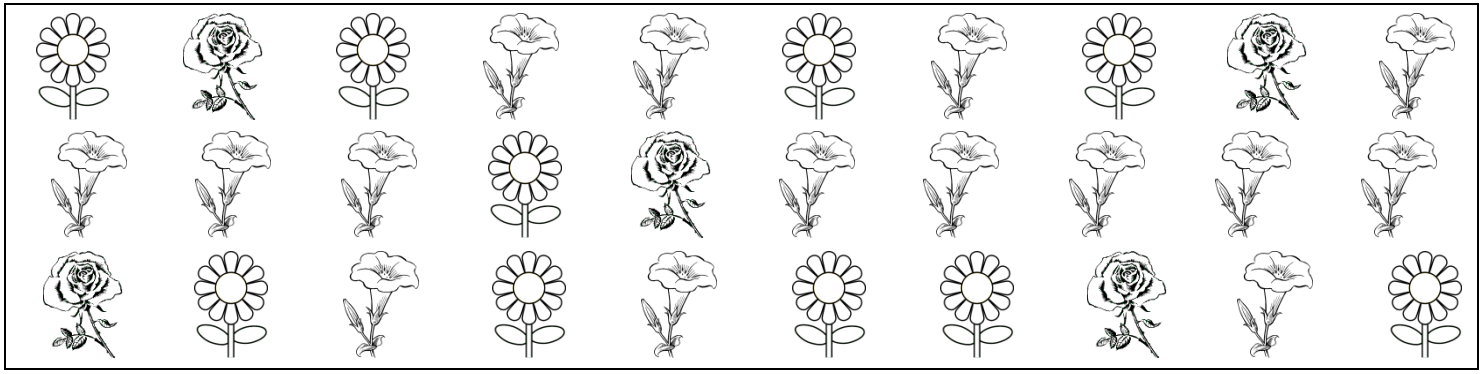

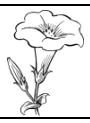	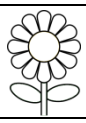	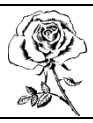

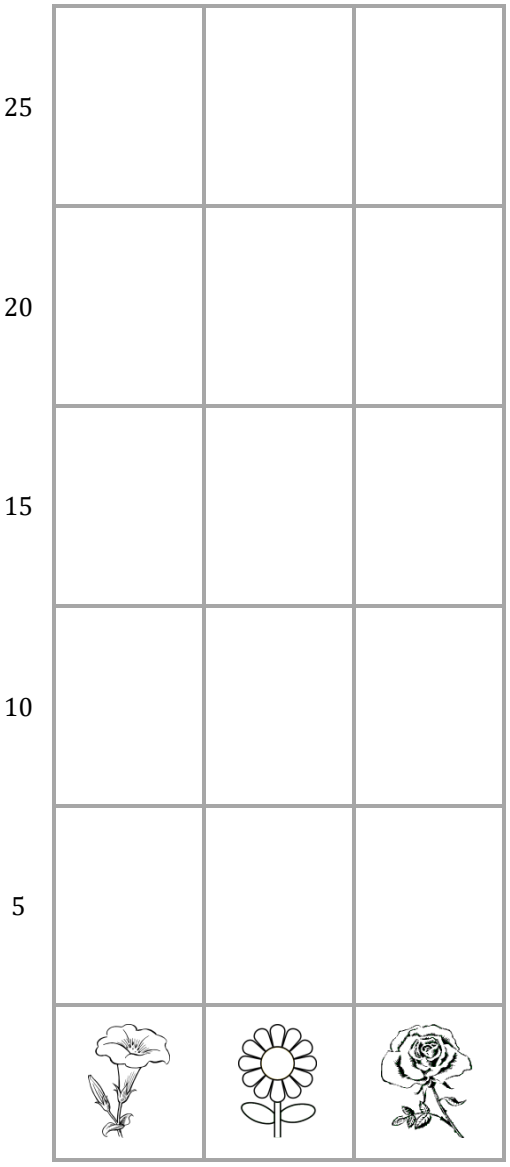

1) How many flowers did John sell in total?

2) Which flower do the former sell the most?

3) How many more daisies did John sell than Roses?

4) Which flower is the fewest in number?

Tally Chart

Name:_____ Date:_____

Count the pictures to make the tally chart, complete the graph and write the answers using the tally chart.

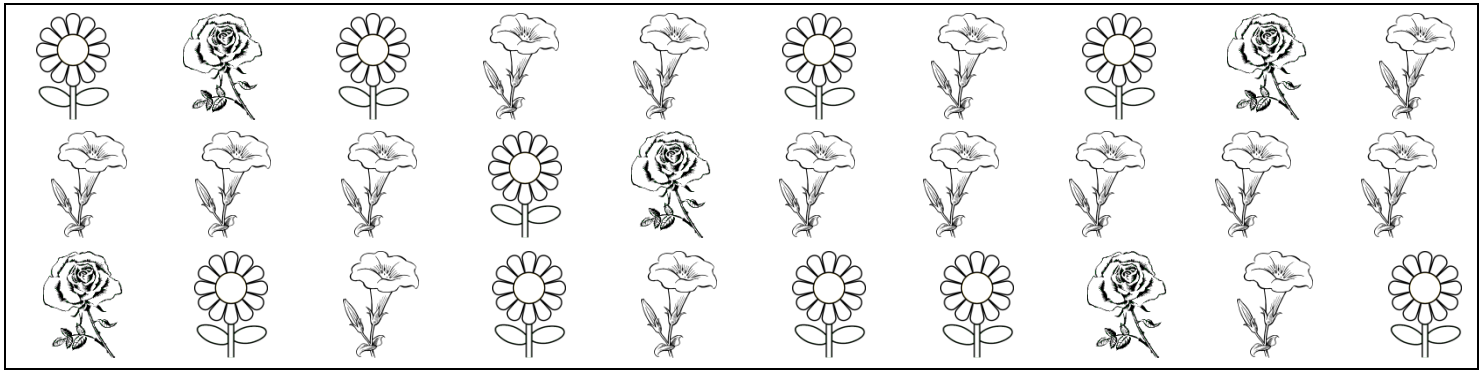

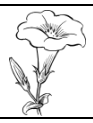	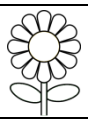	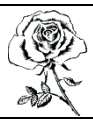
𝍸 𝍸 𝍸	𝍸 𝍸	𝍸

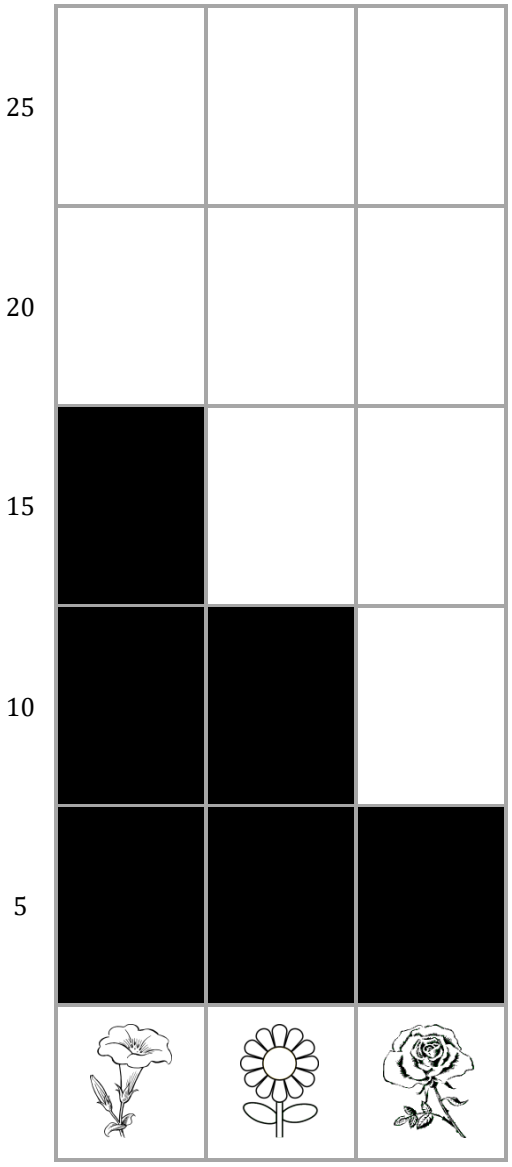

1) How many flowers did John sell in total?

   30

2) Which flower do the former sell the most?

   Morning Glory

3) How many more daisies did John sell than Roses?

   5

4) Which flower is the fewest in number?

   Rose