Tally Chart

Name:_____ Date:_____

Count the pictures to make the tally chart, complete the graph and write the answers using the tally chart.

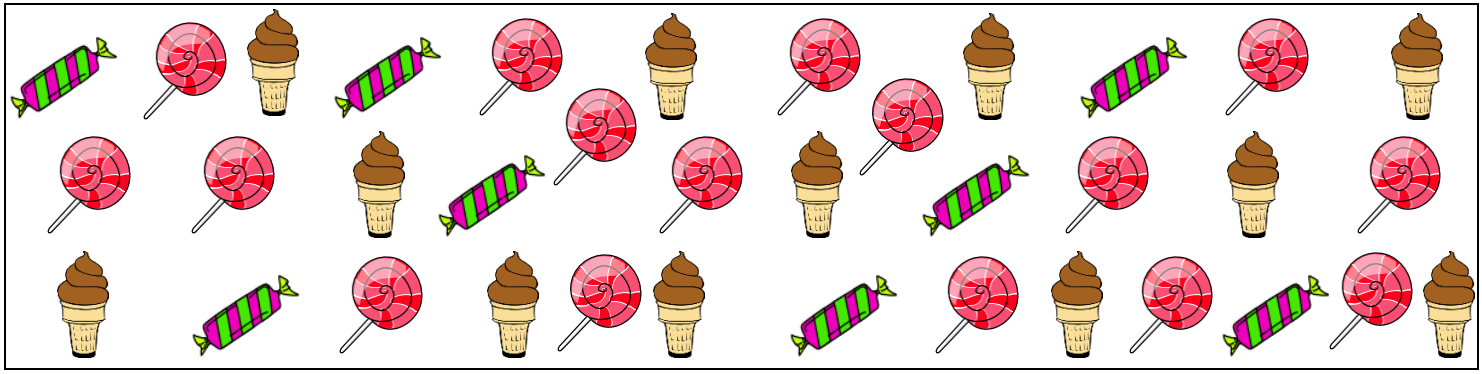

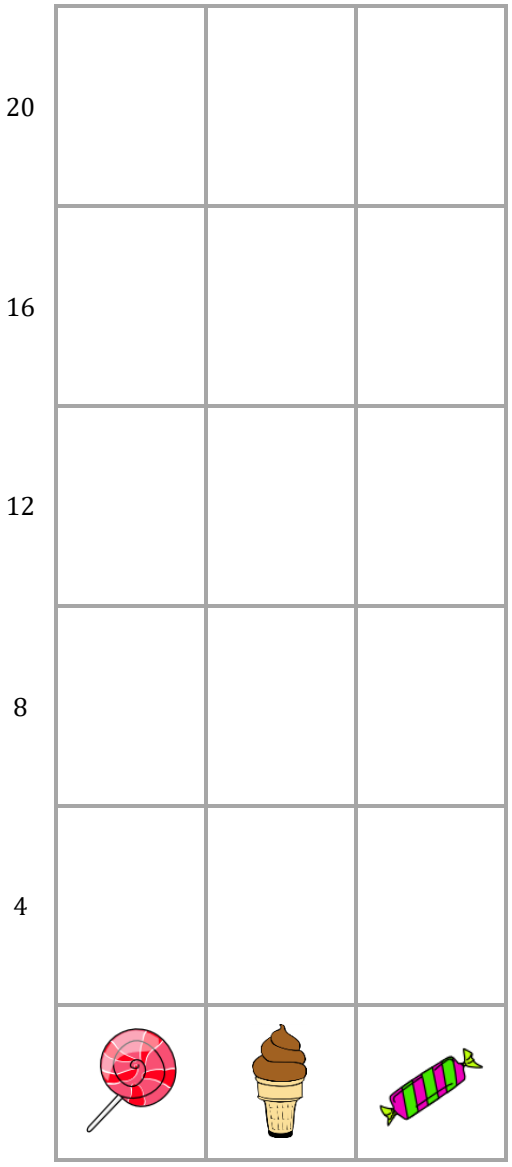

1) Double the number of lollipops brought by Anna than candies. True or False?

2) Name all the items brought by Anna.

3) Which item did she bring more, ice cream or lollipop?

4) Find the total number of ice creams, candies brought by Anna?

Tally Chart

Name:_____ Date:_____

Count the pictures to make the tally chart, complete the graph and write the answers using the tally chart.

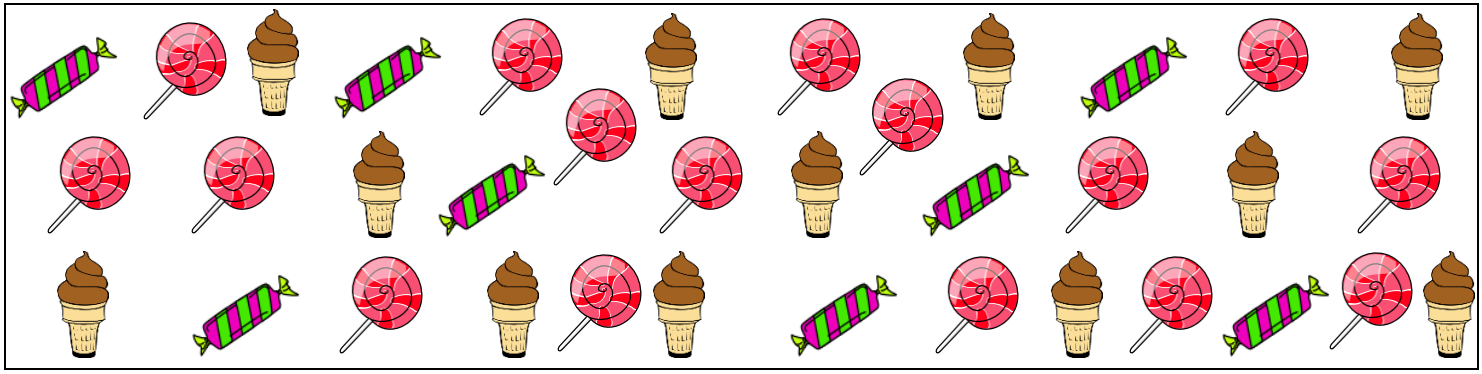

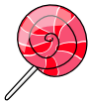	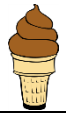	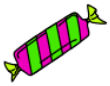
𝍸 𝍸 𝍸 |	𝍸 𝍸 ||	𝍸 |||

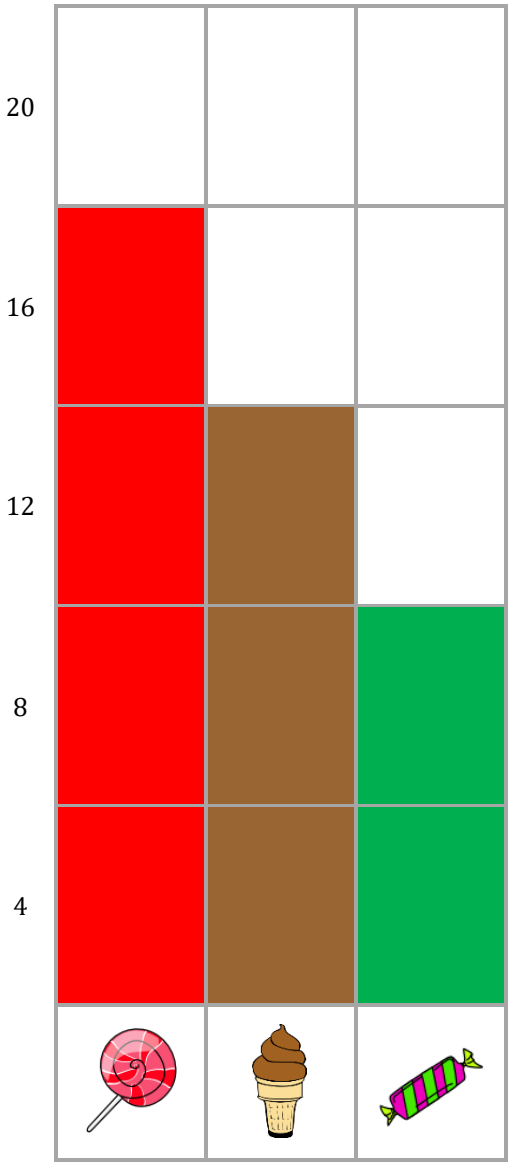

1) Double the number of lollipops brought by Anna than candies. True or False?

   True

2) Name all the items brought by Anna.

   Lollipop, Ice cream and Candy

3) Which item did she bring more, ice cream or lollipop?

   Lollipop

4) Find the total number of ice creams, candies brought by Anna?

   20