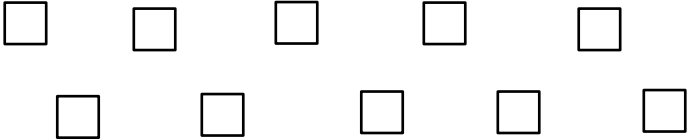

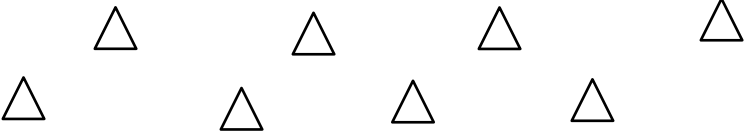




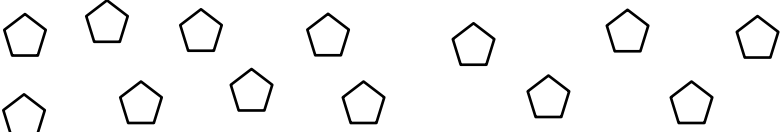
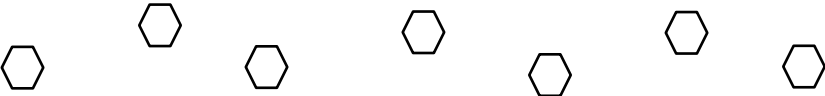

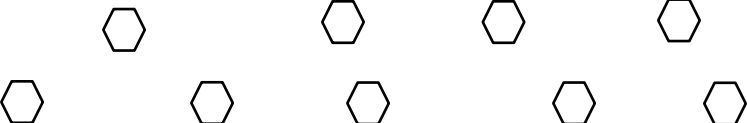


Count and Write

Name: _____

Date: _____

Count how many of shapes in the box below and fill the tally chart and write the number.


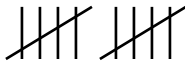
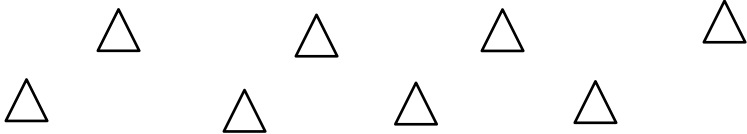






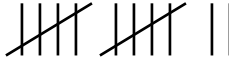


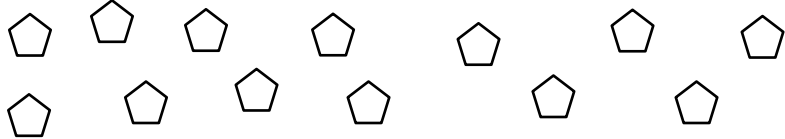

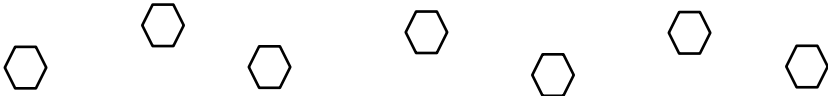



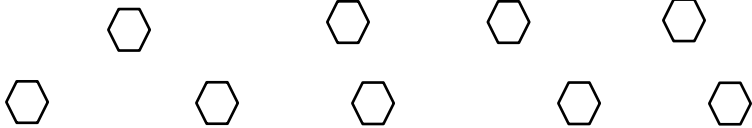

		<p>10</p>
		
		
		
		
		
		
		
		
		

Count and Write

Name: _____

Date: _____

Count how many of shapes in the box below and fill the tally chart and write the number.

		10
		8
		14
		5
		12
		6
		13
		7
		5
		9